Non-Verbal Reasoning 2

Familiarisation

Read the following with your child:

1. This is a multiple-choice paper in which you have to mark your answer to each question on the separate answer sheet. You should mark only one answer for each question.
2. Draw a firm line clearly through the rectangle next to your answer like this ▭. If you make a mistake, rub it out as completely as you can and put in your new answer.
3. There are four sections in this paper. Each section starts with an explanation of what to do followed by a worked example with the answer already marked on the answer sheet. Each section also contains some practice questions. Solutions to the example and practice questions are provided.
4. Be sure to keep your place in the correct section on the answer sheet. Mark your answer in the box that has the same number as the question in the booklet.
5. You may find some of the questions difficult. If you cannot do a question, **do not waste time on it but go on to the next**. If you are not sure of an answer, choose the one you think is best.
6. **Work as quickly and as carefully as you can.**

GL Assessment®

Section 1

On the left of the example below there are two figures that are alike. On the right there are five more figures: one of these is **most like** the two figures on the left and its letter has been marked on your answer sheet.

Example

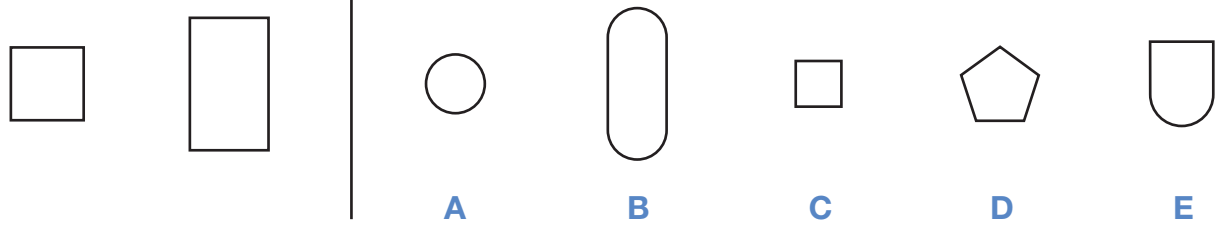

Answer: C

The two shapes on the left are alike in having four sides. They are not identical (the dimensions of the sides vary) but what they share in common is having four sides.

Now do the two practice questions below.

P1

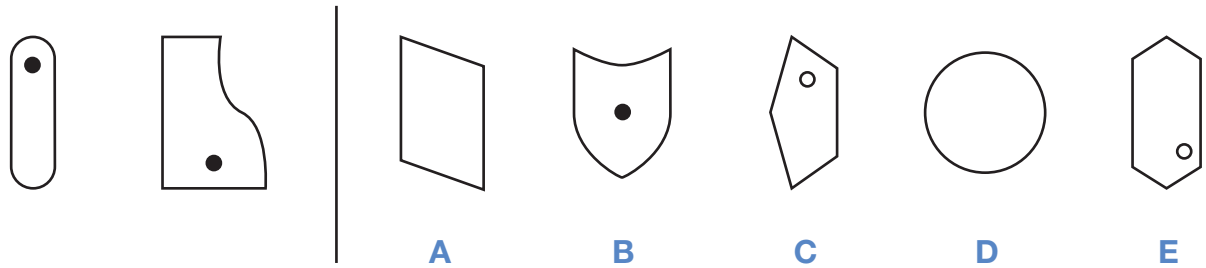

The two figures on the left both contain a small black circle. Only one of the five figures on the right, option **B**, also contains a small black circle, so this is the correct answer.

P2

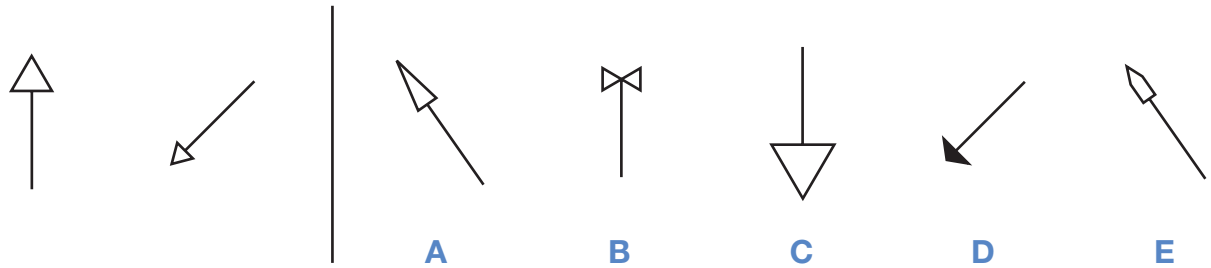

The two figures on the left have an arrow with an arrowhead which is an unshaded equilateral triangle (a triangle in which all three sides are equal). Only answer option **C** has an unshaded equilateral triangle as the arrowhead. The size of the arrowhead is irrelevant and so is the direction in which the arrow is pointing.

Please go on to the next page >>>

1

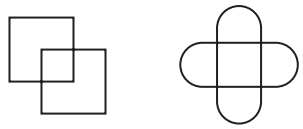

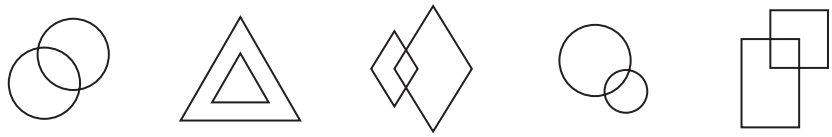

A B C D E

2

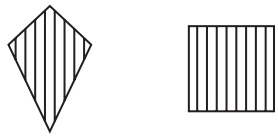

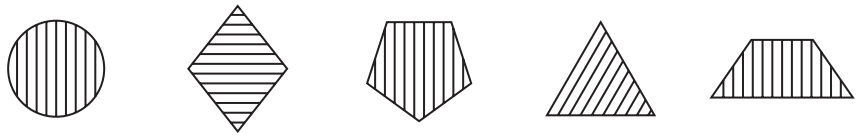

A B C D E

3

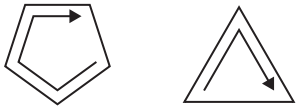

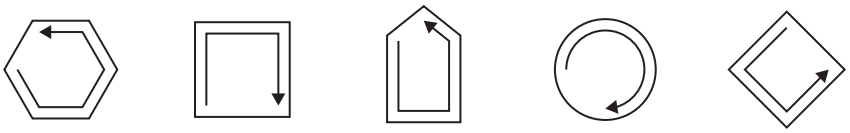

A B C D E

4

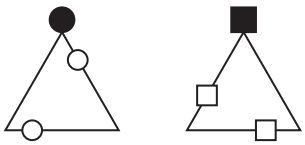

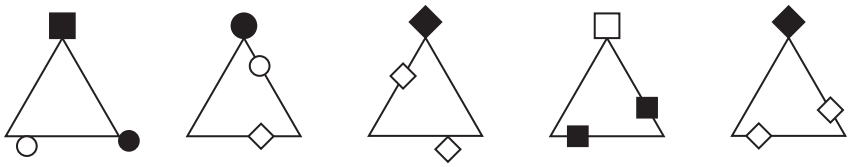

A B C D E

5

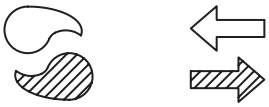

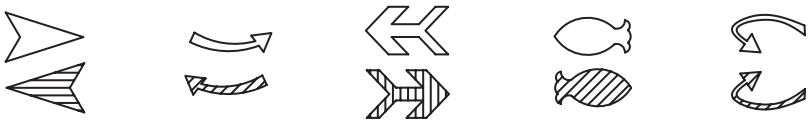

A B C D E

Please go on to the next page >>>

6

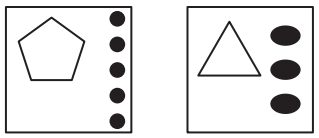

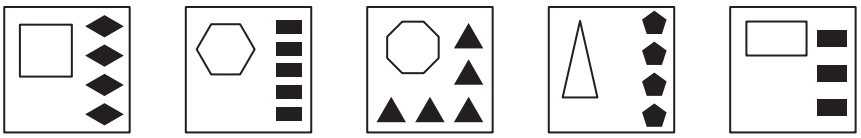

A B C D E

7

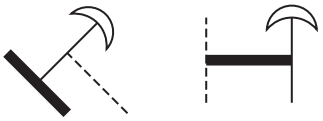

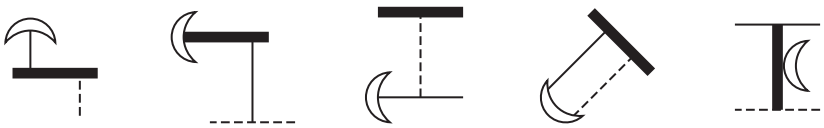

A B C D E

8

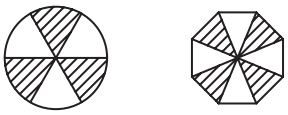

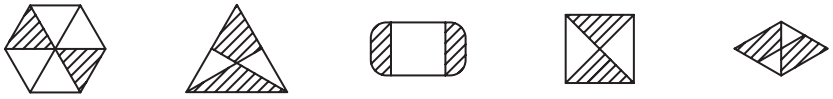

A B C D E

9

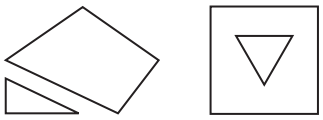

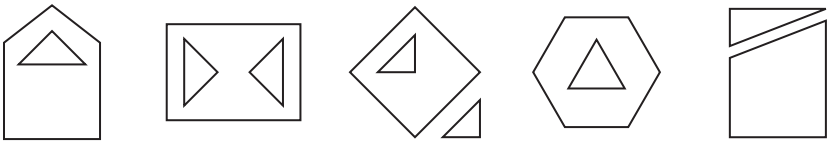

A B C D E

10

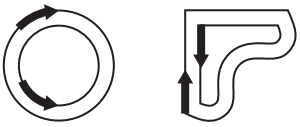

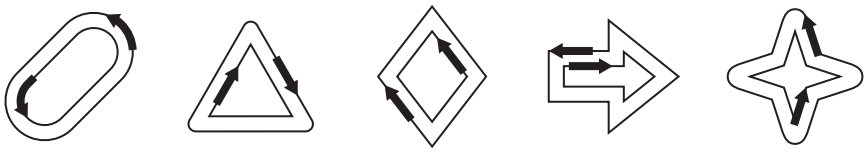

A B C D E

Please go on to the next page >>>

11

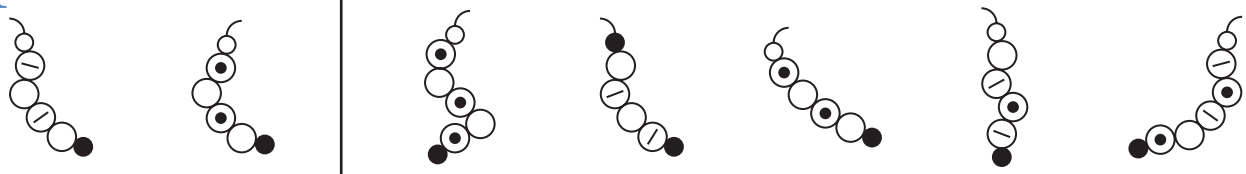

A B C D E

12

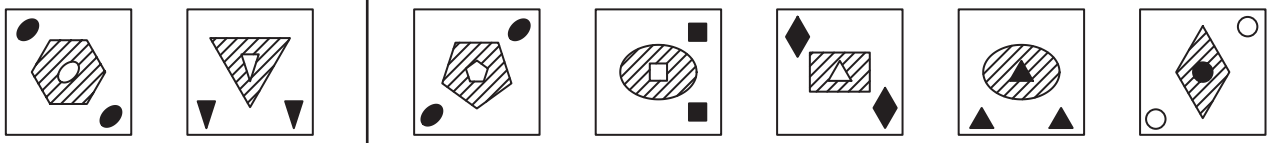

A B C D E

13

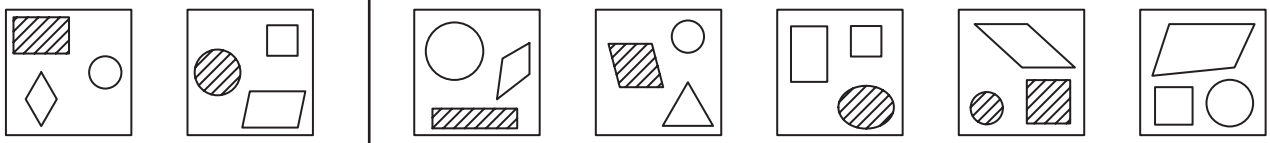

A B C D E

14

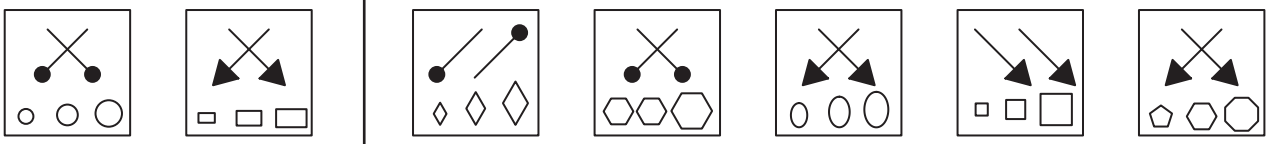

A B C D E

15

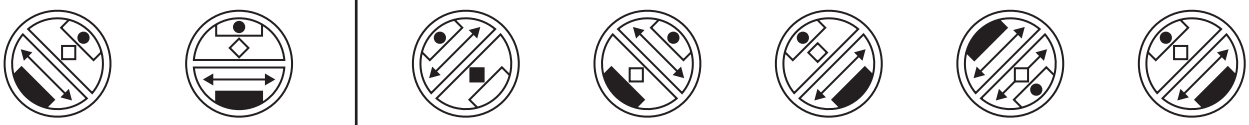

A B C D E

16

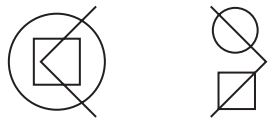

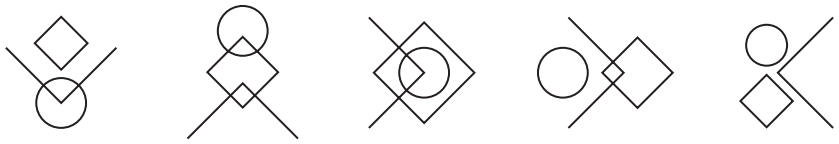

A B C D E

17

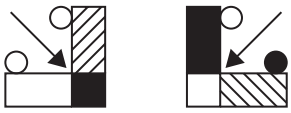

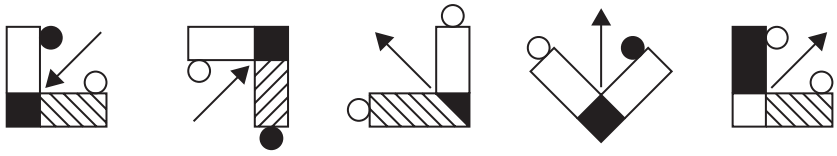

A B C D E

18

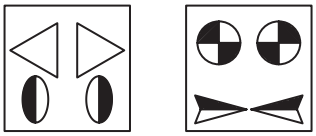

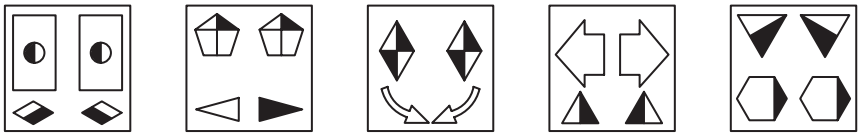

A B C D E

19

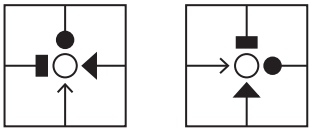

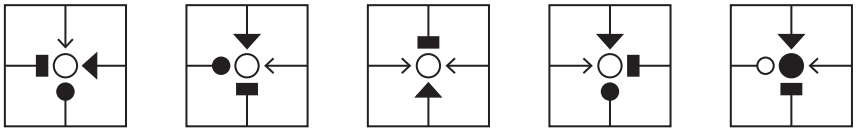

A B C D E

20

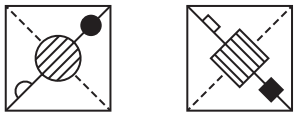

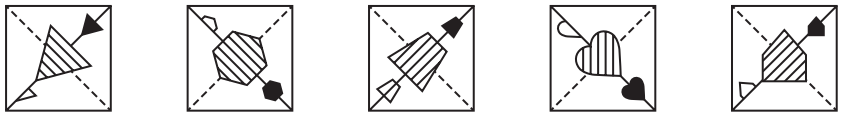

A B C D E

Section 2

To the left in the example below there are five squares arranged in order. One of these squares has been left empty. One of the five squares on the right should **take the place** of the empty square and its letter has been marked on your answer sheet.

Example

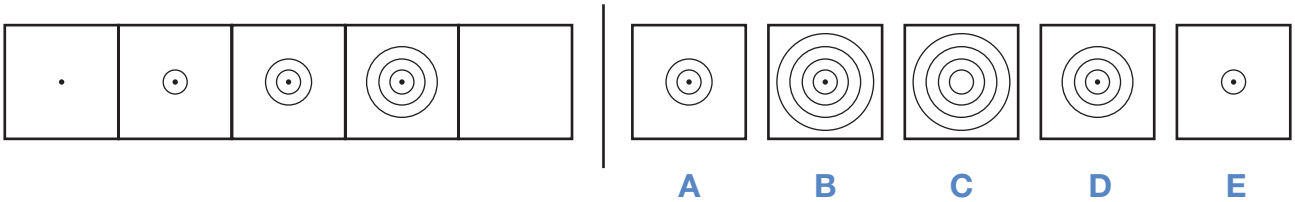

Answer: B

As you move through the series, the dot acquires an extra ring around it, increasing the overall size of the circle each time. The central dot is present in each cell.

Now do the two practice questions below.

P1

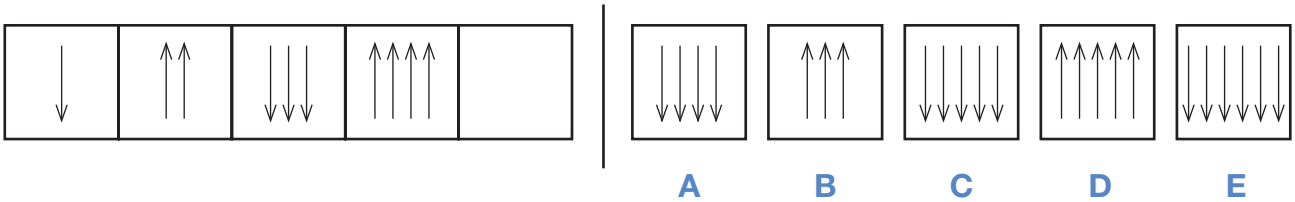

This series has two rules: firstly, an arrow is added each time and, secondly, the direction of the arrows alternates, pointing downwards then upwards etc. Therefore, the missing square should have five arrows pointing downwards, as in answer option **C**.

P2

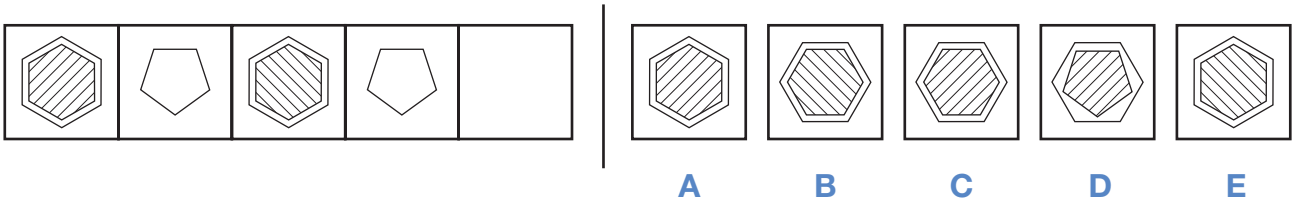

In this series, the image changes across every other square so the pattern for 1, 3 and 5 is independent from squares 2 and 4. We can see that the pattern for 2 and 4 remains the same: the five-sided shape doesn't change. The pattern for 1, 3 and 5 shows that the six-sided shape is always positioned the same way but the direction of the diagonal lines alternates. In square 5 they will be slanting right, as in answer option **A**.

21

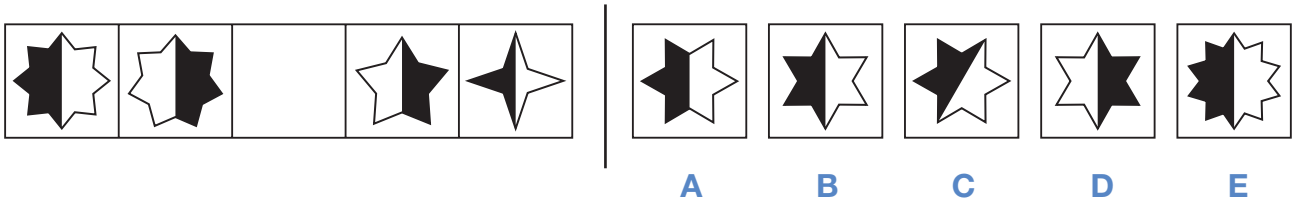

22

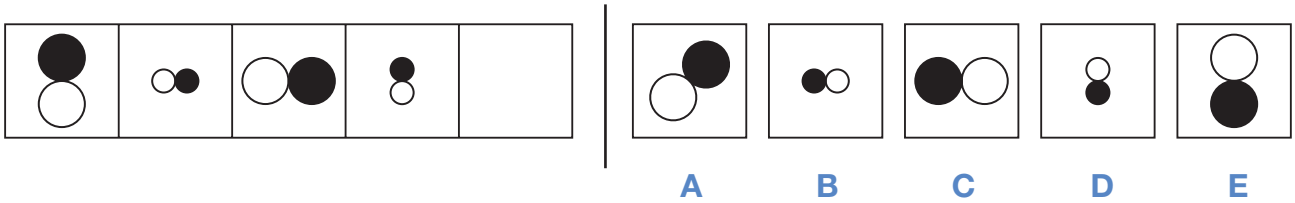

23

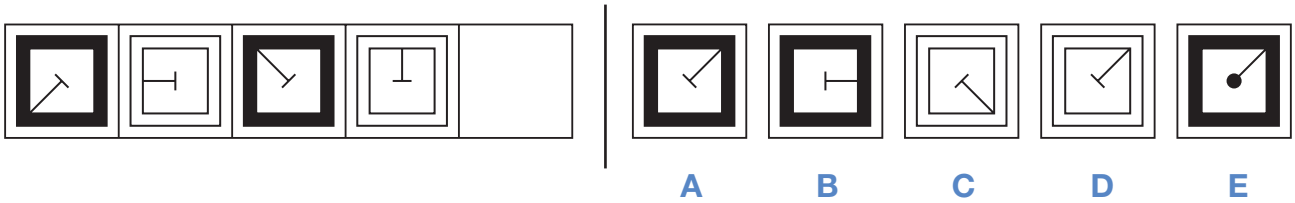

24

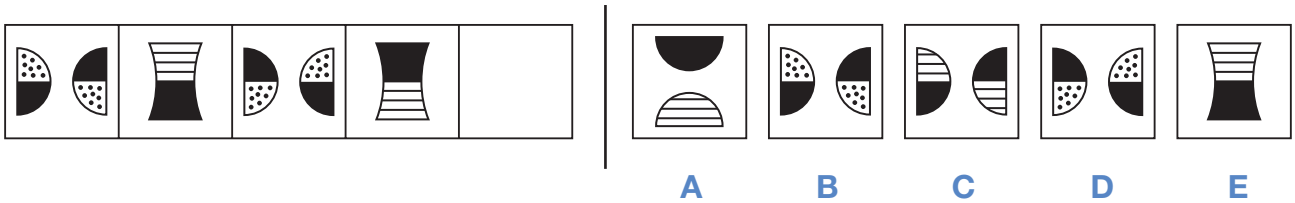

25

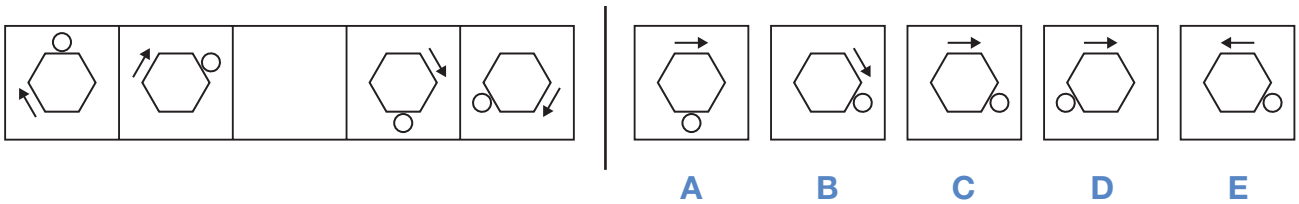

26

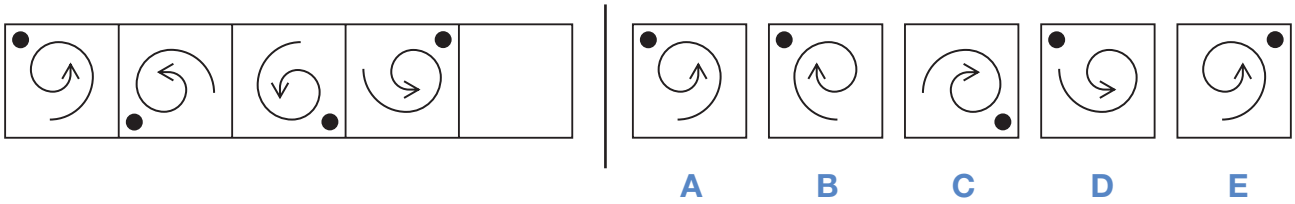

27

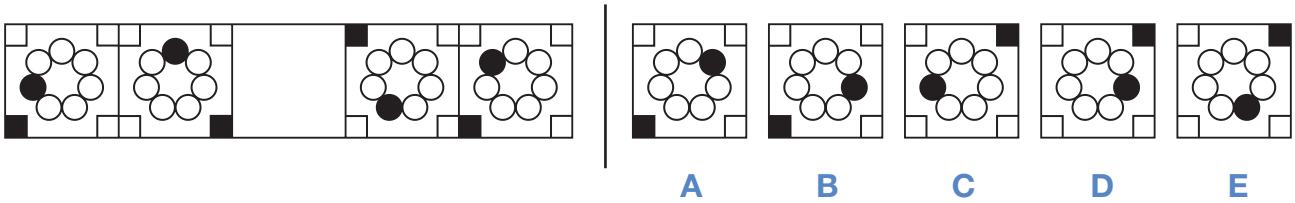

28

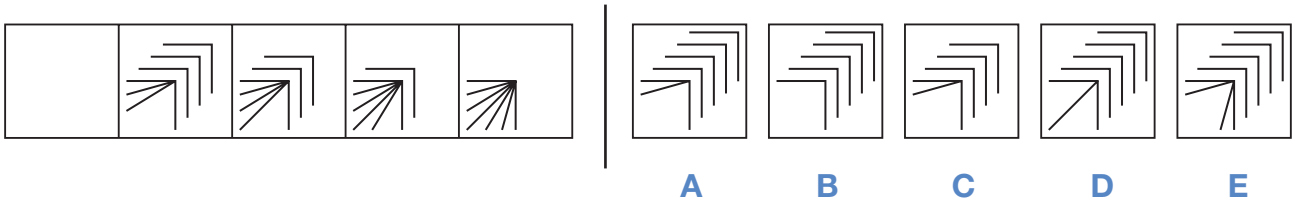

29

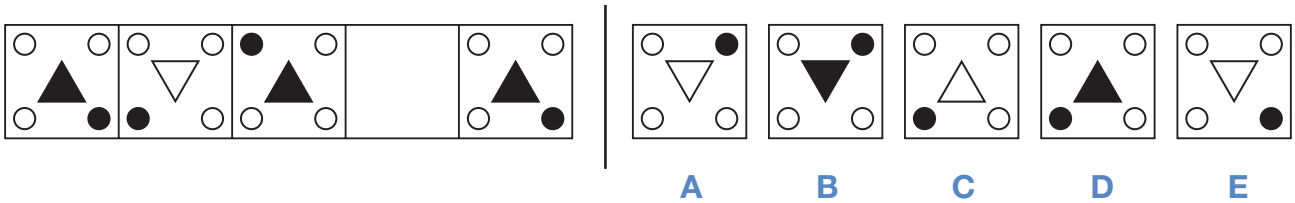

30

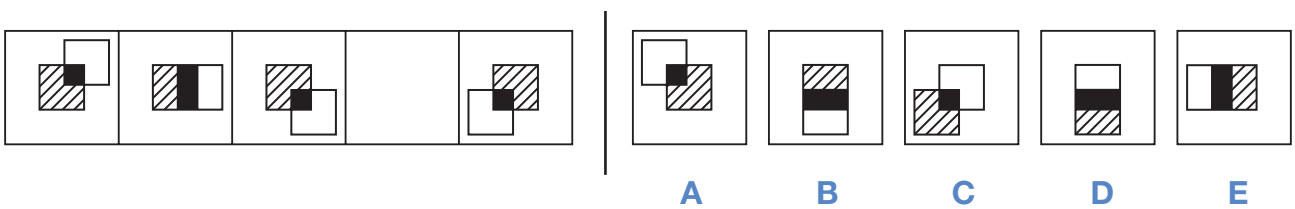

31

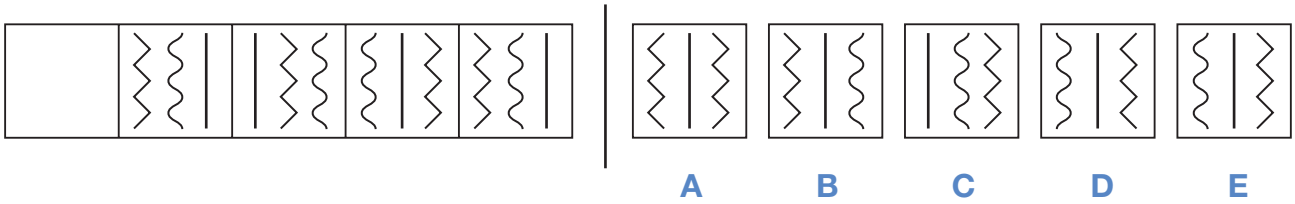

32

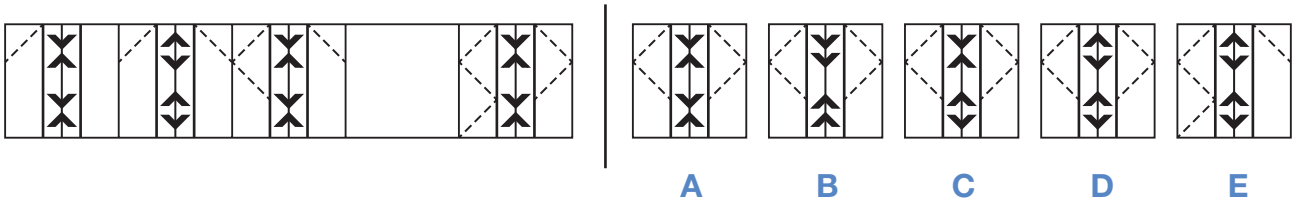

33

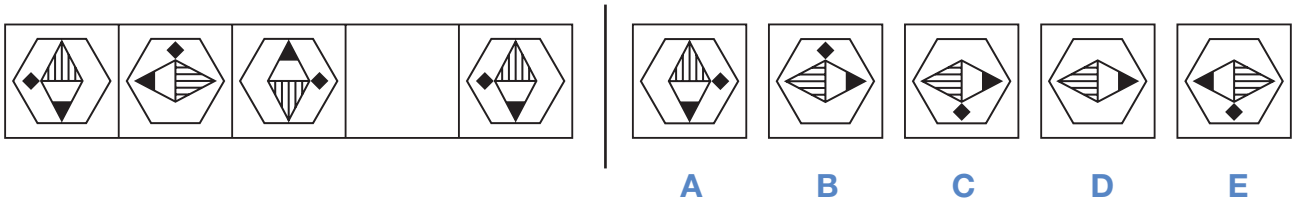

34

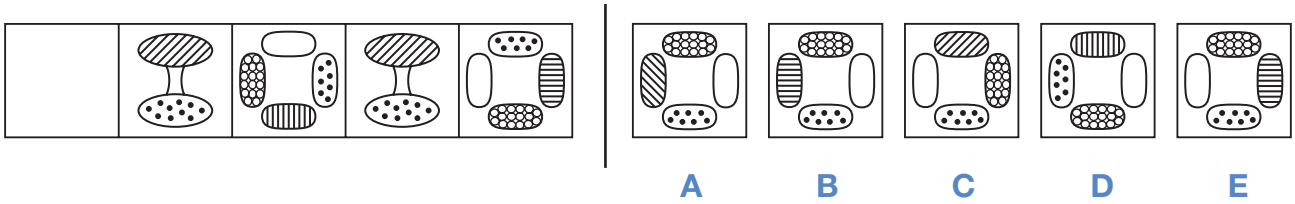

35

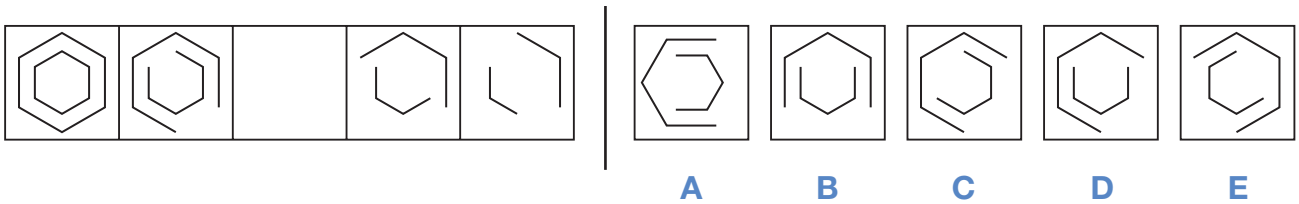

Please go on to the next page >>>

36

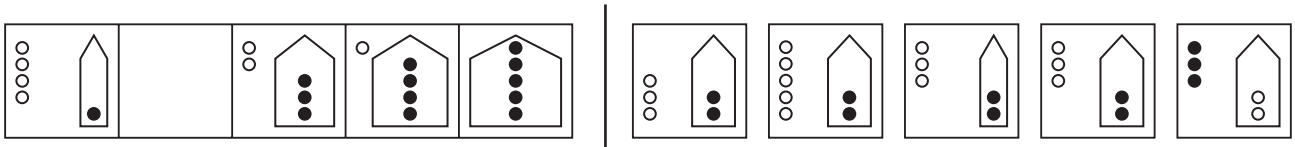

A B C D E

37

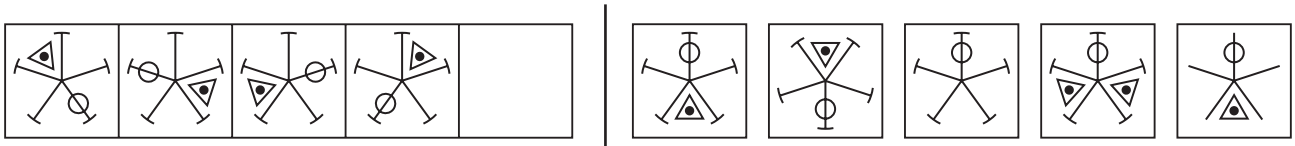

A B C D E

38

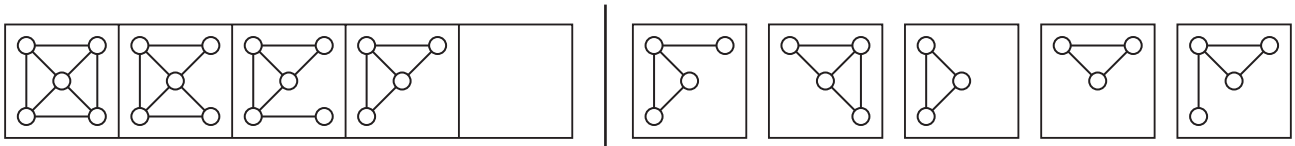

A B C D E

39

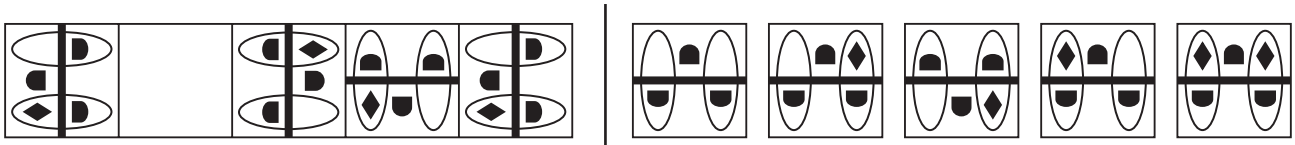

A B C D E

40

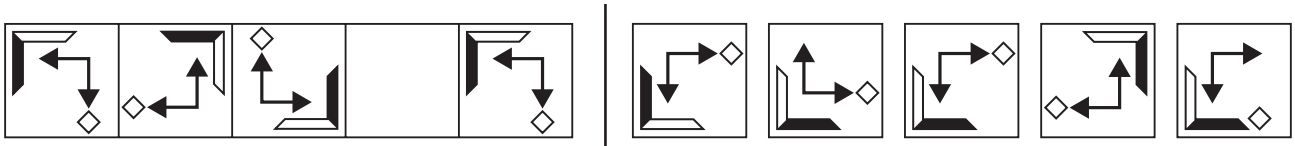

A B C D E

Please go on to the next page >>>

Section 3

In the example below there are five figures. One of these figures is **most unlike** the other four and its letter has been marked on your answer sheet.

Example

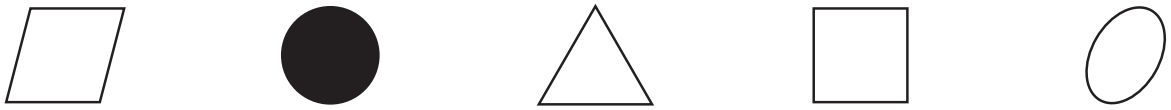

A B C D E

Answer: B

In this example, all the figures are white except for the black circle. Therefore **B** is the correct answer as it is the only one of the five figures that is unlike the others.

Now do the two practice questions below.

P1

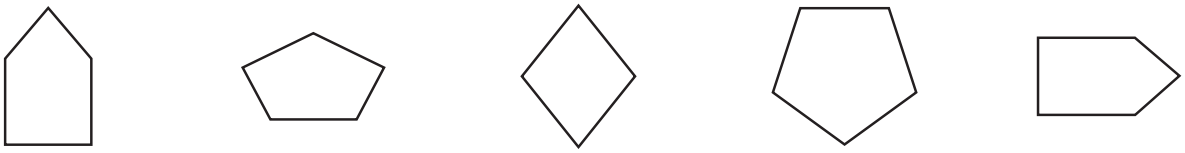

A B C D E

In this question, all the figures have five sides except for option **C** which has four sides.

P2

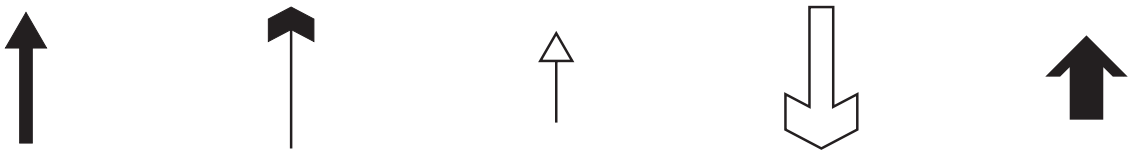

A B C D E

In this question, all the arrows (irrespective of their line style or fill) are pointing upwards except for option **D** which is pointing downwards.

41

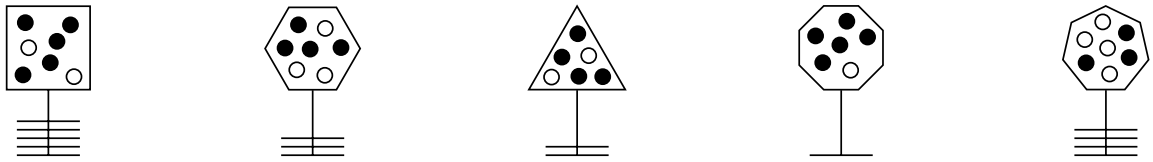

A B C D E

42

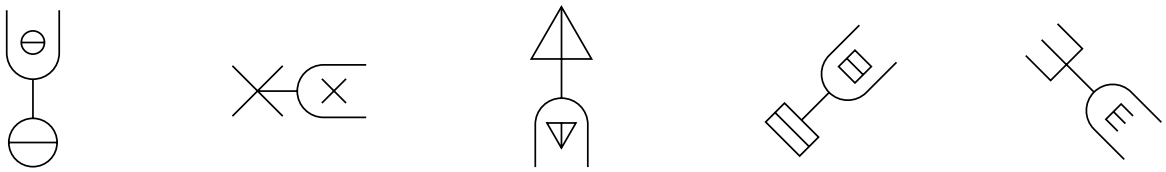

A B C D E

43

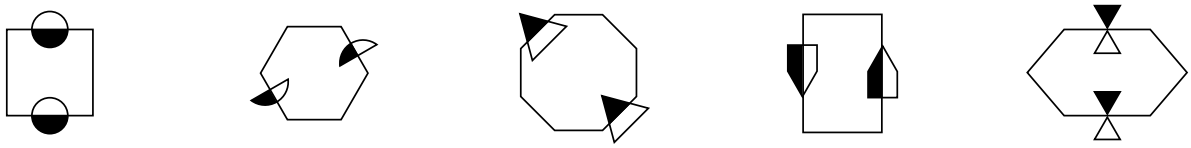

A B C D E

44

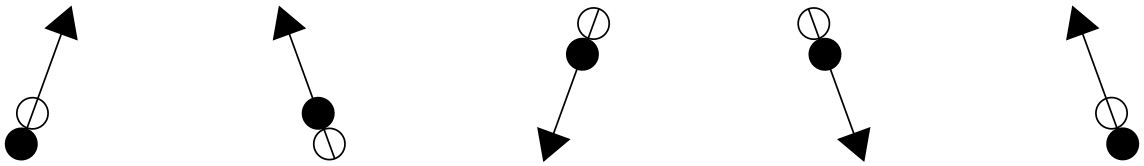

A B C D E

45

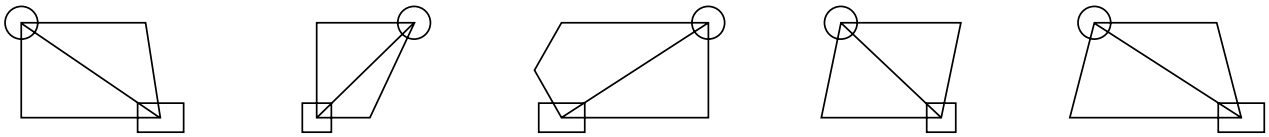

A B C D E

46

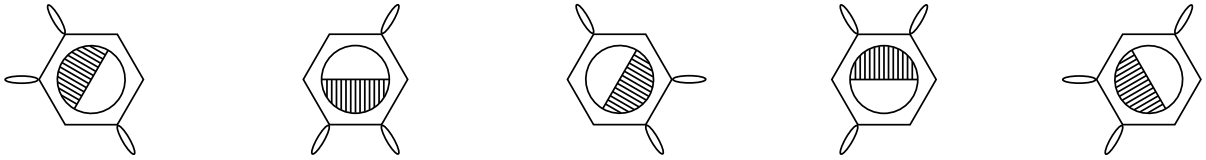

A B C D E

47

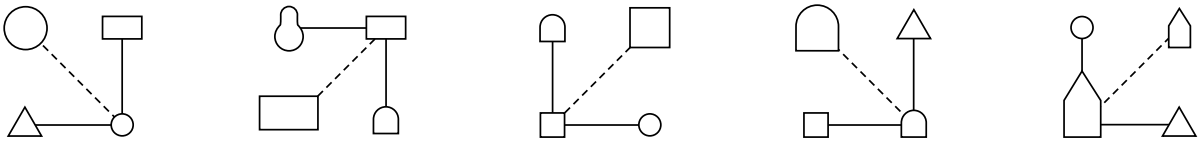

A B C D E

48

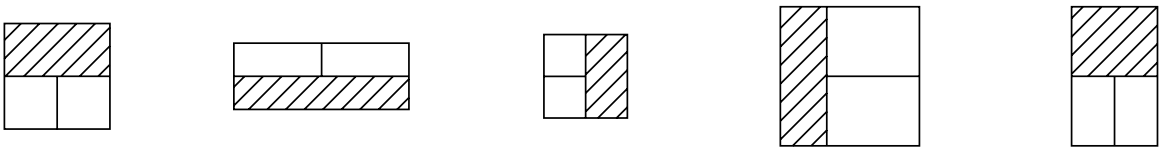

A B C D E

49

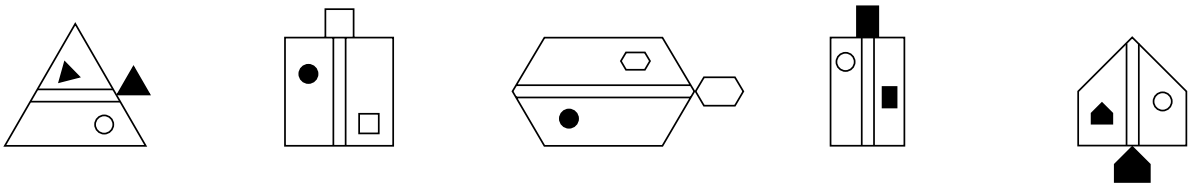

A B C D E

50

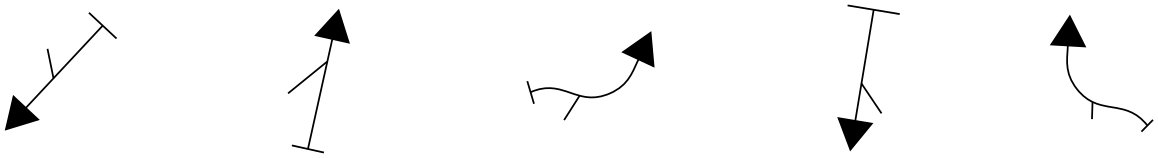

A B C D E

Please go on to the next page >>>

51

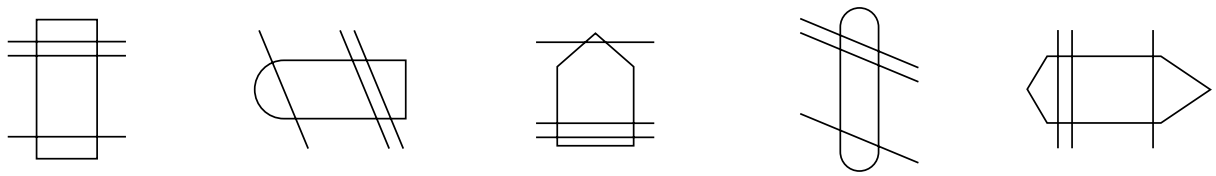

A B C D E

52

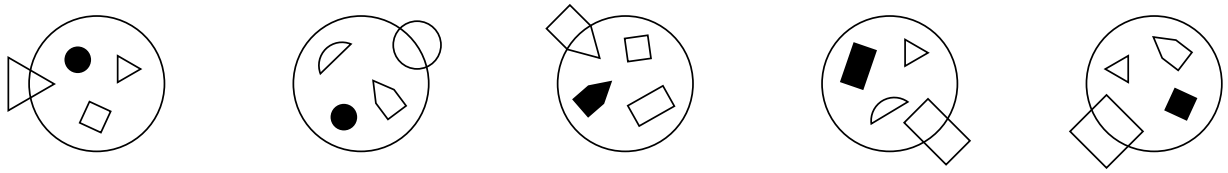

A B C D E

53

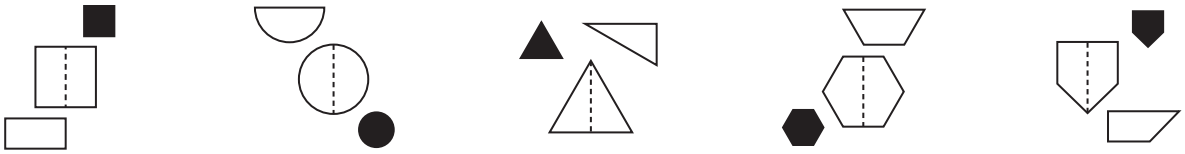

A B C D E

54

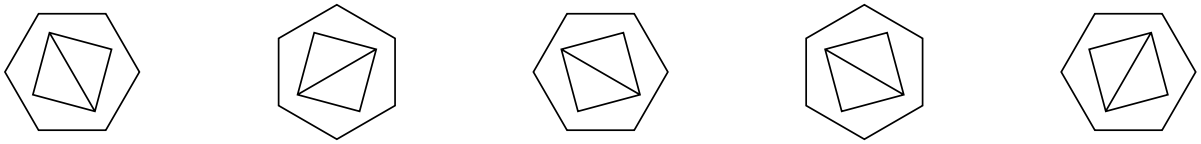

A B C D E

55

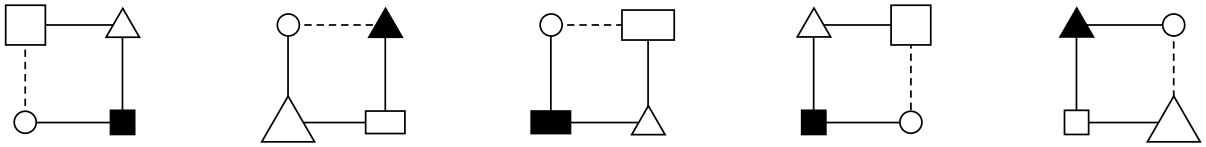

A B C D E

56

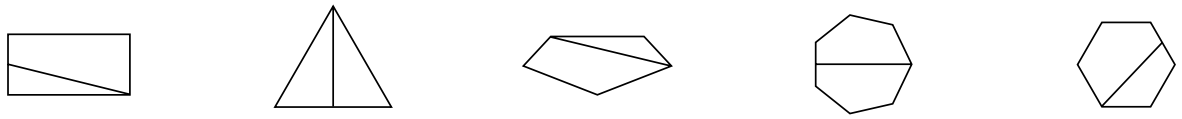

A B C D E

57

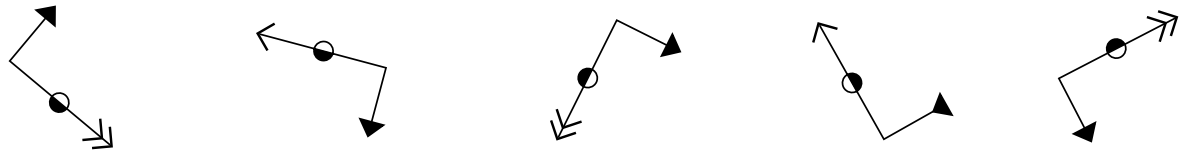

A B C D E

58

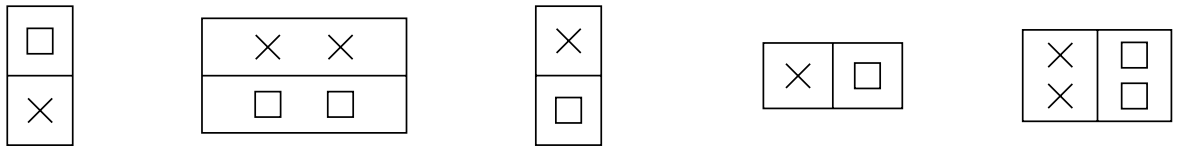

A B C D E

59

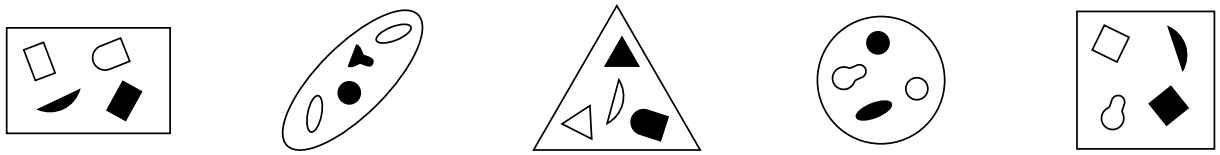

A B C D E

60

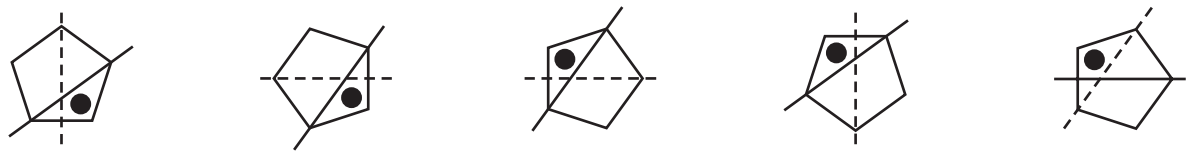

A B C D E

Please go on to the next page >>>

Section 4

To answer these questions you have to work out a code. On the left of the example below are some shapes and the codes that go with them. You must decide how the code letters go with the shapes. Then find the correct code for the **test shape** from the set of five codes on the right. Its letter has been marked on your answer sheet.

Example

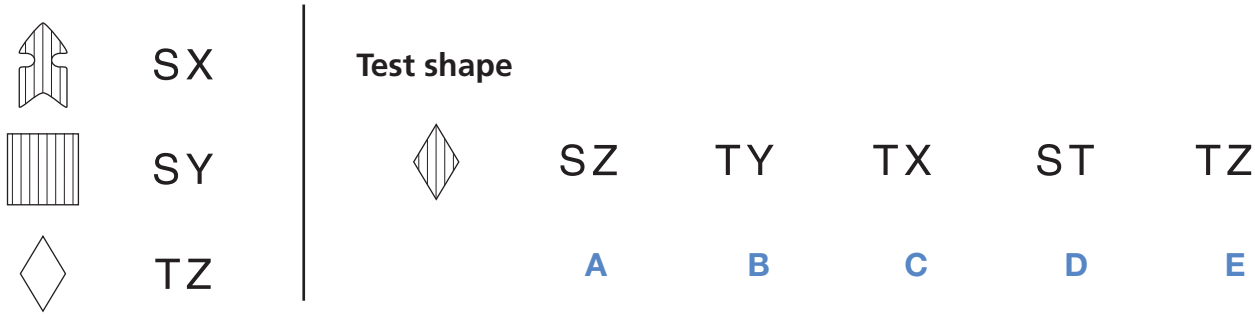

Answer: A

Decide what the code letters mean. The **first letter** is the same for both shaded shapes, so S must be the code for shading and T the code for white. The **second letter** is different for each shape, so X, Y and Z must be the codes for arrow, square and diamond. Therefore the test shape must have an S code for shading and a Z code for diamond. So the answer is SZ and **A** has been marked on the answer sheet.

Now do the two practice questions below.
Remember there is a new code for each question.

P1

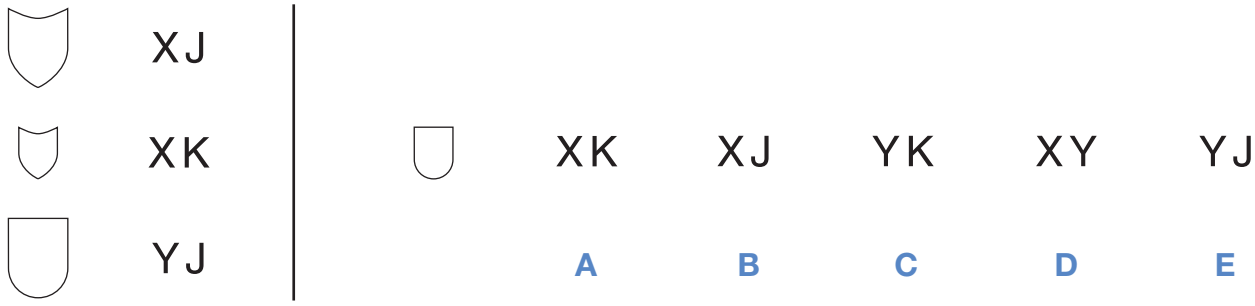

In this question, the answer is **C** because the test shape must have a Y code for being a rounded shield and a K code for being a small shield.

Please go on to the next page >>>

P2

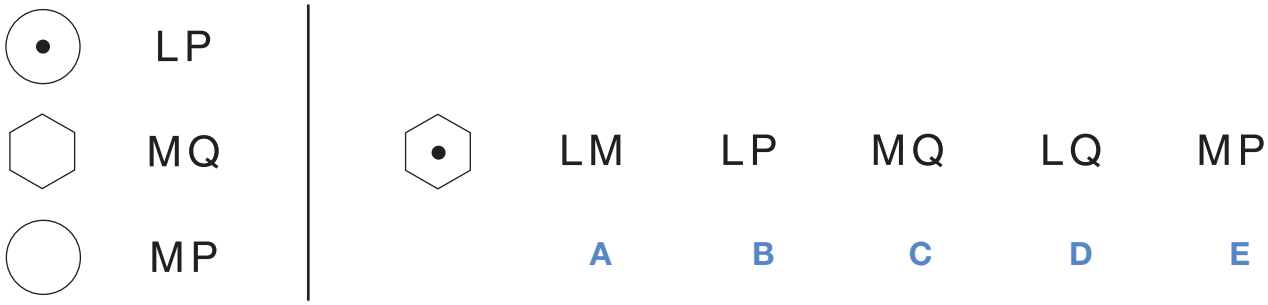

In this question, the answer is **D** because the test shape must have an L code for the black dot at the centre of the shape and a Q code for being a hexagon (a six-sided figure).

61	VPJ WQK XPL YRJ		XRK	VQL	XRL	YQJ	WPK
			A	B	C	D	E
62	KRV LSW MTX NRW		LRX	KTW	MTV	NSW	MSV
			A	B	C	D	E
63	FKP GLQ HLR GMP		HKR	GKQ	FMP	HLQ	GLR
			A	B	C	D	E
64	JPV KQW LPV MRW		MRV	JQW	MQV	KPW	JRV
			A	B	C	D	E
65	FJP GKQ GLR FMQ		FJR	GKP	FMR	GJP	GMP
			A	B	C	D	E

Please go on to the next page >>>

66	KQW LRX LQY MSW		KRX	MQY	LSX	MQW	KSY
			A	B	C	D	E
67	JPS KPT JQS LRT		JQT	KQS	LPT	KRS	JRT
			A	B	C	D	E
68	MRV NSW MTX ORW		MTW	NRX	NTV	OSW	MSV
			A	B	C	D	E
69	JPV KQW LPX MQV		JQX	LPV	KPW	JQW	LQV
			A	B	C	D	E
70	JQX KRY LSZ KTX		KQY	KSZ	LQY	JRY	LTY
			A	B	C	D	E

Please go on to the next page >>>

71	JPW KQX LRY KPZ		LPX	JRZ	JQZ	LRW	KQW
			A	B	C	D	E
72	FKQ FLR HMS GKR		GMR	FLQ	GKS	HKQ	FKR
			A	B	C	D	E
73	JMW KNX JNY LMX		LNX	JMX	LMW	KNY	LNW
			A	B	C	D	E
74	FJP GKQ FLR HJQ		HLQ	FJR	HKP	GJQ	GKP
			A	B	C	D	E
75	KQU LRV MSW NSU		LSU	KRW	NQU	LRW	MQV
			A	B	C	D	E

Please go on to the next page >>>

76	JPT KQU LRV MQT		JRU A	LRU B	JRV C	KPT D	JQU E
77	SLX TMY VNX SMZ		TLZ A	VMZ B	VLY C	TNX D	SNY E
78	XKP YLQ ZKQ YMR		YKQ A	ZLP B	XLR C	ZMP D	XMQ E
79	KQX LRY MRZ KSY		KRX A	LSY B	KQZ C	MSZ D	LQY E
80	FKP GLQ HMR FLS		FMR A	GKS B	GMP C	HKQ D	HLS E

END OF FAMILIARISATION PAPER

Copyright © GL Assessment, 2019.

All rights reserved, including translation. No part of this publication may be reproduced or transmitted in any form or by any means, electronic or mechanical, recording or duplication in any information storage and retrieval system, without permission in writing from the publishers.

Published by GL Assessment, 1st Floor, Vantage London, Great West Road, Brentford TW8 9AG.

GL Assessment®

Code 6853 931
1(11.19) PF

ExamNinja

Prepare for the 11+ with Exam Ninja!

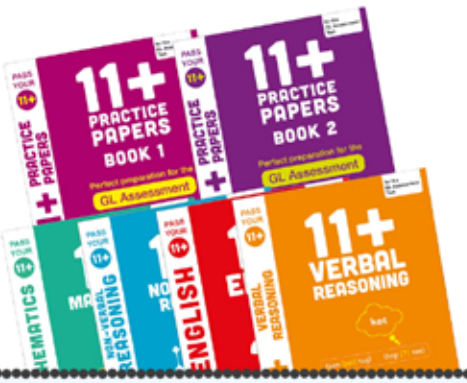

GL 11+ Complete Pack

- All subjects covered
- Up to date 2025 pack
- Incl. Full Answers

only £39.95

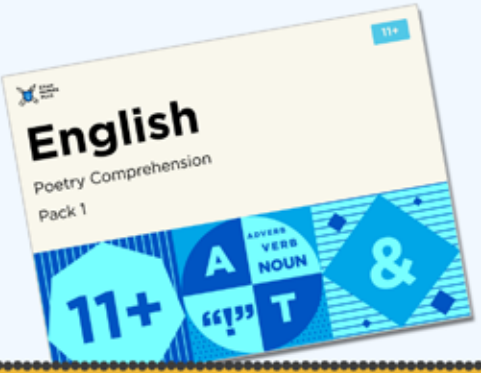

11+ Practice Papers

- School-Targeted 11+ Papers
- Build **Skills** & **Confidence**
- All Subjects & Topics

from only £20 each

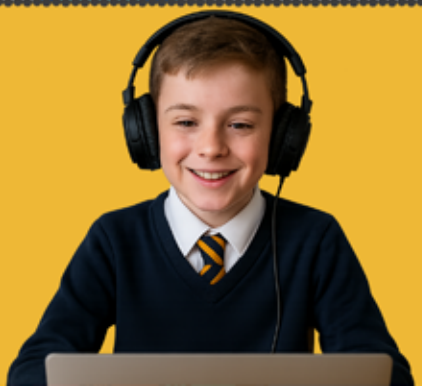

Online 11+ Tuition

- **1-to-1 tutoring** for the 11+
- Tailored Learning
- Boost **Confidence**
- Get the **Competitive Edge**