Ma

YEAR 8

LEVELS 5–7

PAPER 1

Year 8 mathematics test

Paper 1

Calculator **not** allowed

Please read this page, but do not open your booklet until your teacher tells you to start. Write your details in the spaces below.

First name _____

Last name _____

Class _____

Date _____

Remember

- The test is 1 hour long.
- You **must not** use a calculator for any question in this test.
- You will need: pen, pencil, rubber, ruler, a pair of compasses and tracing paper (optional).
- Some formulae you might need are on page 2.
- This test starts with easier questions.
- Try to answer all the questions.
- Write all your answers and working on the test paper – do not use any rough paper. Marks may be awarded for working.
- Check your work carefully.
- Ask your teacher if you are not sure what to do.

For marking use only

Total marks	

Sourced from SATs-Papers.co.uk https://www.SATs-Papers.co.uk

Instructions

Answers

This means write down your answer or show your working and write down your answer.

Calculators

You **must not** use a calculator to answer any question in this test.

Formulae

You might need to use these formulae.

Trapezium

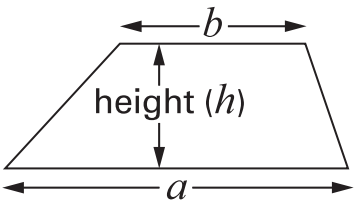

Area = $\frac{1}{2}(a + b)h$

Prism

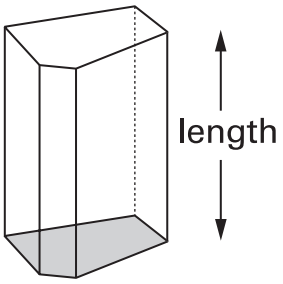

Volume = area of cross-section × length

Sourced from SATs-Papers.co.uk
https://www.SATs-Papers.co.uk

1 Look at these number cards.

–7	–5	–3	–1	1	3	5	7

(a) Choose any two of the number cards that **add to 2**

☐ + ☐ = 2

1 mark

(b) Choose any three of the number cards that **add to –5**

☐ + ☐ + ☐ = –5

1 mark

(c) Choose any four of the number cards that **add to 0**

☐ + ☐ + ☐ + ☐ = 0

1 mark

Sourced from SATs-Papers.co.uk

https://www.SATs-Papers.co.uk

2

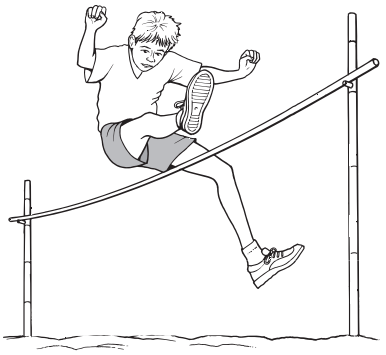

Dave and Steve are in a high jump competition.

Dave jumps $\mathbf{1\frac{1}{4}}$ metres.

Steve jumps **1.4** metres.

Who jumps higher? Tick (✓) Dave or Steve.

☐ Dave ☐ Steve

How much higher does he jump?

Give your answer in metres.

metres

2 marks

Sourced from SATs-Papers.co.uk https://www.SATs-Papers.co.uk

3 Fill in the gaps to show what the units measure.

The first one is done for you.

centimetres measure *length*

kilograms measure .....

litres measure .....

square metres measure .....

2 marks

4 When n is **5**, work out the value of $2(n + 1)$

.....

1 mark

Sourced from SATs-Papers.co.uk

https://www.SATs-Papers.co.uk

5 (a) Here are three numbers.

4	8	9

Show that the **mean** of these three numbers is **7**

1 mark

(b) The **mean** of three numbers is **5**

One of these numbers is 2

What could the other numbers be?

Write them on the cards below.

2		

1 mark

What else could the numbers be?

Use **different numbers** from your answer above.

Write them on the cards below.

2		

1 mark

Sourced from SATs-Papers.co.uk

https://www.SATs-Papers.co.uk

6 (a) Use a **ruler** and **compasses** to draw a triangle that has these side lengths:

5 cm, 5 cm, 8 cm

. . . .

. . . .
2 marks

(b) Sally says it is possible to draw a triangle with these side lengths:

5 cm, 5 cm, 12 cm

Is she correct? Tick (✓) Yes or No.

☐ Yes ☐ No

Explain how you know.

. . . .
1 mark

Sourced from SATs-Papers.co.uk

https://www.SATs-Papers.co.uk

7 A petrol station shows this information:

10 litres = 2.2 gallons

How many gallons is **50 litres**?

..... gallons

2 marks

Sourced from SATs-Papers.co.uk
https://www.SATs-Papers.co.uk

8

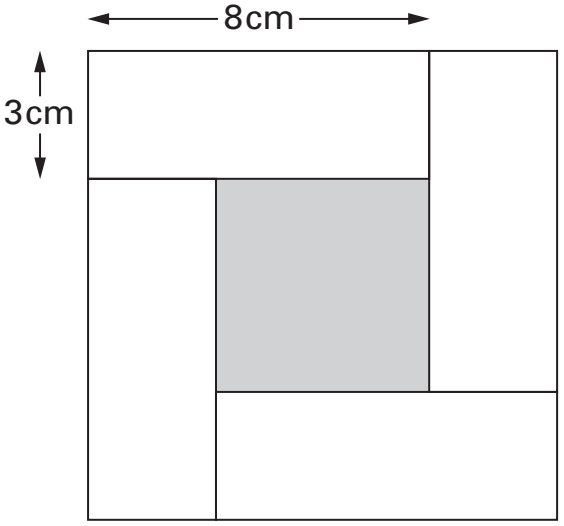

The diagram shows four identical white rectangles around a shaded square.

Not drawn accurately

What is the area of the shaded square?

. . . . . .

. . . . . .

. . . . . .

3 marks

Sourced from SATs-Papers.co.uk
https://www.SATs-Papers.co.uk

9 I think of a number.

4% of my number is **42**

(a) What is **40%** of my number?

. . . . . .

. . . . .
1 mark

(b) What is my number?

. . . . . .

. . . . .
1 mark

Sourced from SATs-Papers.co.uk

https://www.SATs-Papers.co.uk

10 (a) Write the missing **decimal** so that each pair **adds to 1**

The first one is done for you.

fraction		decimal		
$\frac{1}{4}$	+	0.75	=	1
$\frac{3}{10}$	+		=	1
$\frac{3}{5}$	+		=	1

. . . . 1 mark

. . . . 1 mark

(b) Write the missing **fraction** so that the pair below **adds to 1**

Write the fraction as simply as possible.

fraction		decimal		
	+	0.72	=	1

. . . .

. . . . 2 marks

Sourced from SATs-Papers.co.uk

https://www.SATs-Papers.co.uk

11 Here is a sequence of patterns made from hexagons and triangles.

pattern number 1

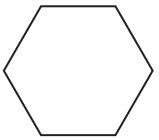

pattern number 2

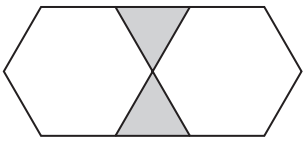

pattern number 3

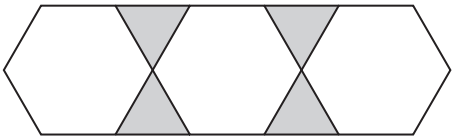

pattern number 4

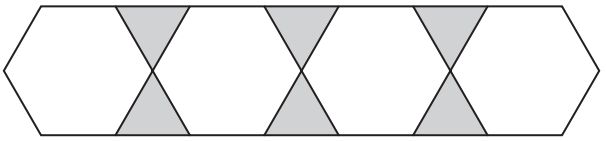

The sequence of patterns continues.

(a) In **pattern number 90**, how many hexagons and how many triangles will there be?

..... hexagons ..... triangles

2 marks

(b) In which pattern will there be **100 triangles**?

pattern number .....

1 mark

Sourced from SATs-Papers.co.uk

https://www.SATs-Papers.co.uk

12

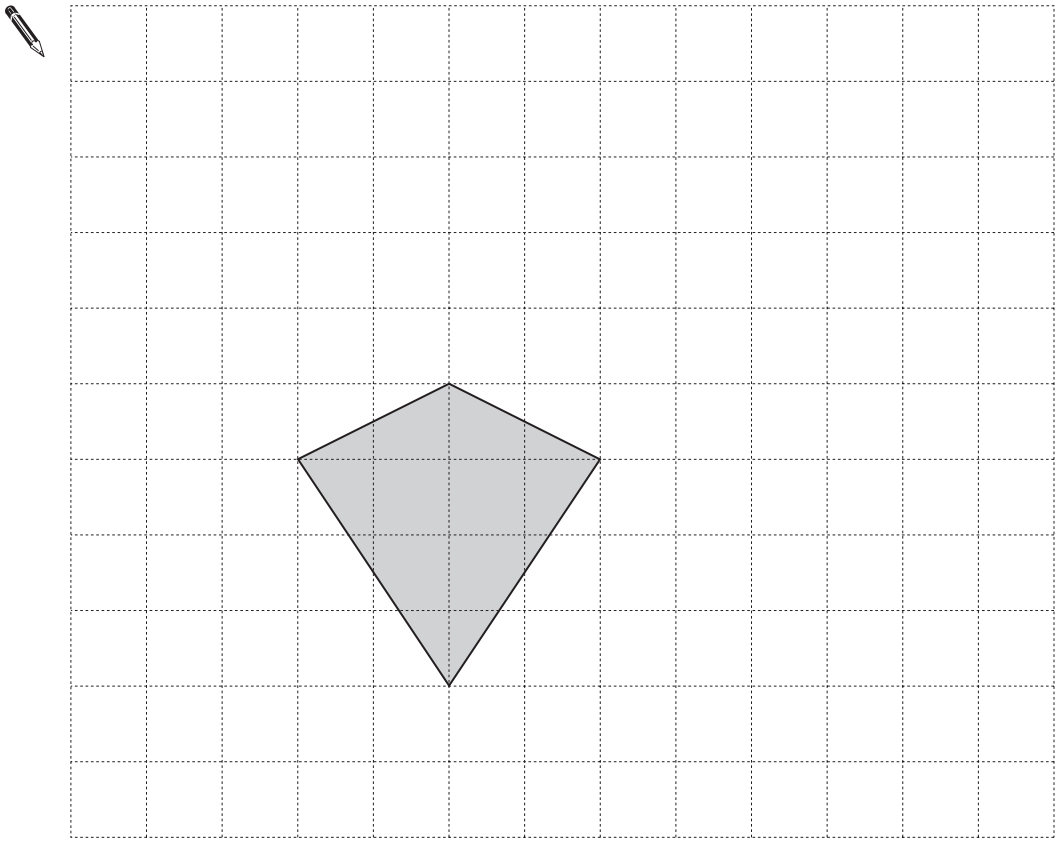

The diagram shows a kite drawn on a square grid.

Draw **five more** of these kites to show how they tessellate.

. . . .

. . . .

2 marks

Sourced from SATs-Papers.co.uk

https://www.SATs-Papers.co.uk

13 Use the expressions on cards P, Q, R, S and T to answer the questions below.

$3a + 1$	$2(a - 1)$	$a^2 - 2$	$(a + 1)^2$	$6 - a$
card P	card Q	card R	card S	card T

(a) When $a = 3$, which card has the **highest value**?

card ....
1 mark

(b) When $a = -3$, which card has the **highest value**?

card ....
1 mark

(c) Which card's value is **never negative** whatever the value of a?

card ....
1 mark

14 Look at the information in the box.

$$\frac{16}{80} = 20\%$$

The information can help you work out other number facts.

Fill in the missing numbers below.

$$\frac{32}{160} = \square\ \%$$

1 mark

$$\frac{16}{40} = \square\ \%$$

1 mark

$$\frac{\square}{80} = 60\ \%$$

1 mark

Sourced from SATs-Papers.co.uk

https://www.SATs-Papers.co.uk

15

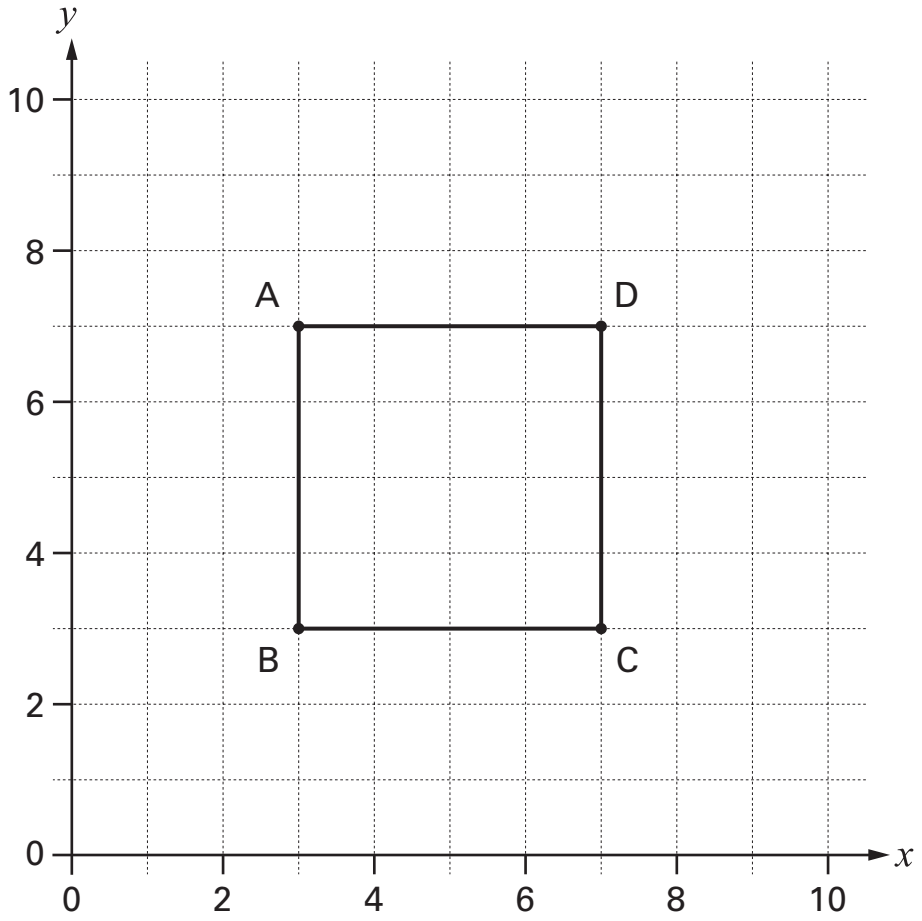

The graph shows square ABCD.

The equation of the straight line through **C** and **D** is $x = 7$

(a) What is the equation of the straight line through **B** and **C**?

..... 1 mark

(b) What is the equation of the straight line through **B** and **D**?

..... 1 mark

Sourced from SATs-Papers.co.uk https://www.SATs-Papers.co.uk

16 The pupils in a class recorded the length of time they took to do their maths homework.

The stem-and-leaf diagram shows the results, in minutes.

There are **25 pupils** in the class.

1	8	9							
2	1	2	3	3	6	6	6	6	7
3	0	2	3	5	8	9			
4	0	2	4	5	5	7			
5	0	4							

1 | 8 means 18 minutes

(a) The **shortest** time was **18** minutes.

What was the **longest** time?

..... minutes

1 mark

(b) What length of time was the **mode**?

..... minutes

1 mark

(c) What length of time was the **median**?

..... minutes

1 mark

Sourced from SATs-Papers.co.uk

https://www.SATs-Papers.co.uk

17 Fill in the missing powers.

The first one is done for you.

$$8 \times 7 \times 7 = 8 \times 7^{\boxed{2}}$$

$$6.3 \times 15^2 \times 15^3 = 6.3 \times 15^{\boxed{}}$$

1 mark

$$\frac{3 \times 12^6}{12^2} = 3 \times 12^{\boxed{}}$$

1 mark

18 A triangle has three sides that are **13 cm**, y **+ 8 cm** and **3**y **+ 1 cm** long.

The triangle is **isosceles**.

What could the lengths of the sides be?

There are three different answers.

Write all three answers.

First answer: ..... cm ..... cm ..... cm

Second answer: ..... cm ..... cm ..... cm

Third answer: ..... cm ..... cm ..... cm

3 marks

Sourced from SATs-Papers.co.uk

https://www.SATs-Papers.co.uk

19

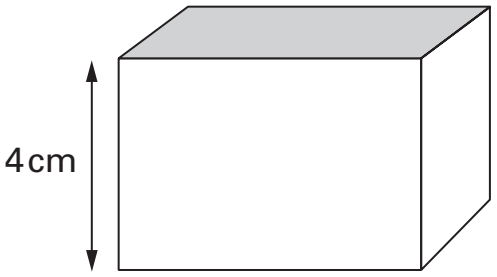

(a) The height of a cuboid is **4 cm**.

Not drawn accurately

The volume of the cuboid is **100 cm^3**

What is the area of the shaded face?

..... cm^2

1 mark

(b) The volume of another cuboid is **100 cm^3**

None of its dimensions is 4 cm.

What could the dimensions of this cuboid be?

..... cm by ..... cm by ..... cm

1 mark

(c)

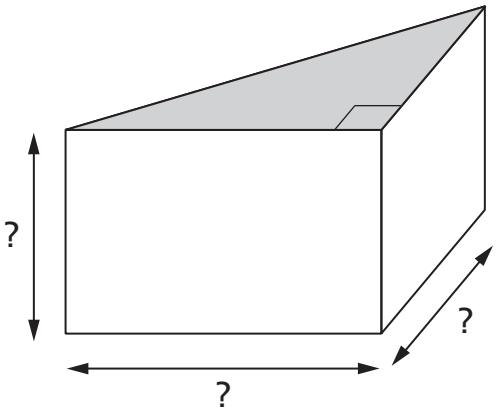

A prism has a cross-section that is a right-angled triangle.

Its volume is **100 cm^3**

Not drawn accurately

What could the dimensions of this prism be?

..... cm by ..... cm by ..... cm

1 mark

Sourced from SATs-Papers.co.uk
https://www.SATs-Papers.co.uk

20 A teacher tells her pupils:

> Think of a whole number between 1 and 10
>
> Multiply your number by 9, then
>
> add the digits together, then
>
> subtract 5
>
> Use the code A = 1, B = 2, etc. to change your answer to a letter.
>
> Think of a country beginning with your letter.

The teacher tells the pupils that they are thinking of Denmark and they are amazed.

Give a **mathematical reason** to show why this trick works.

. . . .

. . . .

2 marks

Sourced from SATs-Papers.co.uk

https://www.SATs-Papers.co.uk

21

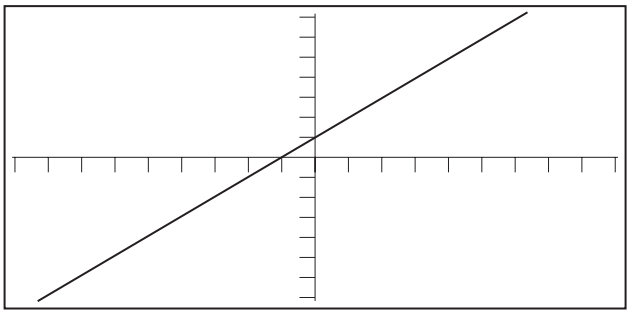

Asha uses a graphic calculator to draw the graph of $y = x + 1$

$y = x + 1$

Then she enters the equation of another line.

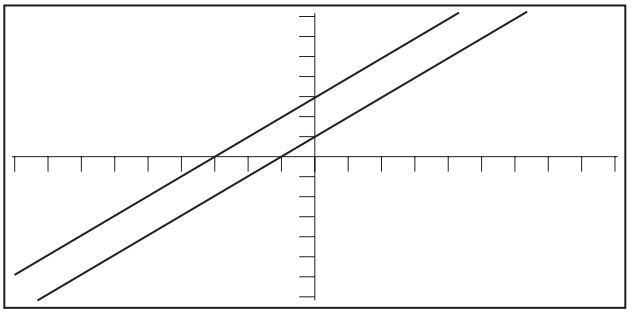

This new line is **parallel** to the line $y = x + 1$

(a) Which equation below is the equation of the new line?

Put a ring round the correct answer.

$y = 3x + 1$ $\quad$ $y = x + 3$ $\quad$ $3y = x + 1$ $\quad$ $y = 3x + 3$

1 mark

(b)

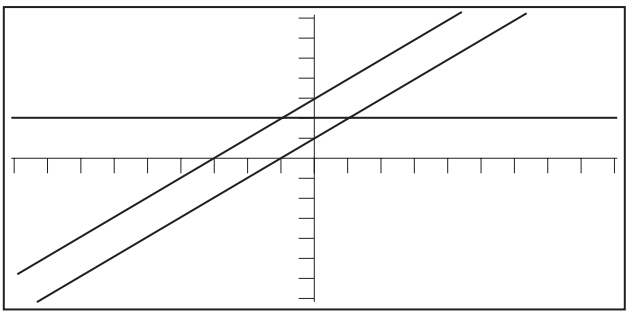

Then Asha enters the equation of a different line.

This line is **parallel** to the x**-axis**.

What is the equation of this line?

1 mark

Sourced from SATs-Papers.co.uk

https://www.SATs-Papers.co.uk

22 Two travel agents offer a week in Spain for the same original price.

‘**Sun**’ travel agent	‘**Relax**’ travel agent
Week in Spain	Week in Spain
Book early and get **20% off** original price	Book early and get **25% off** original price

Jane and Rosa both **book early** for this holiday.

Jane uses ‘Sun’ travel agent. Rosa uses ‘Relax’ travel agent.

Jane pays **£16 more** than Rosa.

What was the original price of the holiday?

£

2 marks

Sourced from SATs-Papers.co.uk

https://www.SATs-Papers.co.uk

23

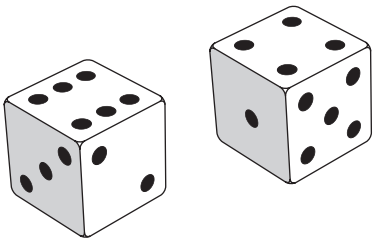

I have two fair dice, each numbered 1 to 6

I am going to throw the two dice.

What is the probability that the **sum** of the numbers on the dice will be a **square number**?

. . . .

. . . .

2 marks

Sourced from SATs-Papers.co.uk

https://www.SATs-Papers.co.uk

24 (a) Look at this inequality.

$$y + 2 < 3$$

Which values of y below make the inequality true?

Tick (✓) all correct values.

–2	–1	0	1	2
☐	☐	☐	☐	☐

1 mark

(b) Now look at this inequality.

$$y + 2 < 3y$$

Which values of y below make the inequality true?

Tick (✓) all correct values.

–2	–1	0	1	2
☐	☐	☐	☐	☐

1 mark

(c) James says:

'I can think of a value of y that makes both inequalities true'.

Show that James is **wrong**.

1 mark

Sourced from SATs-Papers.co.uk

https://www.SATs-Papers.co.uk

BLANK PAGE

Sourced from SATs-Papers.co.uk
https://www.SATs-Papers.co.uk

BLANK PAGE

Sourced from SATs-Papers.co.uk
https://www.SATs-Papers.co.uk

© Qualifications and Curriculum Authority 2004
QCA, Years 7 and 8 Team, 83 Piccadilly, London W1J 8QA

Order refs:
QCA/04/1164 (pupil pack)
QCA/04/1161 (teacher pack)
Sourced from SATs-Papers.co.uk https://www.SATs-Papers.co.uk