Key stage 1

2001

# Mathematics booklet

**Name**

Score

Level and grade

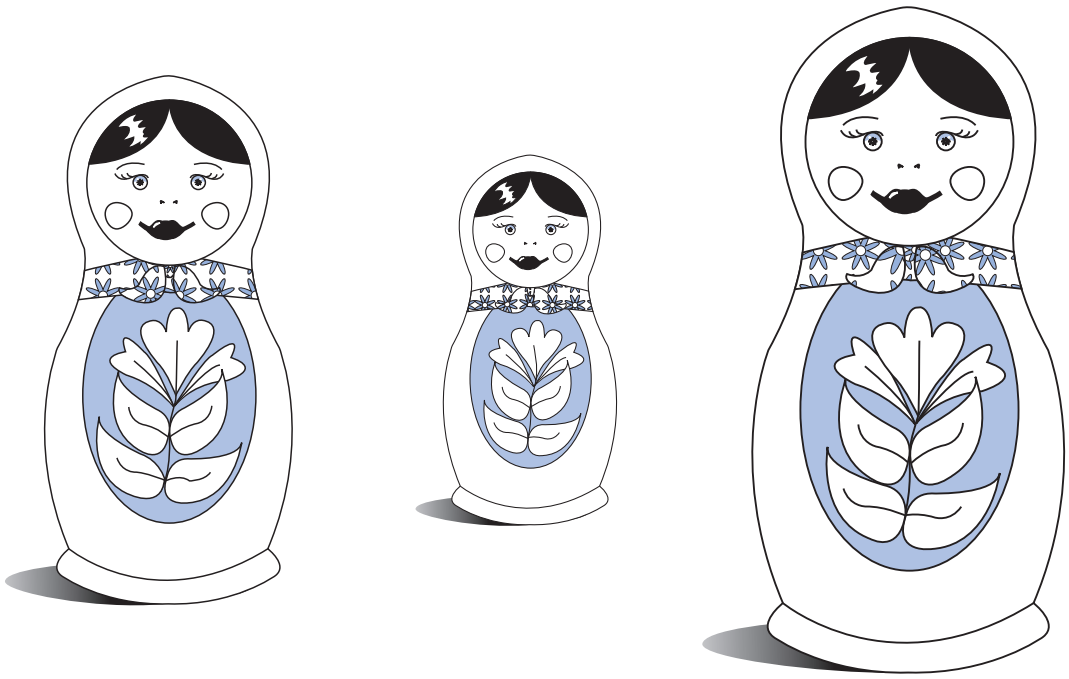

Sourced from SATs-Papers.co.uk

https://www.SATs-Papers.co.uk

Sourced from SATs-Papers.co.uk https://www.SATs-Papers.co.uk

## Practice question

a

1

b

2

c

3

d

4

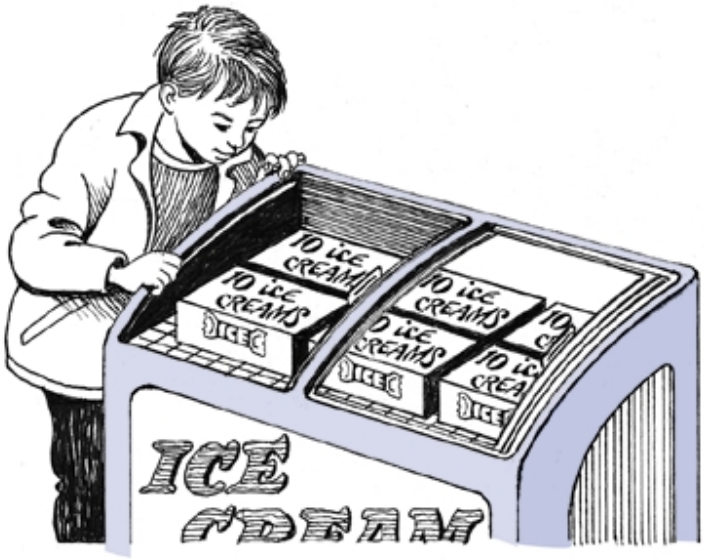


boxes

e

5

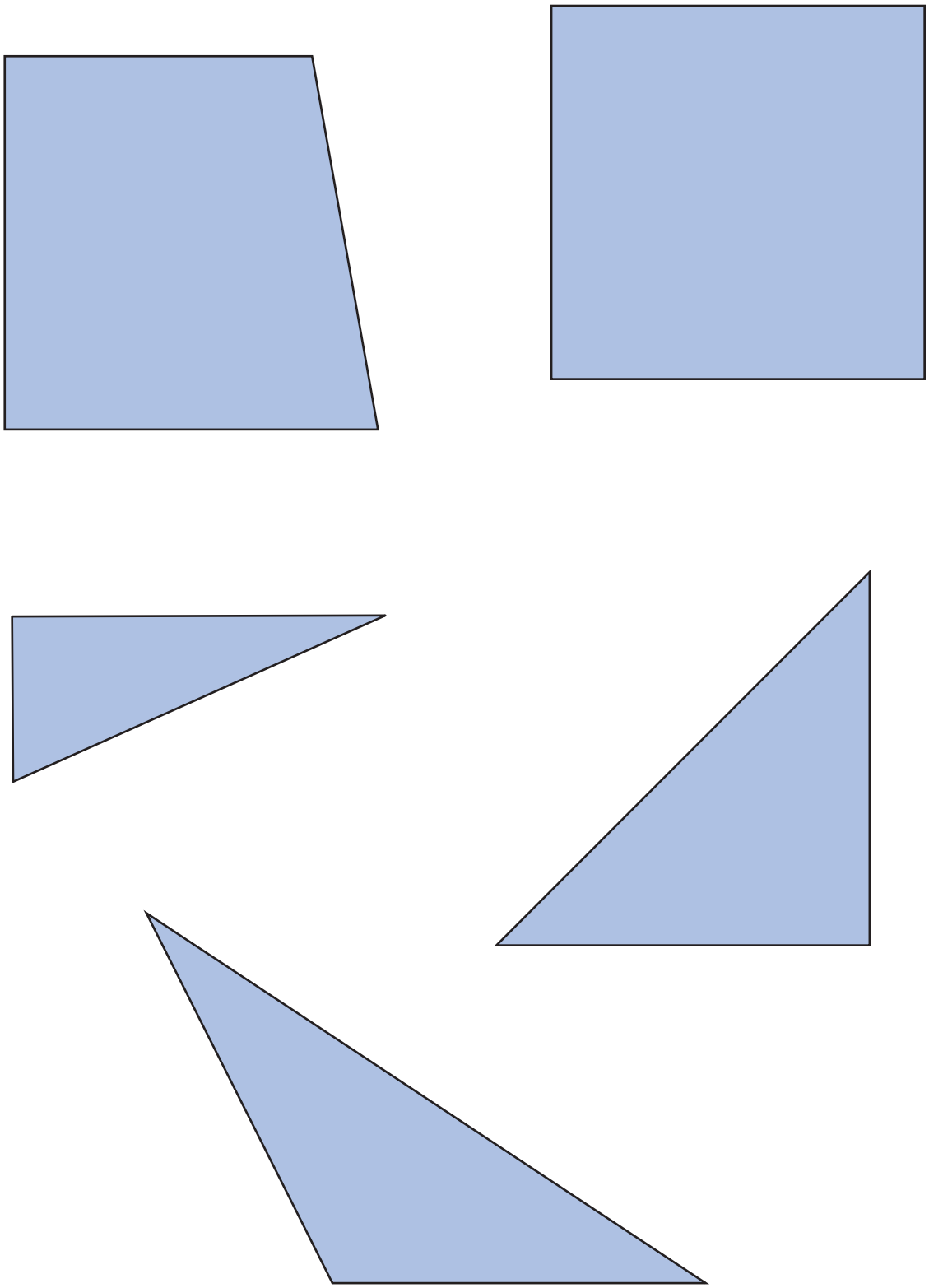

Sourced from SATs-Papers.co.uk https://www.SATs-Papers.co.uk

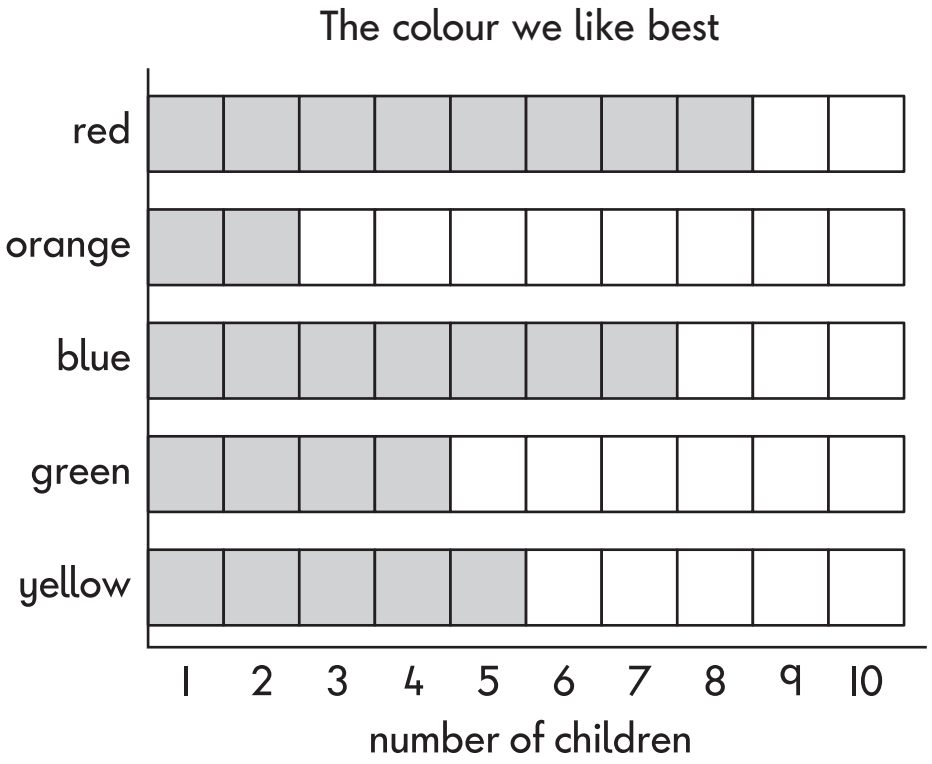

Some children made this graph.

## Practice question

Look at the graph.

Which colour do **5** children like best?

Look at the graph.

6 How many children like **red** best? children

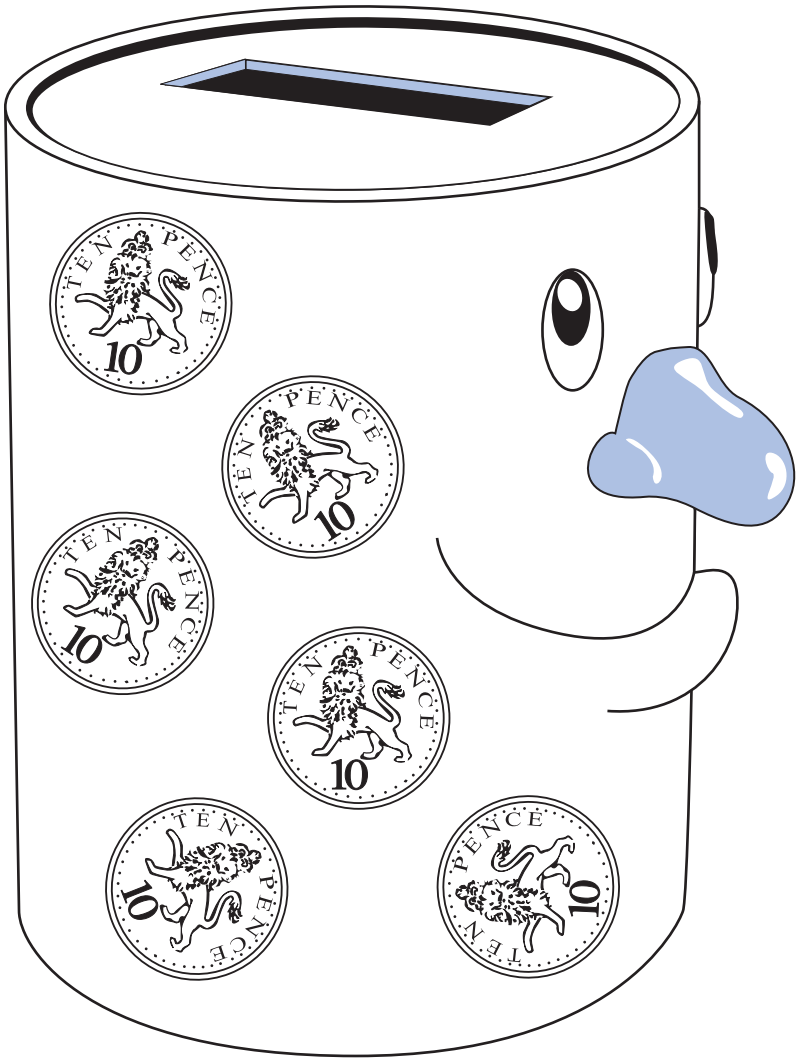

7 How much money is in the money box?

p

Look at these cards.

| 3 | 1 | 4 | 2 | 6 |
|---|---|---|---|---|

8 Use one card each time to make these correct.

7 + ☐ = 10

10 − ☐ = 4

9 Write the answers.

5 + 10 = ☐

15 + 10 = ☐

25 + 10 = ☐

10 Tick (✓) the shape which has **more than half** blue.

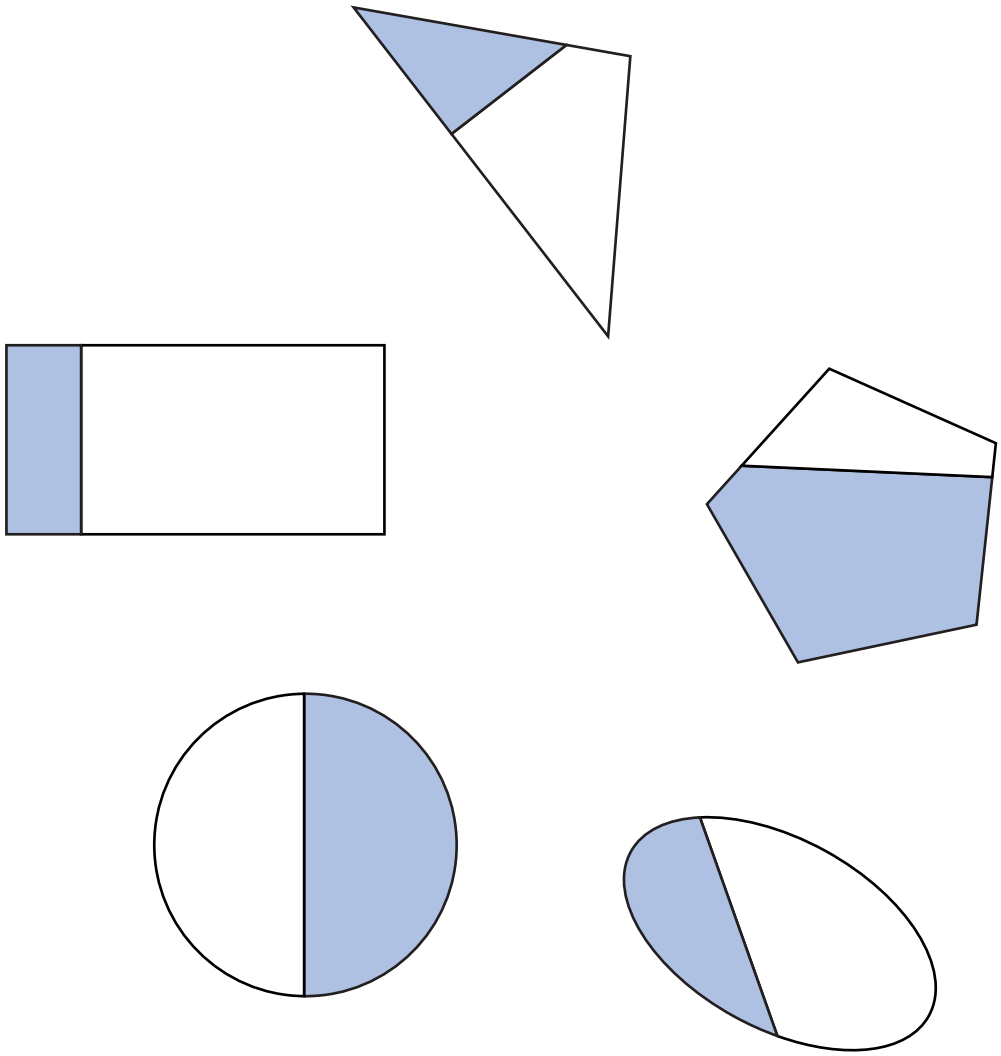

11 Draw arrows to show which shapes belong in the set.

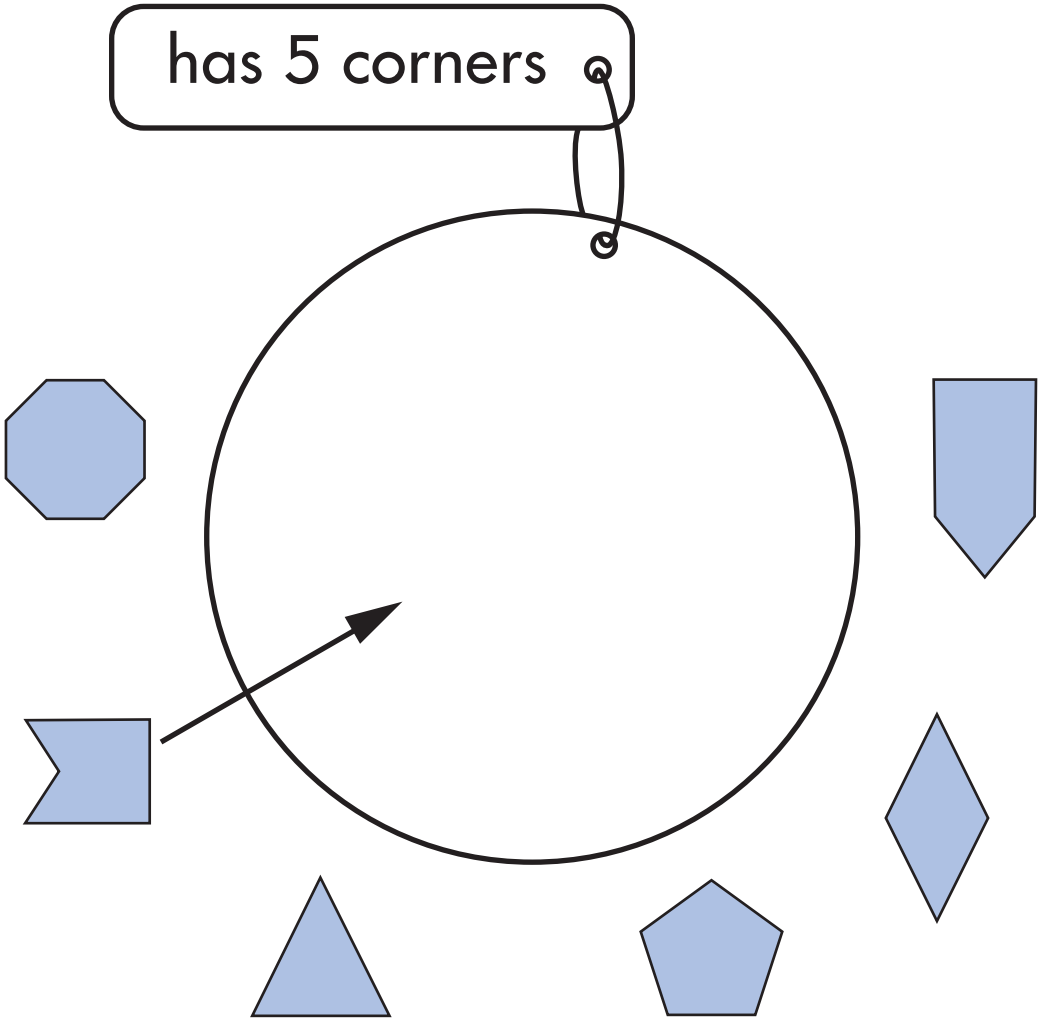


12 Add more **fives** until the total is **25**

5 + 5 +

13 Write the missing number in the box.

$$\square \times 10 = 50$$

The numbers in the shaded squares make a sequence.

14 Continue the sequence by shading more squares.

| | | | | | | |
|---|---|---|---|---|---|---|
| 1 | 2 | 3 | 4 | 5 | 6 | 7 |
| 8 | 9 | 10 | 11 | 12 | 13 | 14 |
| 15 | 16 | 17 | 18 | 19 | 20 | 21 |
| 22 | 23 | 24 | 25 | 26 | 27 | 28 |
| 29 | 30 | 31 | 32 | 33 | 34 | 35 |

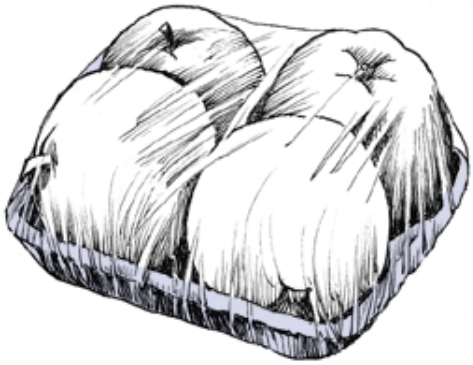

There are **4** apples in each pack.

Mrs Pullen buys **3** packs of apples.

15 How many apples does she buy? apples

16 Write the correct sign in each box.

58 ☐ 26 = 84

43 ☐ 17 = 26

33 ☐ 33 = 0

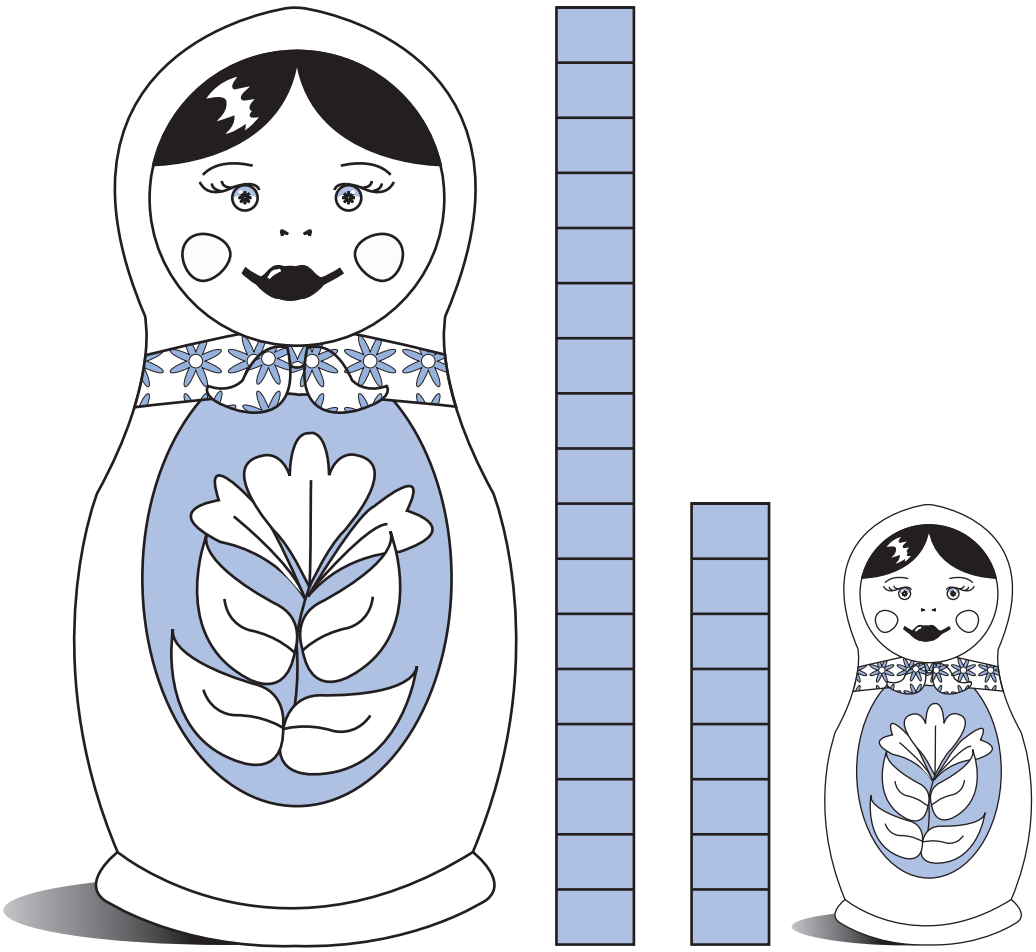

Ann measured the height of these 2 dolls in blocks.

17 How many blocks **taller** is the large doll?

blocks

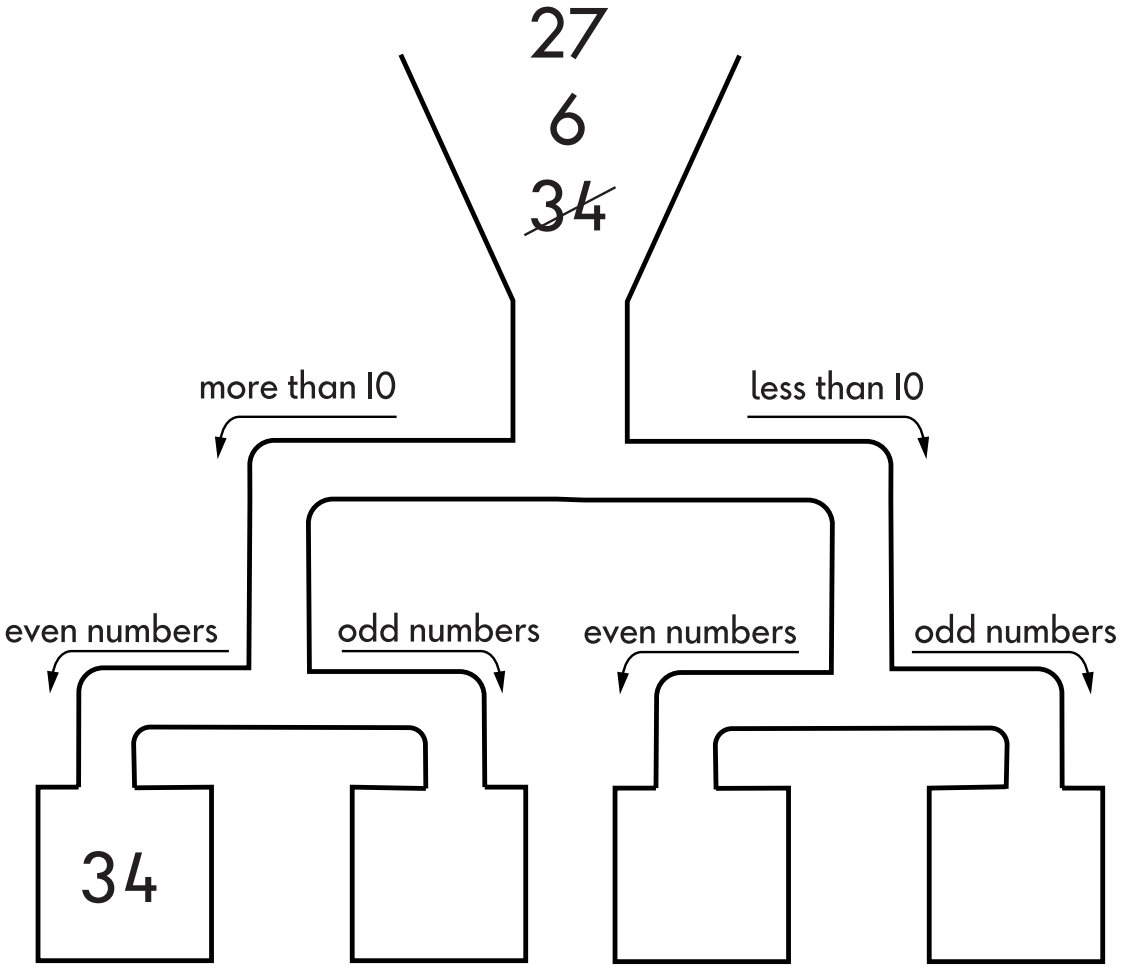

Here is a sorting diagram.

The number **34** has been sorted.

18 Sort the numbers **6** and **27**

Write them in the correct boxes on the diagram.

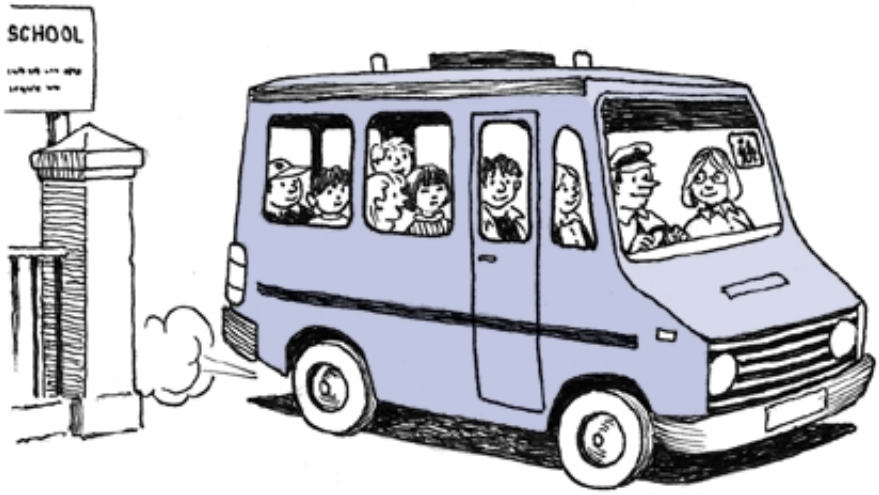

The bus left at **9 o'clock** to go to the zoo.

It arrived **1 hour and 15 minutes** later.

19 Draw a ring around the time it got to the zoo.

9:15 11:15 9:30

10:45 10:15

This table shows the ages of some children.

| Name | Age |
|---|---|
| Fred | 7 years 4 months |
| Harriet | 7 years 0 months |
| Isla | 6 years 10 months |
| Julian | 7 years 6 months |
| Kate | 6 years 11 months |
| Asim | 6 years 11 months |

20 How many children are older than Harriet? children

21 Who is the youngest?

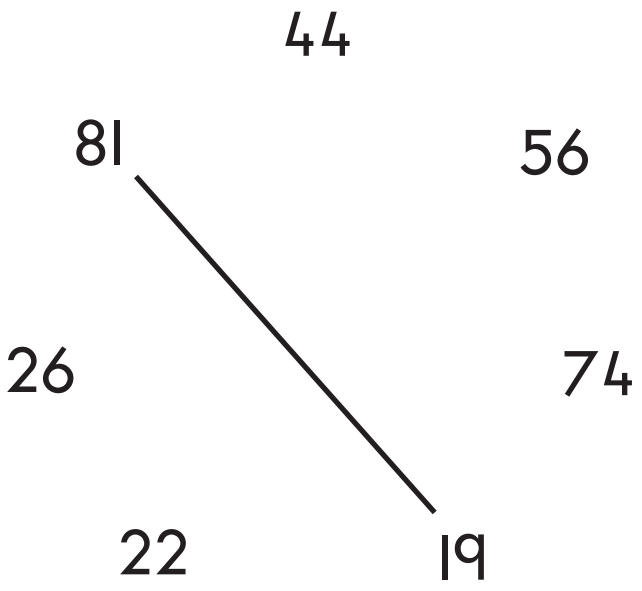

22 Join **two** other numbers which total **100**

23 Write the total.

100 + 90 + 80 = ☐

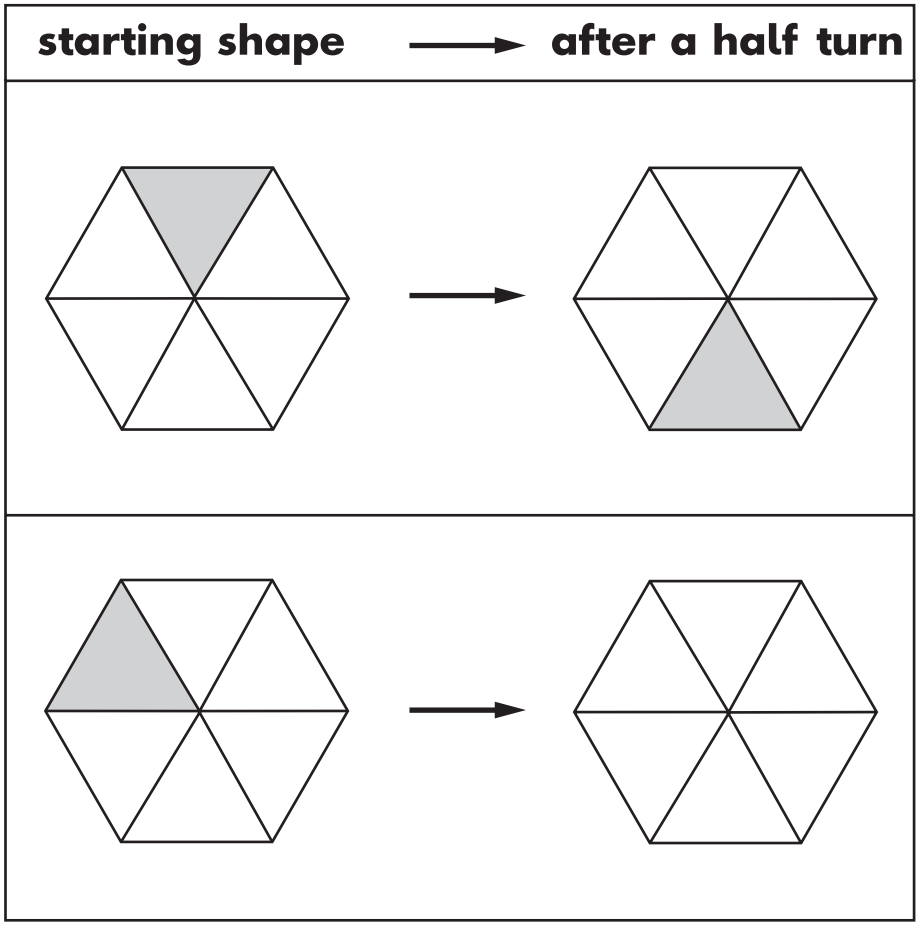

24 Shade the correct triangle in the last hexagon.

25 Match each number in a box to the nearest **10**

to the nearest **10** is

| | |
|---|---|
| 158 | 140 |
| 142 | 130 |
| 131 | 180 |
| | 160 |
| | 150 |
| | 120 |

26 Write the number which is half of **38**

27 Write **3** of these numbers in the empty boxes.

The numbers in the boxes must be in order.

309 410

908

701 1000

| | | | | |
|---|---|---|---|---|
| 998 | | | | 340 |
| largest | | | | smallest |

28 Write the missing number in the box.

$$\square \div 2 = 7$$

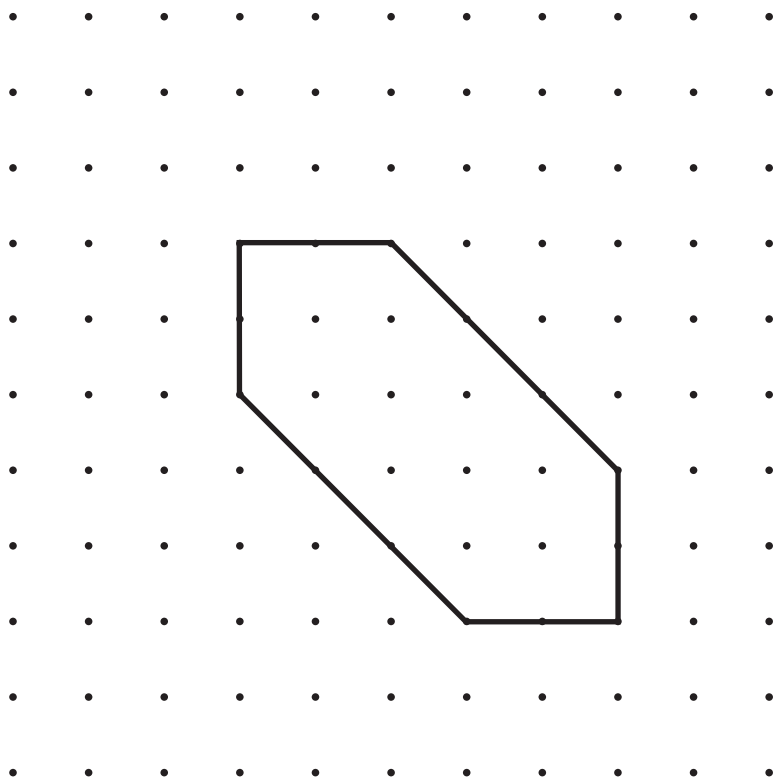

29 Draw the **2** lines of symmetry on this shape.

You may use a mirror.

30 Add together **24**, **67** and **45**

Show how you work it out in the box.

The total is

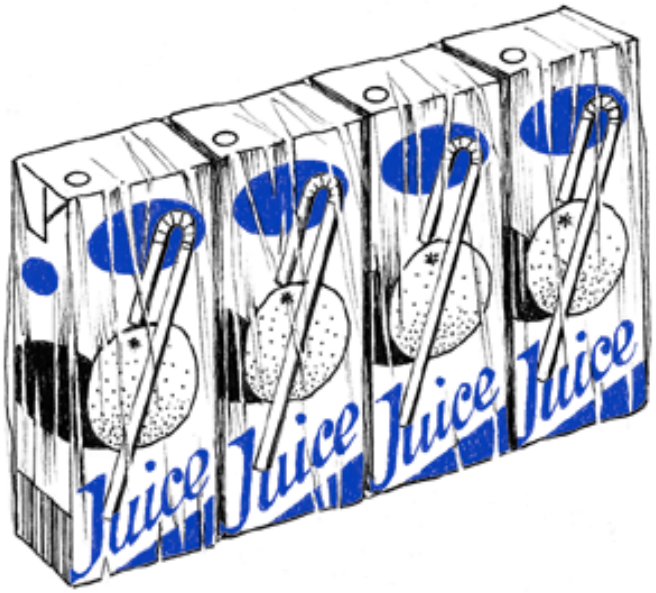

Sadi needs **26** cartons of juice for her party.

There are **four** cartons in a pack.

31 How many packs does she need to buy? packs

32 Write the answer.

$$51 - 27 = \square$$

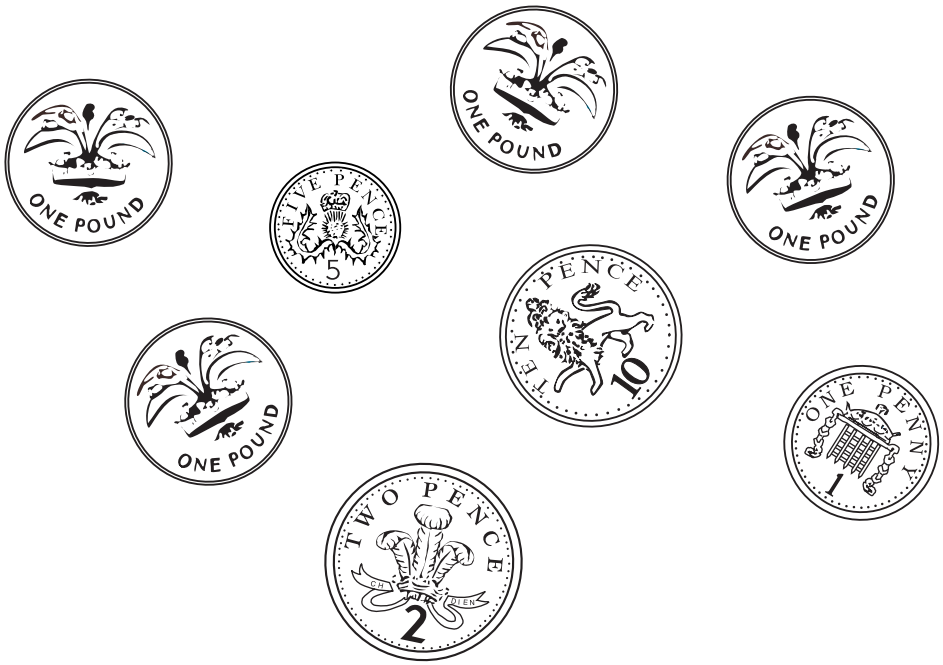

Ellen has a **£5** note.

She spends **£1.99**

33 Draw a ring around each coin she gets in her change.

34 Write the number in the box to make this correct.

$$60 - 40 = 20 + \square$$

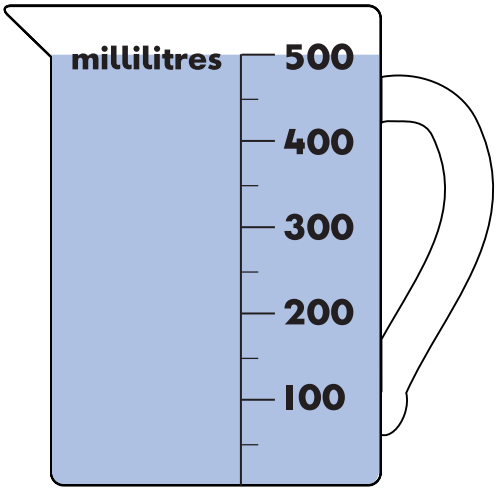

This jug has water in it.

Ravi pours **150 millilitres** of water out of this jug.

35 How much water will be left in the jug? _____ millilitres

Sourced from SATs-Papers.co.uk https://www.SATs-Papers.co.uk

© Qualifications and Curriculum Authority 2001

Ref: QCA/01/713 (pupil pack)
QCA/01/712 (teacher pack)

J00-6556/1

Sourced from SATs-Papers.co.uk https://www.SATs-Papers.co.uk