2023 national curriculum tests

Key stage 1

Mathematics

Paper 2: reasoning

First name	
Middle name	
Last name	

Total marks	

Sourced from SATs-Papers.co.uk https://www.SATs-Papers.co.uk

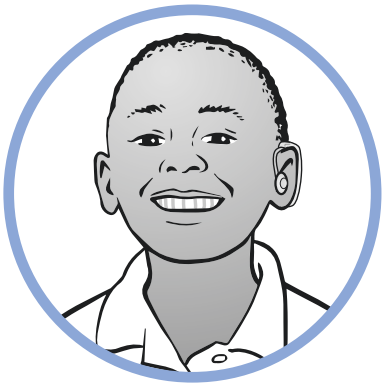

Ajay

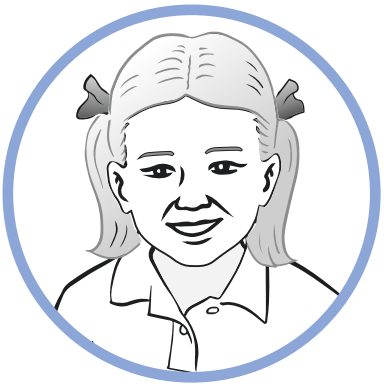

Amy

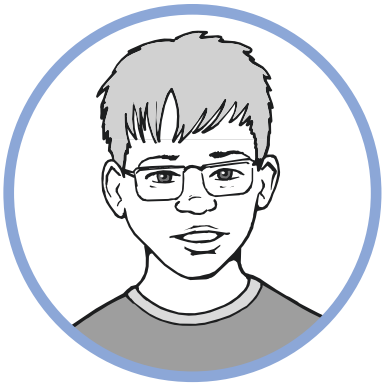

Ben

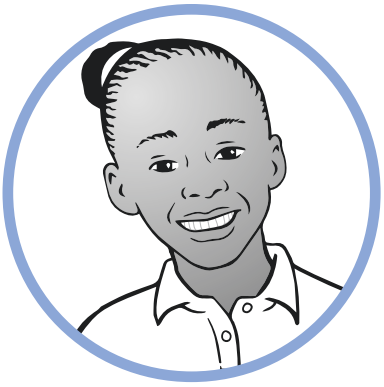

Kemi

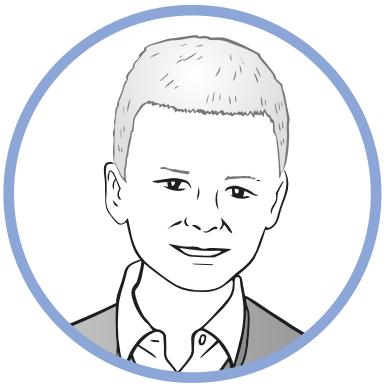

Sam

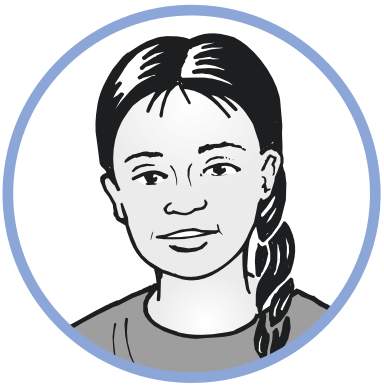

Sita

Sourced from SATs-Papers.co.uk https://www.SATs-Papers.co.uk

Practice question

Sita

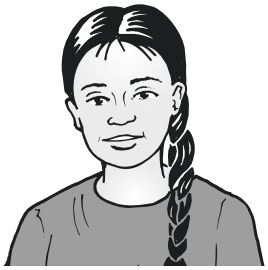

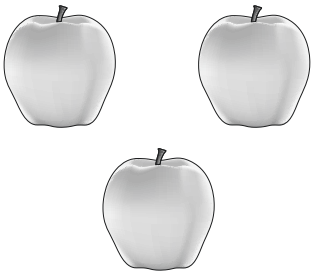

Amy

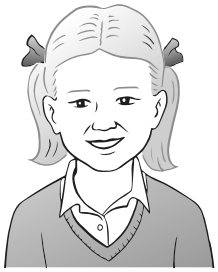

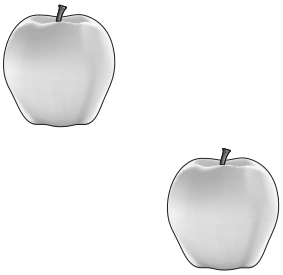

apples

1

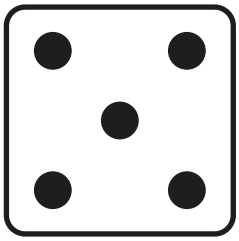

5 3 2 7

1 mark

Sourced from SATs-Papers.co.uk https://www.SATs-Papers.co.uk

2

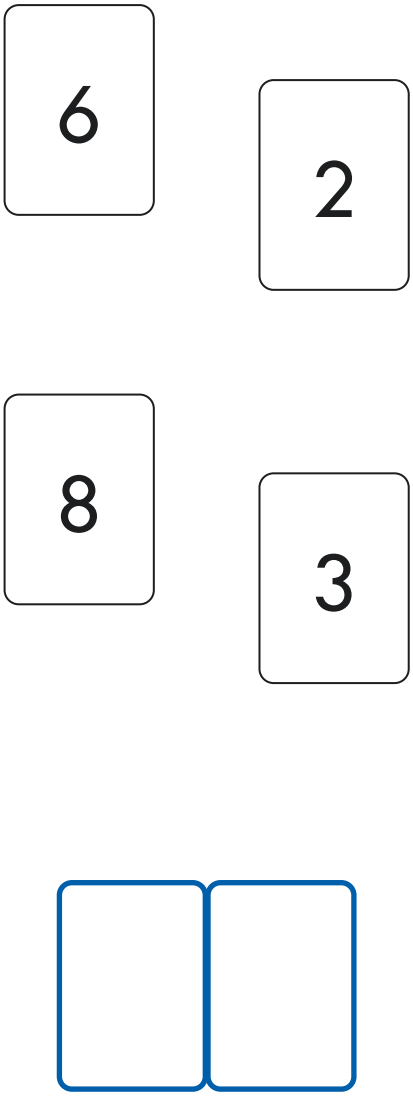

1 mark

3

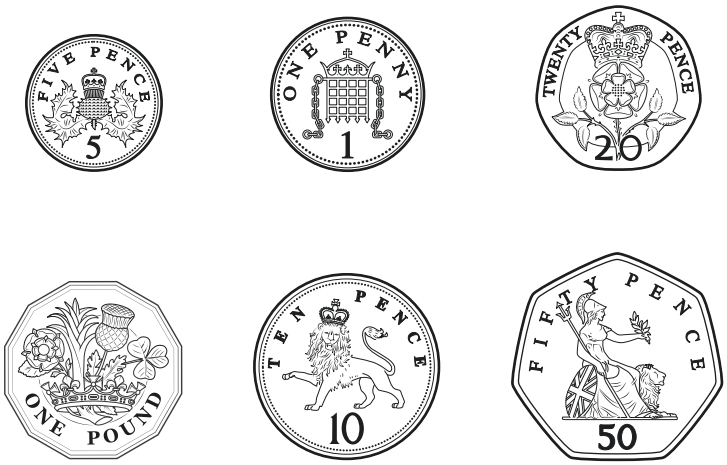

1 mark

Sourced from SATs-Papers.co.uk https://www.SATs-Papers.co.uk

4

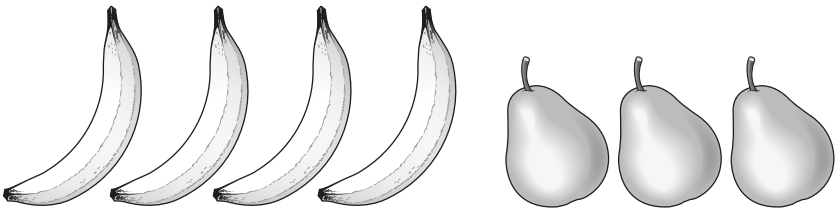

oranges

1 mark

5

1 mark

6 Match the words to the correct numerals.

One is done for you.

ninety-nine	16
	60
sixteen	43
	99
forty-three	34

1 mark

Sourced from SATs-Papers.co.uk https://www.SATs-Papers.co.uk

7 This block diagram shows how many animals are in a pond.

There are **4 ducks** in the pond. 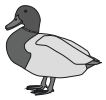

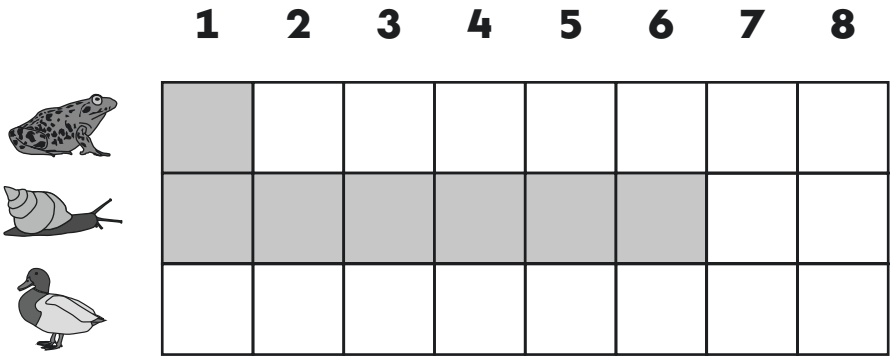

Complete the block chart.

1 mark

8

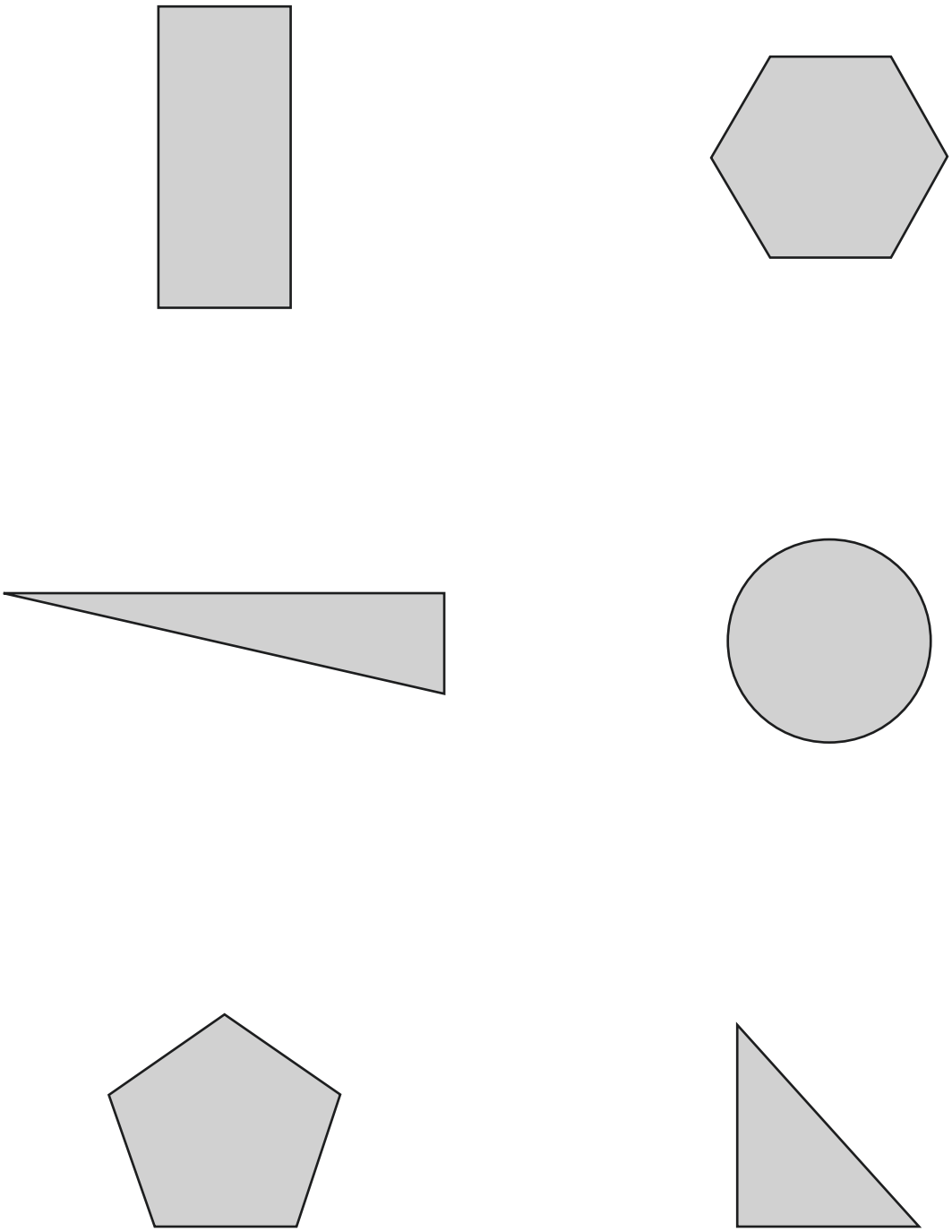

Tick the **two** shapes with the same number of sides.

1 mark

Sourced from SATs-Papers.co.uk https://www.SATs-Papers.co.uk

9 Each object looks like a **cuboid**, **cone** or **cylinder**.

Complete the table.

One is done for you.

Object	Cuboid	Cone	Cylinder
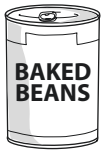			✓
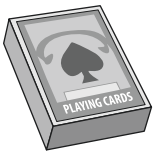			
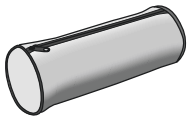			
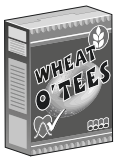			
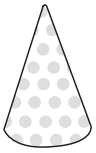			

1 mark

10

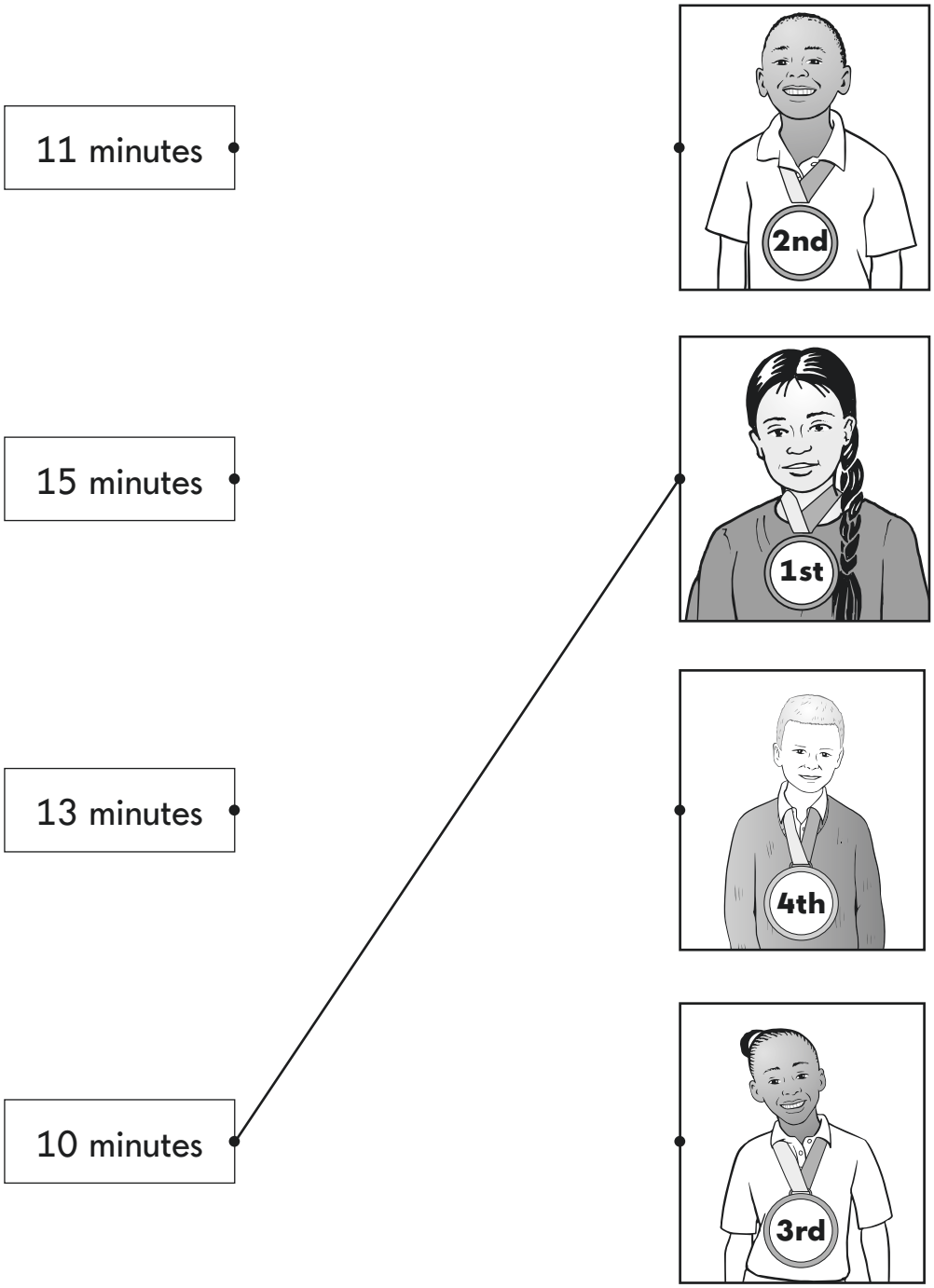

Four children run a race.

The medals show their finishing position.

Match each time to the child's position.

One is done for you.

1 mark

Sourced from SATs-Papers.co.uk https://www.SATs-Papers.co.uk

11 Look at these signs.

<	=	>

Write the correct sign in each box.

21 ☐ 12

48 ☐ 64

55 ☐ 55

1 mark

12

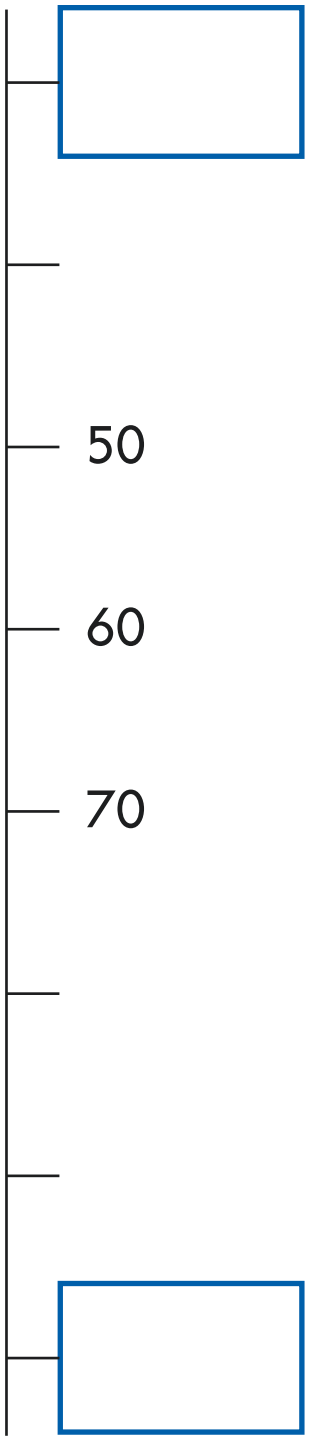

Write the correct number in each box on the number line.

1 mark

Sourced from SATs-Papers.co.uk https://www.SATs-Papers.co.uk

13

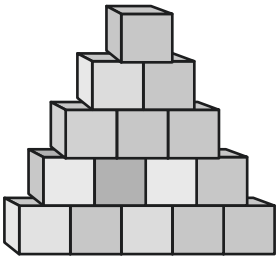

Ben wants to build a tower with **15** blocks.

He only has **9** blocks.

How many **more** blocks does Ben need?

blocks

1 mark

14 Match **all** the pairs of numbers that add to **20**

One is done for you.

5	13
7	11
4	15
9	16

1 mark

15 Ben draws a tally chart of the birds he sees in his garden.

Complete Ben's tally chart.

Bird	Tally of birds	Number of birds
robin 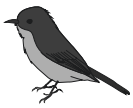	|||	3
blue tit 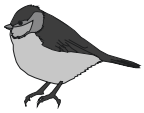	~~||||~~ |	
sparrow 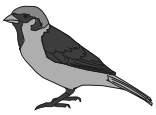		10

1 mark

16

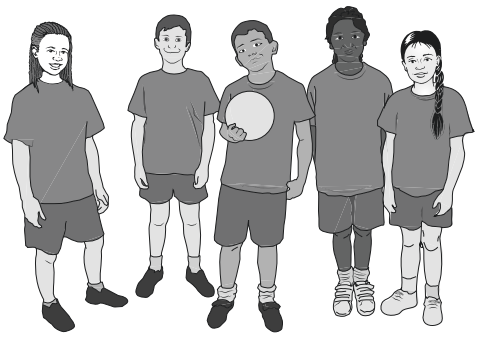

6 teams play football.

Each team has **5** children.

How many children play football **altogether**?

children

1 mark

Sourced from SATs-Papers.co.uk https://www.SATs-Papers.co.uk

17

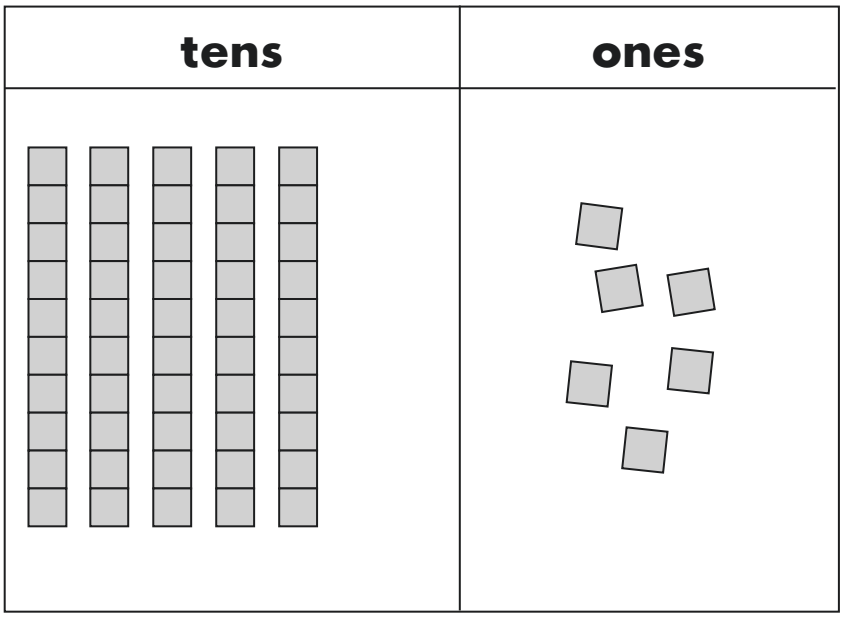

Kemi uses tens and ones to show **56**

She adds **2 more tens**.

What is her **new** number?

1 mark

18 Ben has **26** cards.

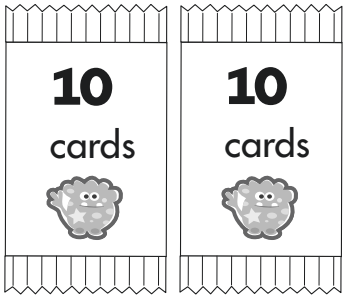

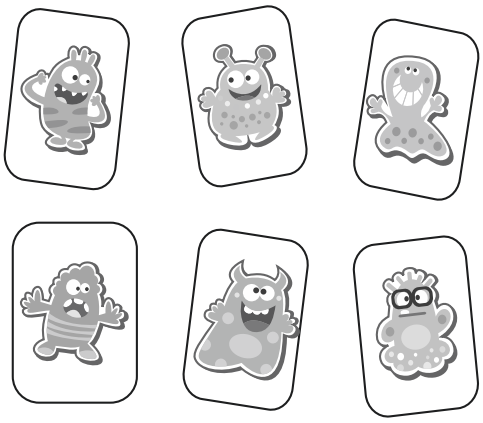

Sita has **32** cards.

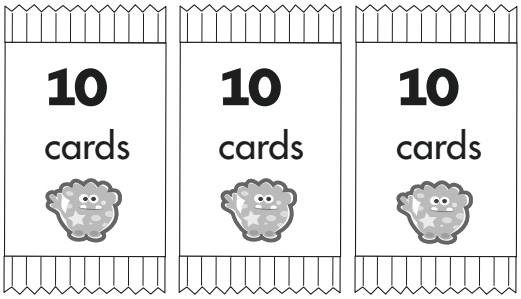

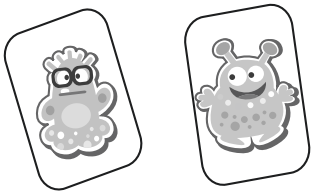

How many cards do Ben and Sita have **altogether**?

cards

1 mark

Sourced from SATs-Papers.co.uk https://www.SATs-Papers.co.uk

19 Look at these signs:

$\times$ $+$ $-$ $\div$

Write one sign in each box to make the number sentences correct.

One is done for you.

$5 \boxed{\times} 4 = 20$

$8 \boxed{} 2 = 16$

$30 \boxed{} 10 = 3$

$7 \boxed{} 6 = 13$

2 marks

20 Write the missing numbers to continue the number pattern.

7 + 3 = 10

17 + 3 = 20

☐ + 3 = 30

☐ + 3 = ☐

47 + 3 = 50

1 mark

Sourced from SATs-Papers.co.uk https://www.SATs-Papers.co.uk

21

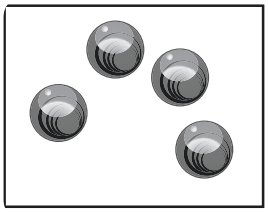

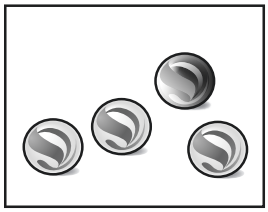

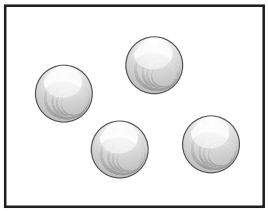

These marbles are sorted into groups.

Circle **two** calculations that show the total number of marbles.

3×3

3×4

$4 + 4 + 4$

$3 + 3 + 3$

1 mark

22 Here is a calculation.

$$\frac{1}{4} \text{ of } 8 = \boxed{2}$$

Now complete the calculations below.

$$\frac{2}{4} \text{ of } 8 = \boxed{}$$

$$\frac{3}{4} \text{ of } 8 = \boxed{}$$

1 mark

Sourced from SATs-Papers.co.uk https://www.SATs-Papers.co.uk

23 This is Ben's money.

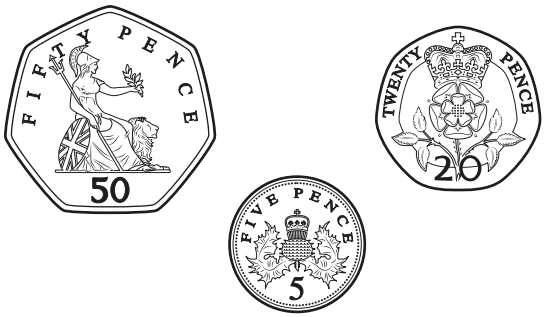

This is Sita's money.

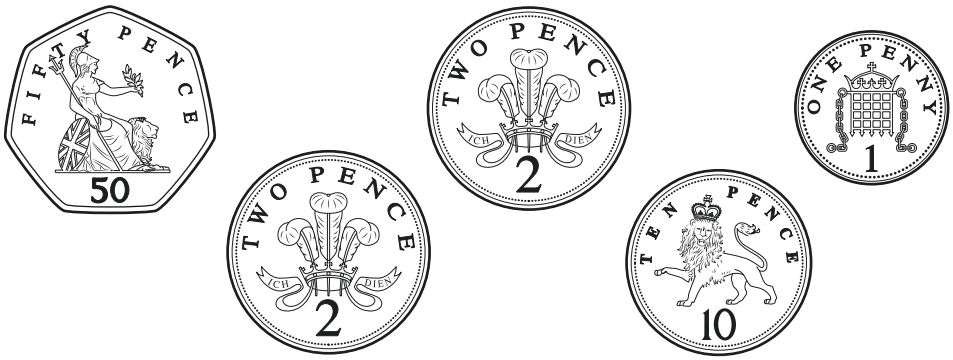

How much **more** money does Ben have than Sita?

p

1 mark

24 Sam has some toy cars.

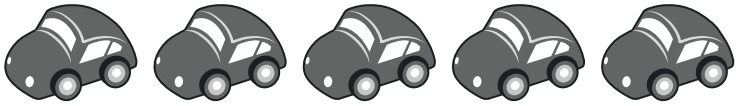

The picture shows $\frac{1}{2}$ of his cars.

How many toy cars does Sam have **altogether**?

cars

1 mark

25 Look at the two calculations.

Each ☆ is worth the **same** number.

Write the answer to the second calculation.

☆ + ☆ = 20

☆ × ☆ = ☐

1 mark

Sourced from SATs-Papers.co.uk https://www.SATs-Papers.co.uk

26

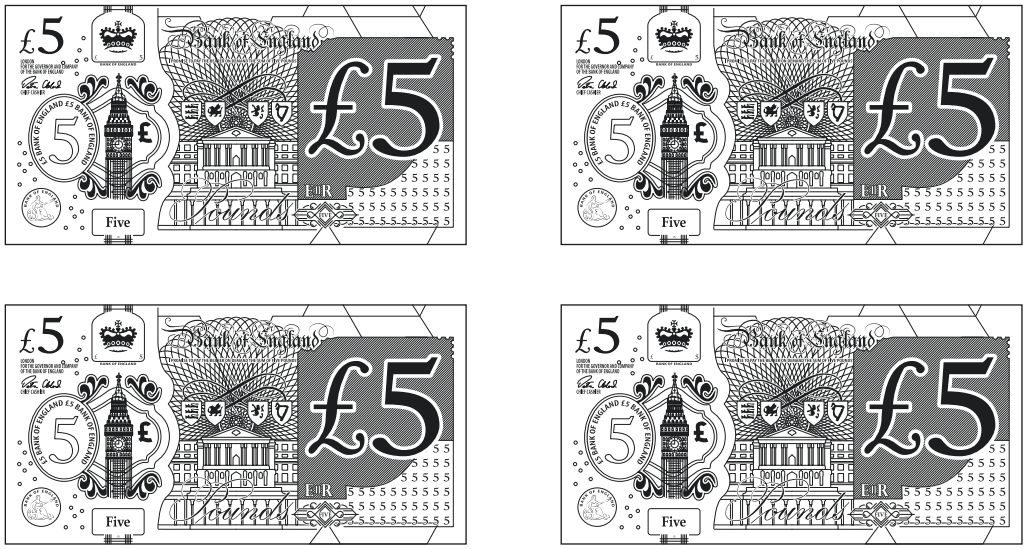

Sam buys a book for **£17**

He pays with **four £5** notes.

How much change does Sam get?

£

1 mark

27

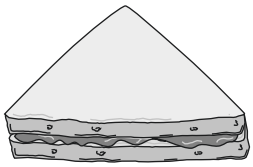

Amy makes **24** sandwiches for a party.

9 children come to the party.

Each child eats **2** sandwiches.

How many sandwiches are **left**?

Show your working

sandwiches

2 marks

Sourced from SATs-Papers.co.uk https://www.SATs-Papers.co.uk

28

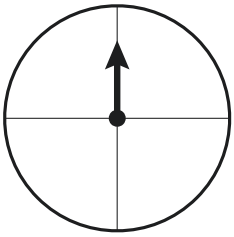

Here is a spinner.

The arrow moves a $\frac{1}{4}$ turn **anti-clockwise**.

Tick the new position of the arrow.

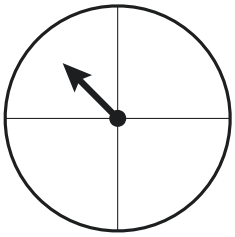

☐

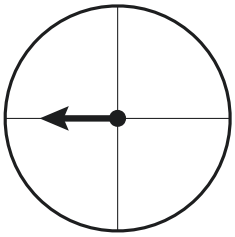

☐

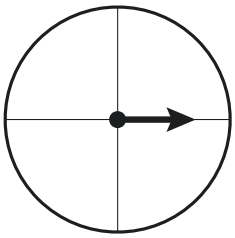

☐

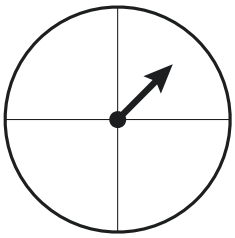

☐

1 mark

29

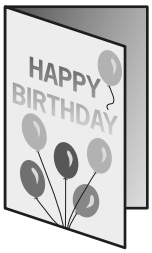

Kemi sends a card, a gift and a letter.

card
32 g

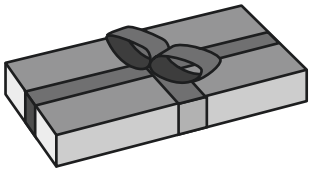

gift
47 g

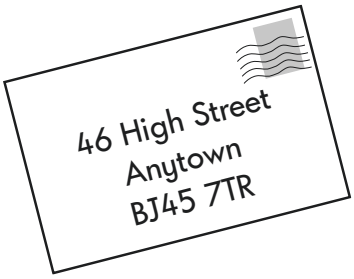

letter
? g

Altogether the card, gift and letter weigh **100** grams.

How much does the **letter** weigh?

Show your working

grams

2 marks

Sourced from SATs-Papers.co.uk https://www.SATs-Papers.co.uk

30 Write a digit in each box to complete this number sentence.

| 3 | | + | | 2 | = 50

1 mark

31 Sita solved this calculation.

$$16 - 4 = 12$$

Circle **all** of the calculations that show how Sita could check her answer.

$16 + 4$

$4 + 12$

$4 + 16$

$12 + 4$

1 mark

32 Here is part of a number pattern.

The numbers increase by **five** each time.

2 7 12 17 22

Write the next **even** number in the pattern.

1 mark

End of test

Sourced from SATs-Papers.co.uk https://www.SATs-Papers.co.uk

[BLANK PAGE]

Please do not write on this page.

Standards & Testing Agency

2023 key stage 1 mathematics
Paper 2: reasoning
Print version product code: STA/23/8708/p ISBN: 978-1-78957-622-1
Electronic PDF version product code: STA/23/8708/e ISBN: 978-1-78957-642-9

For more copies
Additional printed copies of this booklet are not available. It can be downloaded from https://www.primaryassessmentgateway.education.gov.uk during May 2023, or afterwards from https://www.gov.uk/government/collections/national-curriculum-assessments-practice-materials.

© Crown copyright 2023

Re-use of Crown copyright in test materials
Subject to the exceptions listed below, the test materials on this website are Crown copyright and you may re-use them (not including logos) free of charge in any format or medium in accordance with the terms of the Open Government Licence v3.0 which can be found on the National Archives website and accessed via the following link: www.nationalarchives.gov.uk/doc/open-government-licence. When you use this information under the Open Government Licence v3.0, you should include the following attribution: 'Contains material developed by the Standards and Testing Agency for 2023 national curriculum assessments and licensed under Open Government Licence v3.0' and where possible provide a link to the licence.

OGL

Exceptions – third-party copyright content in test materials
You must obtain permission from the relevant copyright owners, as listed in the '2023 key stage 1 tests copyright report', for re-use of any third-party copyright content which we have identified in the test materials, as listed below. Alternatively, you should remove the unlicensed third-party copyright content and/or replace it with appropriately licensed material.

Third-party content
These materials contain no third-party copyright content.

If you have any queries regarding these test materials, contact the national curriculum assessments helpline on 0300 303 3013 or email assessments@education.gov.uk.

Sourced from SATs-Papers.co.uk https://www.SATs-Papers.co.uk