2018 national curriculum tests

Key stage 2

Mathematics

Paper 2: reasoning

First name						
Middle name						
Last name						
Date of birth	Day		Month		Year	
School name						
DfE number						

Sourced from SATs-Papers.co.uk https://www.SATs-Papers.co.uk

G 0 0 0 7 0 A 0 1 2 4

[BLANK PAGE]

Please do not write on this page.

Sourced from SATs-Papers.co.uk https://www.SATs-Papers.co.uk

Instructions

You **must not** use a calculator to answer any questions in this test.

Questions and answers

You have **40 minutes** to complete this test.

Follow the instructions for each question.

Work as quickly and as carefully as you can.

If you need to do working out, you can use the space around the question.
Do not write over any barcodes.

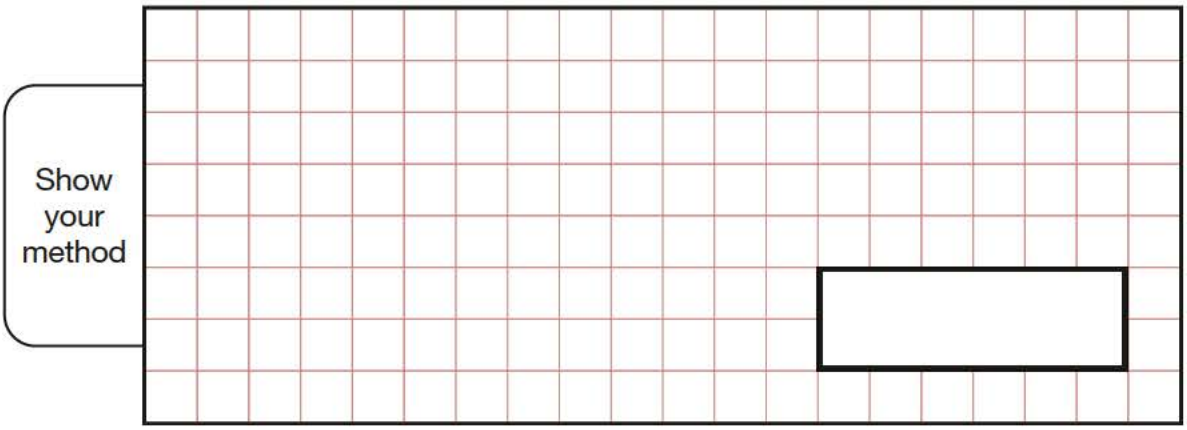

Some questions have a method box like this:

For these questions, you may get a mark for showing your method.

If you cannot do a question, **go on to the next one**.
You can come back to it later, if you have time.

If you finish before the end, **go back and check your work**.

Marks

The number under each line at the side of the page tells you the number of marks available for each question.

Sourced from SATs-Papers.co.uk https://www.SATs-Papers.co.uk

1

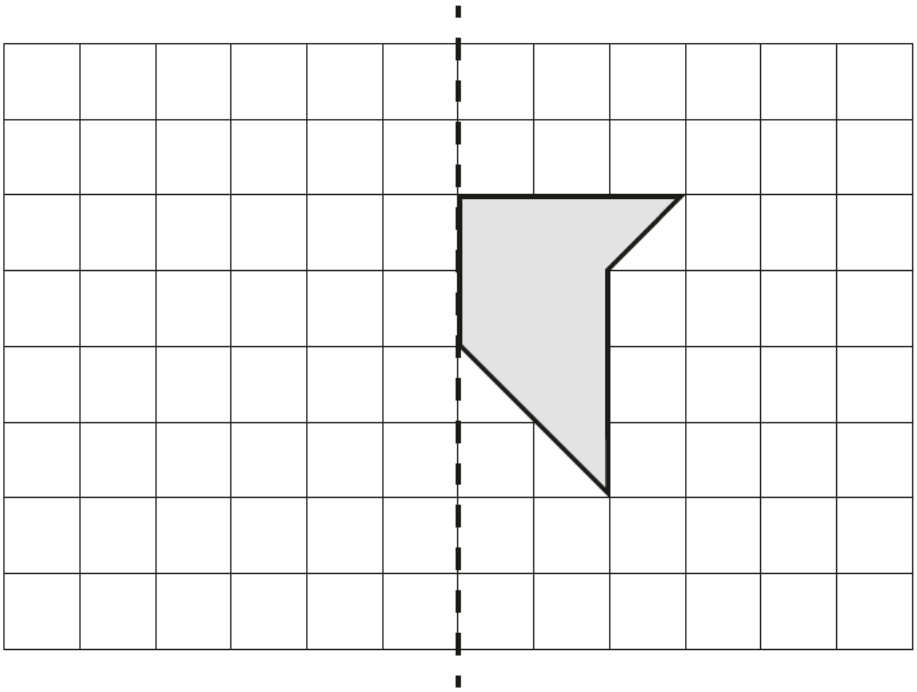

Here is a shape on a grid.

Complete the design so that it is symmetrical about the mirror line.

Use a ruler.

1 mark

Sourced from SATs-Papers.co.uk https://www.SATs-Papers.co.uk

2 Stefan completes this calculation.

$$\begin{array}{r} 9\ 5 \\ -\ 6\ 7 \\ \hline 2\ 8 \end{array}$$

Write an **addition** calculation he could use to check his answer.

$$\begin{array}{r} \square\square \\ +\ \square\square \\ \hline \square\square \end{array}$$

1 mark

3

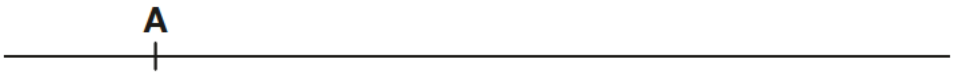

On the line below, mark the point that is 6.7 centimetres from A.

1 mark

4

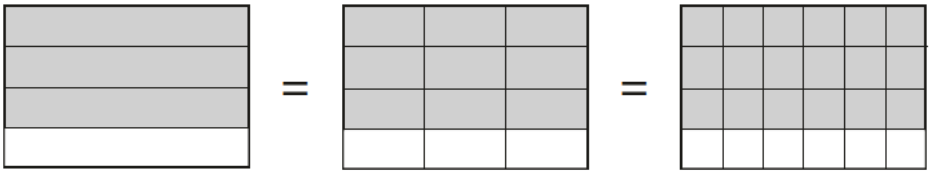

These diagrams show three equivalent fractions.

Write the missing values.

$$\frac{3}{4} = \frac{9}{\square} = \frac{\square}{24}$$

1 mark

Sourced from SATs-Papers.co.uk https://www.SATs-Papers.co.uk

5 Here are the temperatures in four cities at midnight and at midday.

	Temperature	
City	**At midnight**	**At midday**
Paris	–4°C	–2°C
Oslo	–13°C	–7°C
Rome	3°C	10°C
Warsaw	–6°C	2°C

At **midnight**, how many degrees colder was Paris than Rome?

degrees

1 mark

Which city was 6 degrees colder at midnight than at midday?

_____

1 mark

Sourced from SATs-Papers.co.uk https://www.SATs-Papers.co.uk

6 The numbers in this sequence **decrease** by the same amount each time.

303,604 302,604 301,604 300,604 …

What is the next number in the sequence?

☐

1 mark

7 Tick the **two** numbers that are equivalent to $\frac{1}{4}$

Tick **two**.

0.25 ☐

0.75 ☐

$\frac{25}{100}$ ☐

0.5 ☐

$\frac{2}{5}$ ☐

1 mark

Sourced from SATs-Papers.co.uk https://www.SATs-Papers.co.uk

8

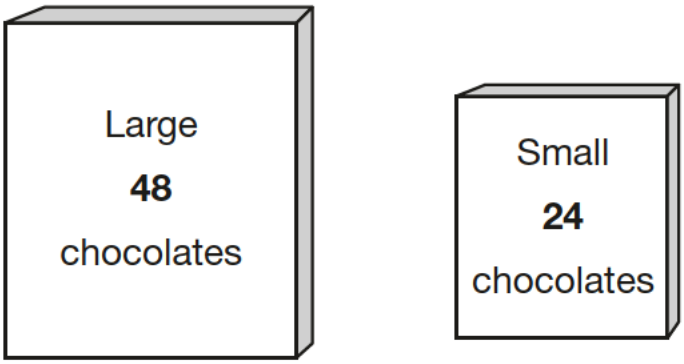

Ken buys 3 large boxes and 2 small boxes of chocolates.

Each large box has 48 chocolates. Each small box has 24 chocolates.

How many **chocolates** did Ken buy altogether?

Show your method

chocolates

2 marks

9 The list below shows the years in which the Cricket World Cup was held since 1992:

1992, 1996, 1999, 2003, 2007, 2011, 2015

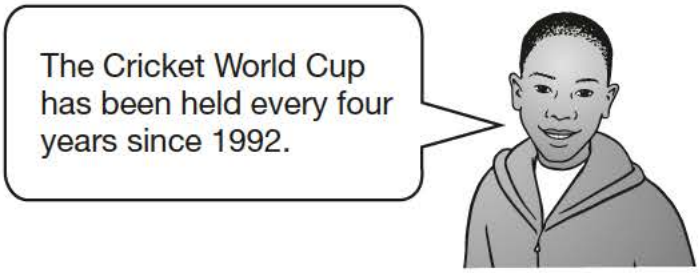

Adam says,

Adam is **not** correct.

Explain how you know.

1 mark

Sourced from SATs-Papers.co.uk https://www.SATs-Papers.co.uk

10

>	=	<

Write the correct symbol in each box to make the statements correct.

11×12	☐	15×10
$90 \div 30$	☐	$60 \div 20$
$120 \div 4$	☐	$160 \div 8$
30×8	☐	100×10

2 marks

Sourced from SATs-Papers.co.uk https://www.SATs-Papers.co.uk

11

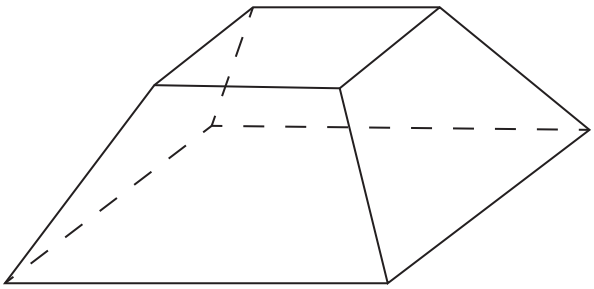

Here is a drawing of a 3-D shape.

Complete the table.

Number of faces	Number of vertices	Number of edges

2 marks

Sourced from SATs-Papers.co.uk https://www.SATs-Papers.co.uk

12

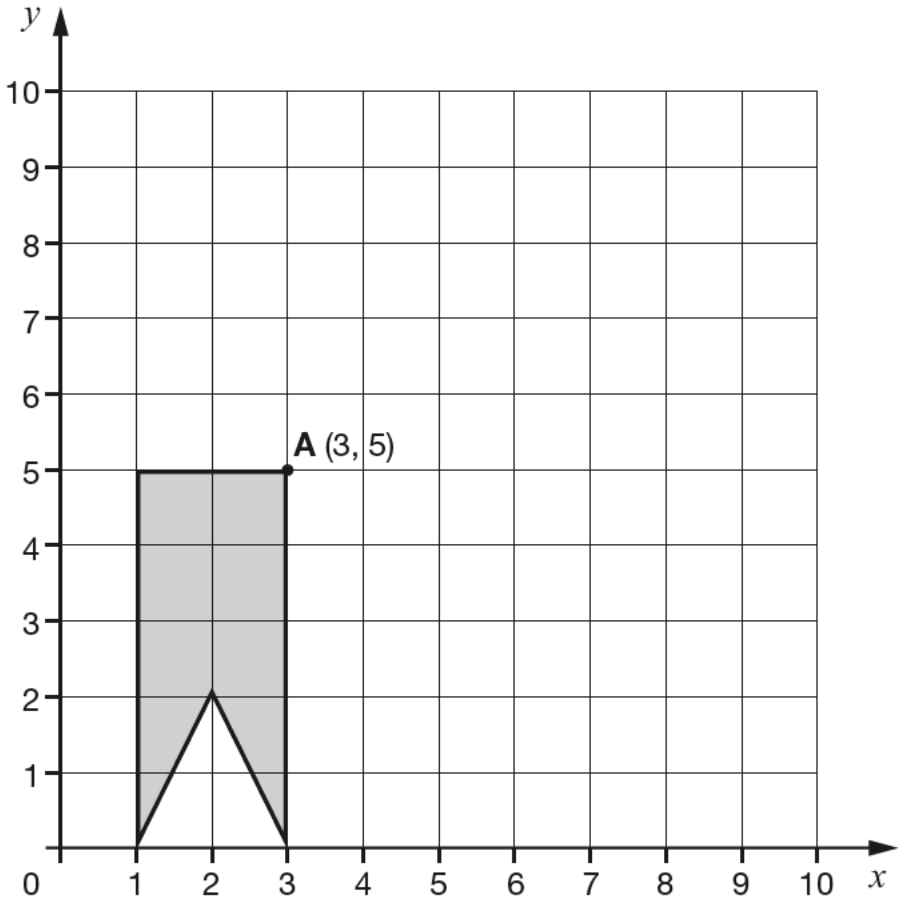

Here is a shape on a grid.

The shape is translated so that point **A** moves to (7, 8).

Draw the shape in its new position.

Use a ruler.

1 mark

Sourced from SATs-Papers.co.uk https://www.SATs-Papers.co.uk

13 Circle the improper fraction that is equivalent to $6\frac{7}{8}$

$\frac{67}{8}$ $\frac{48}{8}$ $\frac{62}{8}$ $\frac{55}{8}$ $\frac{76}{8}$

1 mark

14

$\frac{6}{5}$ $\frac{3}{5}$ $\frac{3}{4}$

Write these fractions in order, starting with the **smallest**.

smallest

1 mark

Sourced from SATs-Papers.co.uk https://www.SATs-Papers.co.uk

15

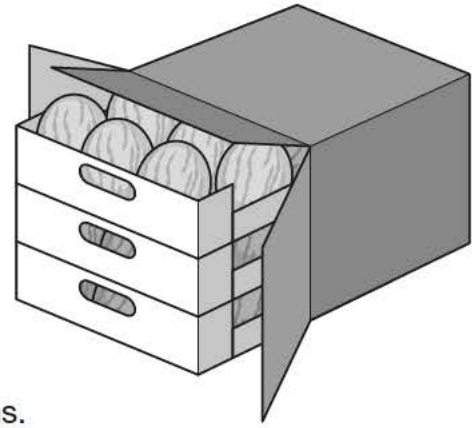

A box contains trays of melons.

There are 15 melons in a tray.

There are 3 trays in a box.

A supermarket sells **40** boxes of melons.

How many melons does the supermarket sell?

Show your method

melons

2 marks

Sourced from SATs-Papers.co.uk https://www.SATs-Papers.co.uk

16 Adam wants to use a mental method to calculate 182 – 97

He starts from 182

Here are some methods that Adam could use.

Tick the methods that are **correct**.

add 3 then subtract 90 ☐

subtract 100 then add 3 ☐

subtract 7 then subtract 90 ☐

subtract 3 then subtract 100 ☐

2 marks

Sourced from SATs-Papers.co.uk https://www.SATs-Papers.co.uk

17

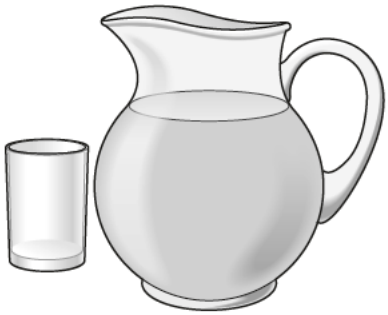

There are 28 pupils in a class.

The teacher has 8 litres of orange juice.

She pours 225 millilitres of orange juice for every pupil.

How much orange juice is left over?

Show your method

3 marks

Sourced from SATs-Papers.co.uk https://www.SATs-Papers.co.uk

18 Last year, Jacob went to four concerts.

Three of his tickets cost £5 each.

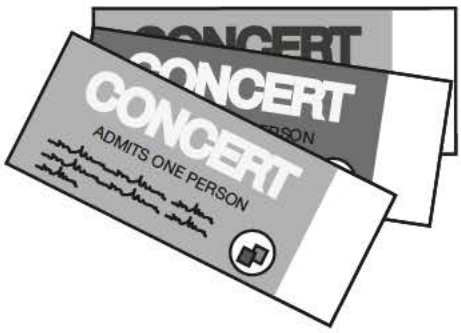

The other ticket cost £7

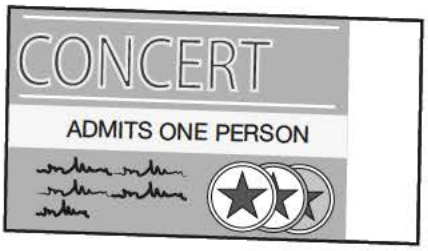

What was the **mean** cost of the tickets?

Show your method

£

2 marks

Sourced from SATs-Papers.co.uk https://www.SATs-Papers.co.uk

19 Layla wants to estimate the answer to this calculation.

$$3\frac{9}{10} - 2\frac{1}{8} + 1\frac{4}{5}$$

Tick the calculation below that is the best estimate.

Tick **one**.

3 – 2 + 2 ☐

4 – 2 + 1 ☐

4 – 2 + 2 ☐

3 – 2 + 1 ☐

1 mark

20

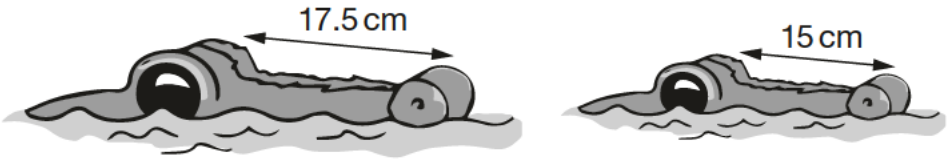

The length of an alligator can be estimated by:

- measuring the distance from its eyes to its nose
- then multiplying that distance by 12

What is the **difference** in the estimated lengths of these two alligators?

Not to scale

Show your method

cm

2 marks

Sourced from SATs-Papers.co.uk https://www.SATs-Papers.co.uk

21 Amina is making designs with two different shapes.

She gives each shape a value.

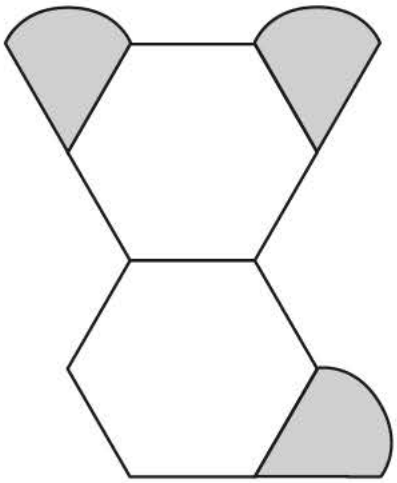

Total value is 147

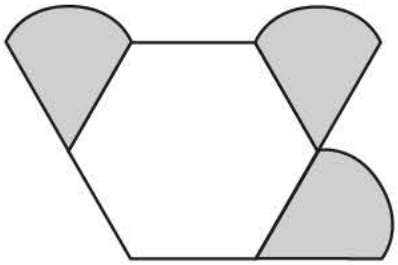

Total value is 111

Calculate the value of each shape.

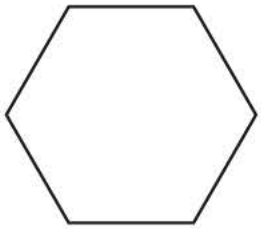

= _____ 1 mark

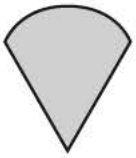

= _____ 1 mark

Sourced from SATs-Papers.co.uk https://www.SATs-Papers.co.uk

22

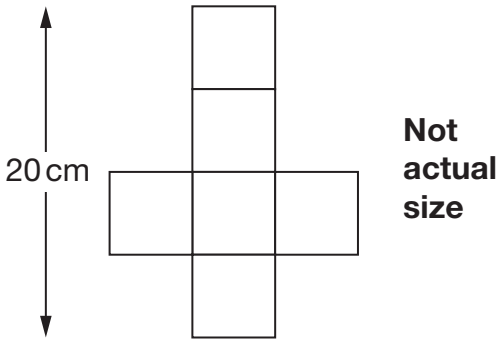

This is the net of a cube.

What is the **volume** of the cube?

cm^3

1 mark

Sourced from SATs-Papers.co.uk https://www.SATs-Papers.co.uk

23 The length of a day on Earth is 24 hours.

The length of a day on Mercury is $58\frac{2}{3}$ times the length of a day on Earth.

What is the length of a day on Mercury, in **hours**?

Show your method

hours

2 marks

Sourced from SATs-Papers.co.uk https://www.SATs-Papers.co.uk

Standards & Testing Agency

2018 key stage 2 mathematics
Paper 2: reasoning
Print version product code: STA/18/7974/p ISBN: 978-1-78644-627-5
Electronic PDF version product code: STA/18/7974/e ISBN: 978-1-78644-647-3

For more copies
Additional printed copies of this booklet are not available. It can be downloaded from www.gov.uk/government/publications.

© Crown copyright 2018

Re-use of Crown copyright in test materials
Subject to the exceptions listed below, the test materials on this website are Crown copyright and you may re-use them (not including logos) free of charge in any format or medium in accordance with the terms of the Open Government Licence v3.0 which can be found on the National Archives website and accessed via the following link: www.nationalarchives.gov.uk/doc/open-government-licence. When you use this information under the Open Government Licence v3.0, you should include the following attribution: 'Contains material developed by the Standards and Testing Agency for 2018 national curriculum assessments and licensed under Open Government Licence v3.0' and where possible provide a link to the licence.

OGL

Exceptions – third-party copyright content in test materials
You must obtain permission from the relevant copyright owners, as listed in the '2018 key stage 2 tests copyright report', for re-use of any third-party copyright content which we have identified in the test materials, as listed below. Alternatively, you should remove the unlicensed third-party copyright content and/or replace it with appropriately licensed material.

Third-party content
These materials contain no third-party copyright content.

If you have any queries regarding these test materials, contact the national curriculum assessments helpline on 0300 303 3013 or email assessments@education.gov.uk.

Sourced from SATs-Papers.co.uk https://www.SATs-Papers.co.uk