2019 national curriculum tests

Key stage 2

Mathematics

Paper 2: reasoning

First name						
Middle name						
Last name						
Date of birth	Day		Month		Year	
School name						
DfE number						

Sourced from SATs-Papers.co.uk https://www.SATs-Papers.co.uk

H 0 0 0 7 0 A 0 1 2 4

[BLANK PAGE]

Please do not write on this page.

Sourced from SATs-Papers.co.uk https://www.SATs-Papers.co.uk

Instructions

You **must not** use a calculator to answer any questions in this test.

Questions and answers

You have **40 minutes** to complete this test.

Follow the instructions for each question.

Work as quickly and as carefully as you can.

If you need to do working out, you can use the space around the question.
Do not write over any barcodes.

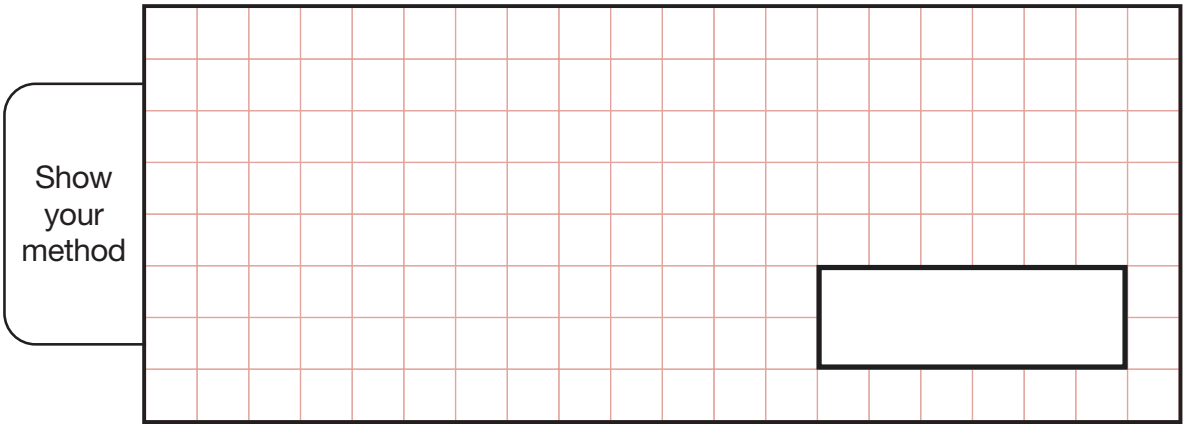

Some questions have a method box like this:

For these questions, you may get a mark for showing your method.

If you cannot do a question, **go on to the next one**.
You can come back to it later, if you have time.

If you finish before the end, **go back and check your work**.

Marks

The number under each line at the side of the page tells you the number of marks available for each question.

Sourced from SATs-Papers.co.uk https://www.SATs-Papers.co.uk

1 In this grid, there are four multiplications.

Write the **three** missing numbers.

4	×	8	=	
×		×		
3	×		=	21
=		=		
		56		

1 mark

2 What number is 1,000 **less** than 9,072?

1 mark

Sourced from SATs-Papers.co.uk https://www.SATs-Papers.co.uk

3 Order the numbers starting with the **largest**.
Match each number with its order.

1,009,909	1st	largest
1,023,065	2nd	
1,009,099	3rd	
1,230,650	4th	smallest

1 mark

Sourced from SATs-Papers.co.uk https://www.SATs-Papers.co.uk

4

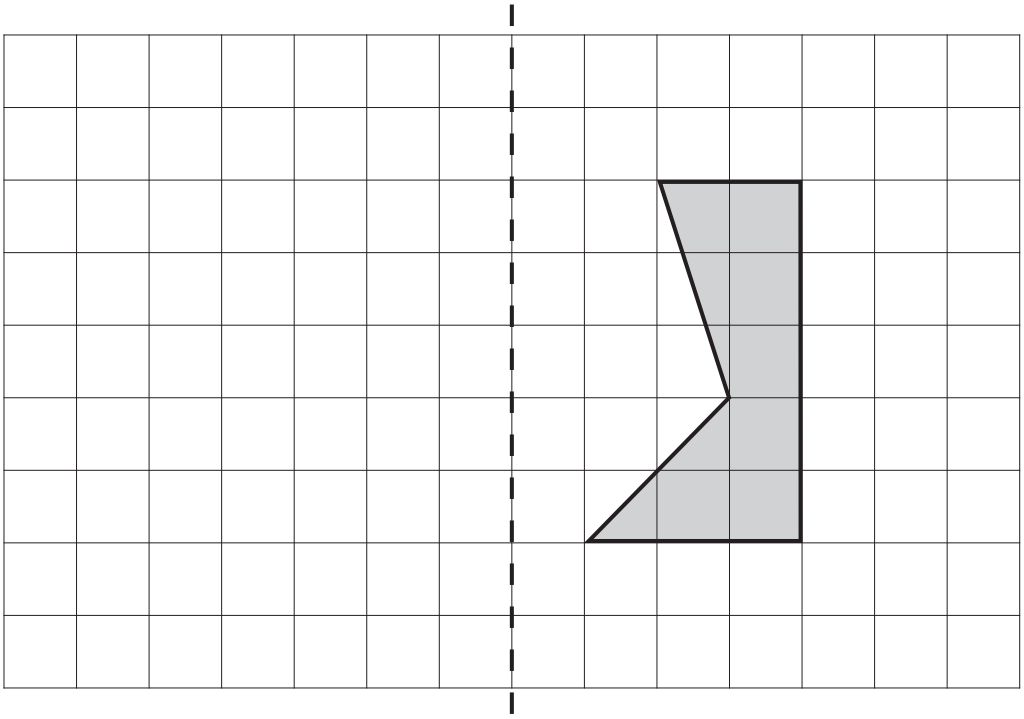

Here is a shaded shape on a square grid.

Reflect the shape in the mirror line.

Use a ruler.

1 mark

Sourced from SATs-Papers.co.uk https://www.SATs-Papers.co.uk

5 The numbers in this sequence **increase** by 45 each time.

Write the missing numbers.

[ ] 155 200 245 [ ] [ ]

2 marks

6 Write the missing number to make this **division** correct.

0.3 ÷ [ ] = 0.03

1 mark

7

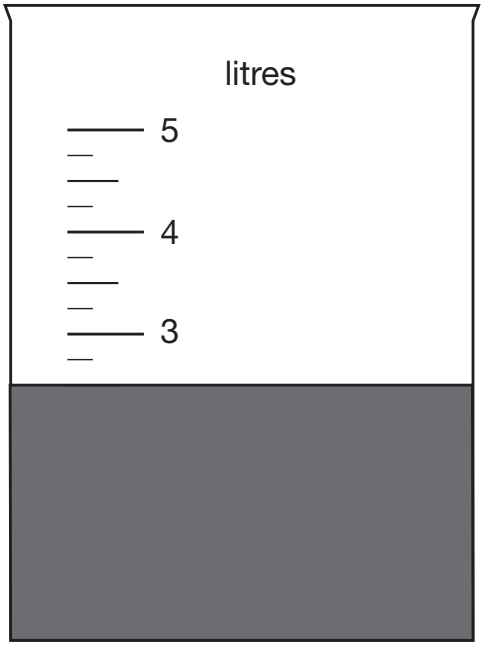

Jack pours some dark paint into a container.

In litres, how much paint is in the container?

litres

1 mark

Sourced from SATs-Papers.co.uk https://www.SATs-Papers.co.uk

8 In this sequence, the rule to get the next number is

Multiply by 2, and then add 3

Write the missing numbers.

1 mark

	25	53	

1 mark

Sourced from SATs-Papers.co.uk https://www.SATs-Papers.co.uk

9 Jack chose a number.

He multiplied the number by 7

Then he added 85

His answer was 953

What number did Jack choose?

Show your method

2 marks

Sourced from SATs-Papers.co.uk https://www.SATs-Papers.co.uk

10 A theme park sells tickets online.

Each ticket costs £24

There is a £3 charge for buying tickets.

Which of these shows how to calculate the total cost, in pounds?

Tick **one**.

number of tickets × 3 + 24 ☐

number of tickets × 24 + 3 ☐

number of tickets + 3 × 24 ☐

number of tickets + 24 × 3 ☐

1 mark

Sourced from SATs-Papers.co.uk https://www.SATs-Papers.co.uk

11 Amina is shopping.

She says,

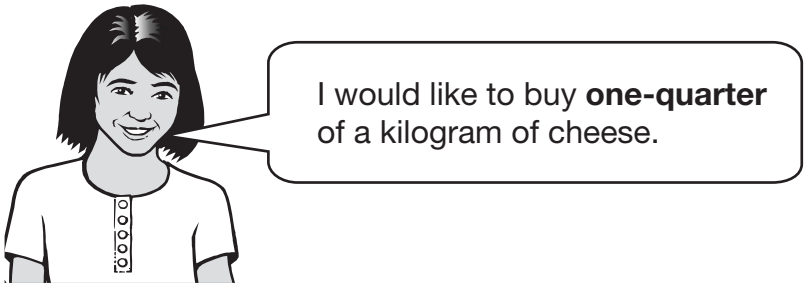

Write one-quarter on the scales as a decimal.

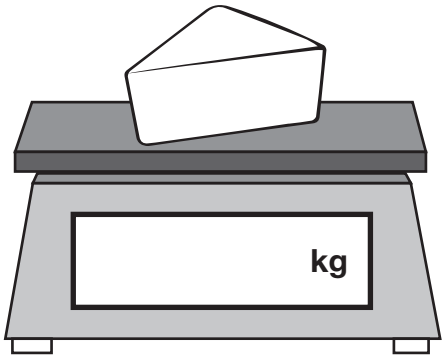

1 mark

The cheese costs £1.35

Amina pays with a £2 coin.

How much change should Amina get?

1 mark

Sourced from SATs-Papers.co.uk https://www.SATs-Papers.co.uk

12 Here are three symbols.

$<$ $>$ $=$

Write one symbol in each box to make the statements correct.

$\frac{7}{10}$ $\square$ 0.07

$\frac{23}{1000}$ $\square$ 0.23

1 mark

13

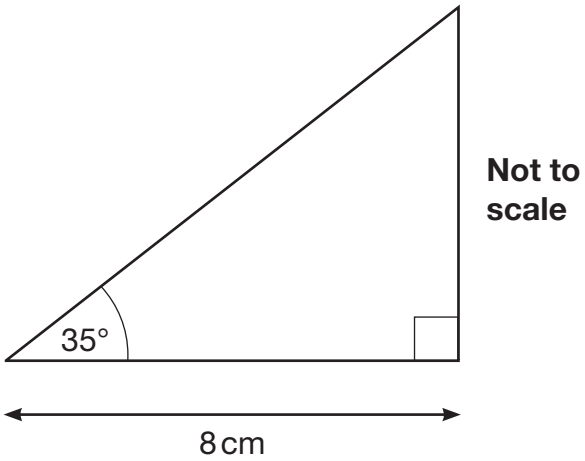

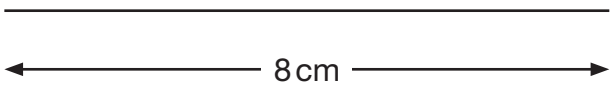

Here is a sketch of a triangle.

It is not drawn to scale.

Draw the full-size triangle **accurately** below.

Use an angle measurer (protractor) and a ruler.

One line has been drawn for you.

2 marks

Sourced from SATs-Papers.co.uk https://www.SATs-Papers.co.uk

14 Complete the table.

	Round 39,476
to the nearest 10,000	
to the nearest 1,000	
to the nearest 100	

2 marks

15 Amina asked 60 children to choose their favourite flavour of jelly.

These were her results.

Flavour	**Number of children**
Raspberry	12
Lemon	8
Orange	15
Blackcurrant	25
Total	**60**

What **percentage** of the 60 children chose orange?

%

1 mark

16 Write the missing number.

$$6 + 2 \times 2 - \square = 6$$

1 mark

17 These two shapes have the **same** perimeter.

regular hexagon

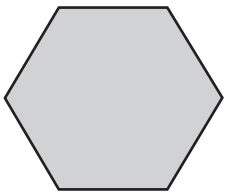

square

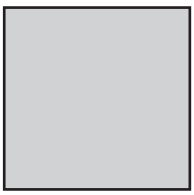

Not actual size

The length of each side of the **hexagon** is **8** centimetres.

Calculate the **area** of the **square**.

Show your method

cm²

2 marks

Sourced from SATs-Papers.co.uk https://www.SATs-Papers.co.uk

18 Circle the **prime** number.

95 89 87

Explain how you know the other numbers are **not** prime.

1 mark

Sourced from SATs-Papers.co.uk https://www.SATs-Papers.co.uk

19 A machine pours 250 millilitres of juice every 4 seconds.

How many **litres** of juice does the machine pour every **minute**?

Show your method

litres

2 marks

Sourced from SATs-Papers.co.uk https://www.SATs-Papers.co.uk

20 Tick the fractions that are **equal** to 20%.

$\frac{1}{20}$ ☐

$\frac{20}{40}$ ☐

$\frac{1}{5}$ ☐

$\frac{3}{15}$ ☐

$\frac{2}{100}$ ☐

2 marks

21

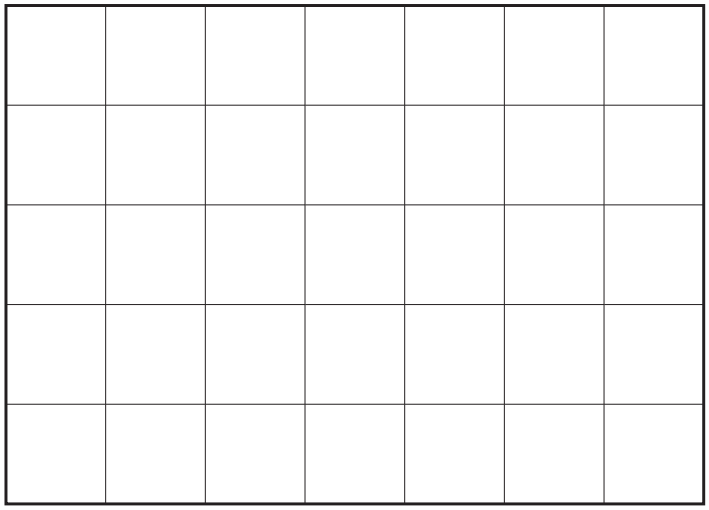

Adam has this rectangular piece of card. It is marked with grid lines.

1 mark

Adam makes two straight cuts along the grid lines.

The two cuts divide the rectangle into 3 shapes:

- 2 squares of **different** size, and
- 1 rectangle.

Using the grid lines, draw **two** lines that show where Adam could have made his cuts.

Use a ruler.

Sourced from SATs-Papers.co.uk https://www.SATs-Papers.co.uk

22

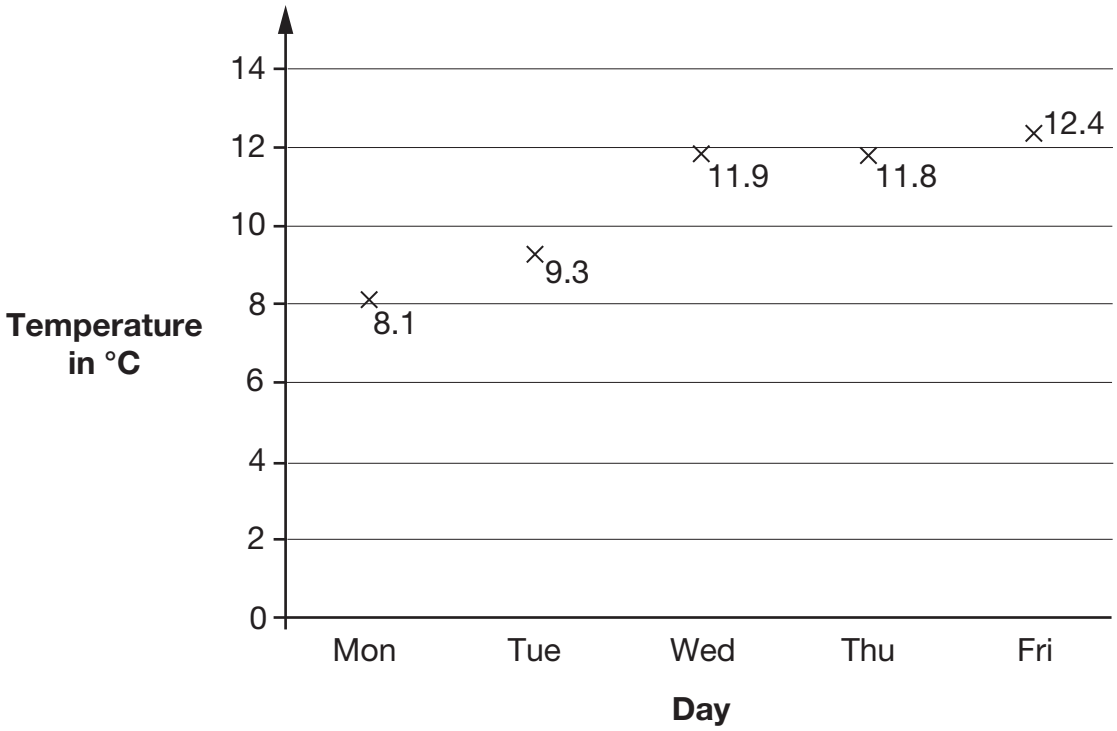

This graph shows the maximum temperature for five days.

For what fraction of the five days was the maximum temperature below 10 °C?

1 mark

What was the **mean** maximum temperature, to one decimal place?

Show your method

°C

2 marks

23

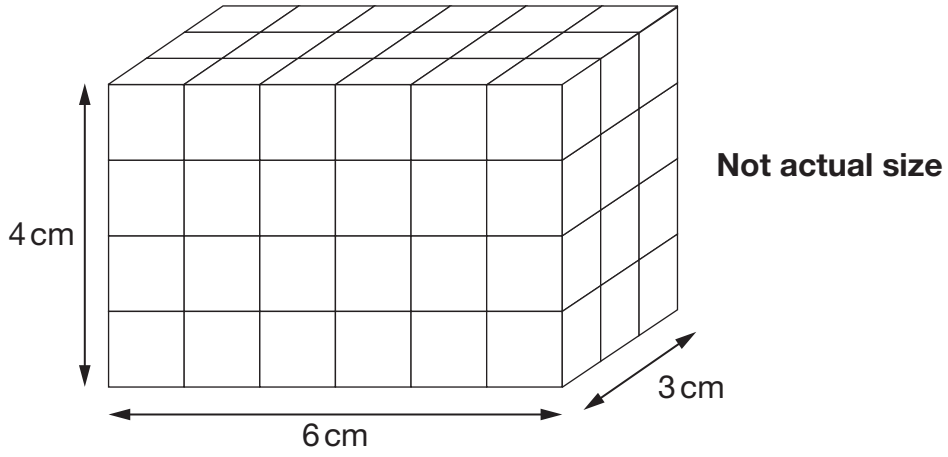

Amina made this cuboid using centimetre cubes.

Stefan makes a cuboid that is 5 cm longer, 5 cm taller and 5 cm wider than Amina's cuboid.

What is the **difference** between the number of cubes in Amina's and Stefan's cuboids?

Show your method

cubes

2 marks

Sourced from SATs-Papers.co.uk https://www.SATs-Papers.co.uk

[END OF TEST]

Please do not write on this page.

Sourced from SATs-Papers.co.uk https://www.SATs-Papers.co.uk

Standards & Testing Agency

2019 key stage 2 mathematics
Paper 2: reasoning
Print version product code: STA/19/8217/p ISBN: 978-1-78957-012-0
Electronic PDF version product code: STA/19/8217/e ISBN: 978-1-78957-032-8

For more copies
Additional copies of this book are not available during the test window.
They can be downloaded afterwards from
https://www.gov.uk/government/collections/national-curriculum-assessments-practice-materials.

© Crown copyright 2019

Re-use of Crown copyright in test materials
Subject to the exceptions listed below, the test materials on this website are Crown copyright and you may re-use them (not including logos) free of charge in any format or medium in accordance with the terms of the Open Government Licence v3.0 which can be found on the National Archives website and accessed via the following link: www.nationalarchives.gov.uk/doc/open-government-licence. When you use this information under the Open Government Licence v3.0, you should include the following attribution: 'Contains material developed by the Standards and Testing Agency for 2019 national curriculum assessments and licensed under Open Government Licence v3.0' and where possible provide a link to the licence.

OGL

Exceptions – third-party copyright content in test materials
You must obtain permission from the relevant copyright owners, as listed in the '2019 key stage 2 tests copyright report', for re-use of any third-party copyright content which we have identified in the test materials, as listed below. Alternatively, you should remove the unlicensed third-party copyright content and/or replace it with appropriately licensed material.

Third-party content
These materials contain no third-party copyright content.

If you have any queries regarding these test materials, contact the national curriculum assessments helpline on 0300 303 3013 or email assessments@education.gov.uk.

Sourced from SATs-Papers.co.uk https://www.SATs-Papers.co.uk