Autumn progress check

Year 1

Mathematics

Paper 2: reasoning and problem solving

First name						
Middle name						
Last name						
Date of birth	Day		Month		Year	
Teacher						

This progress check has been designed by White Rose Maths.
For more information, please visit **whiterosemaths.com**

ISBN 978-1-80478-013-8

1

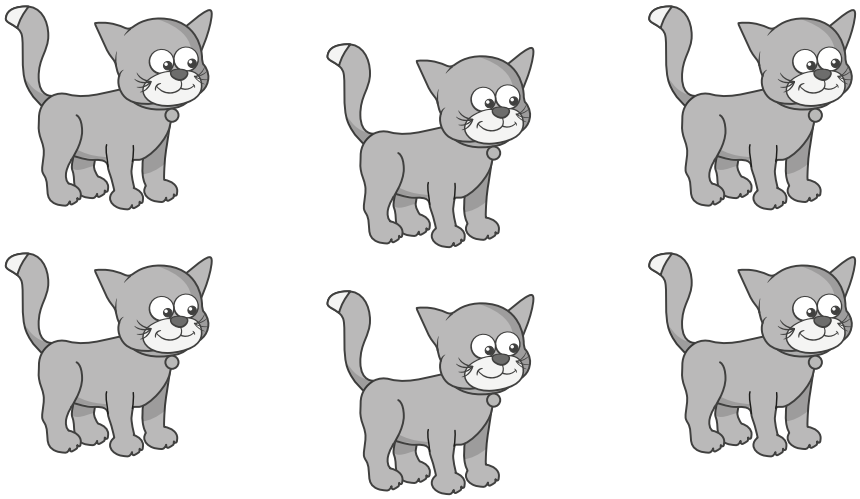

How many cats are there?

1 mark

2

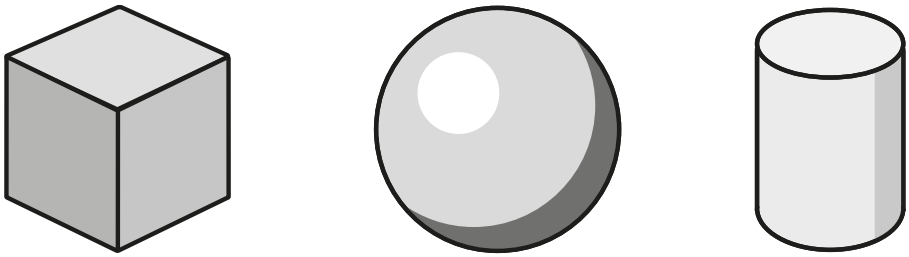

Circle the cube.

1 mark

© White Rose Maths 2022

3

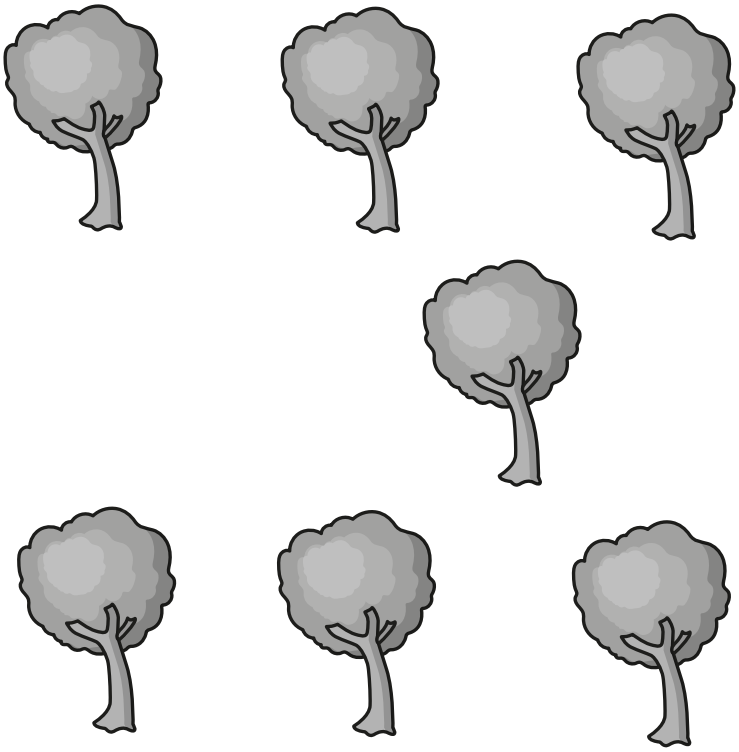

Circle 5 trees.

1 mark

4 Match the words to the numerals.

ten	5
five	3
three	10

1 mark

© White Rose Maths 2022

5 Tom has 5 pencils.

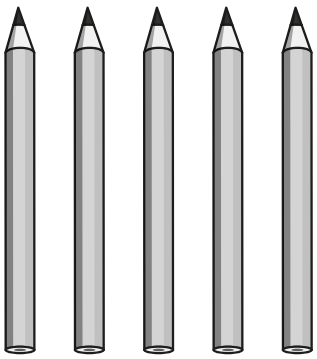

Sam has 2 pencils.

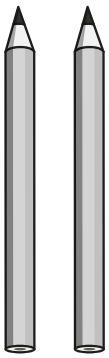

How many pencils do they have **altogether**?

1 mark

© White Rose Maths 2022

6

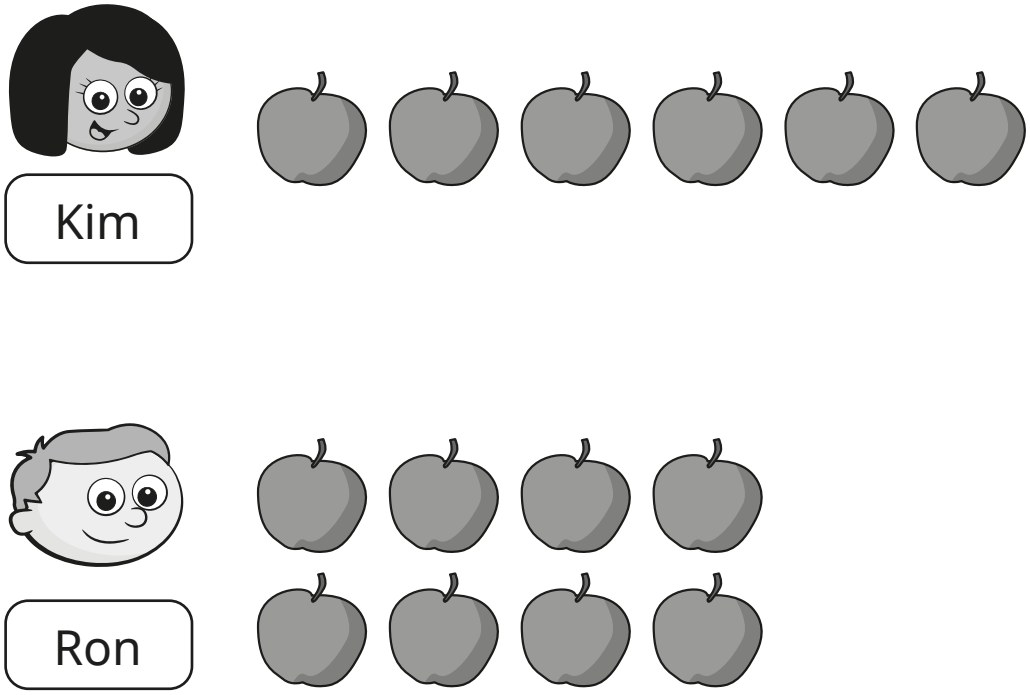

Who has **more** apples?

Circle your answer.

Kim **Ron**

1 mark

7 Fill in the missing numbers.

8 7 6 ___ ___ ___

1 mark

© White Rose Maths 2022

8 Here is a pattern.

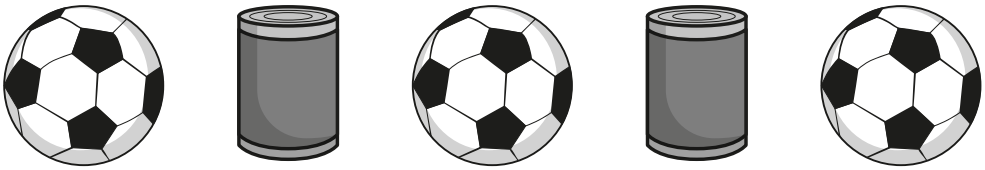

Tick the object that comes next.

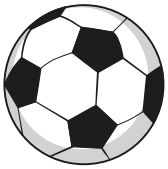

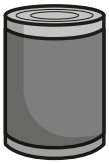

1 mark

© White Rose Maths 2022

9 Complete the part-whole models.

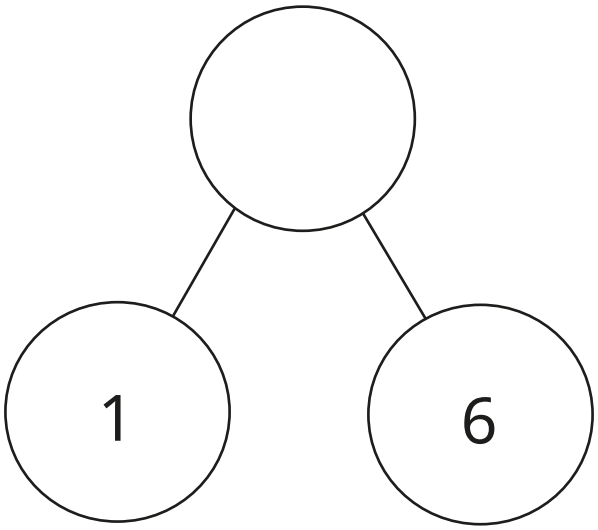

1 mark

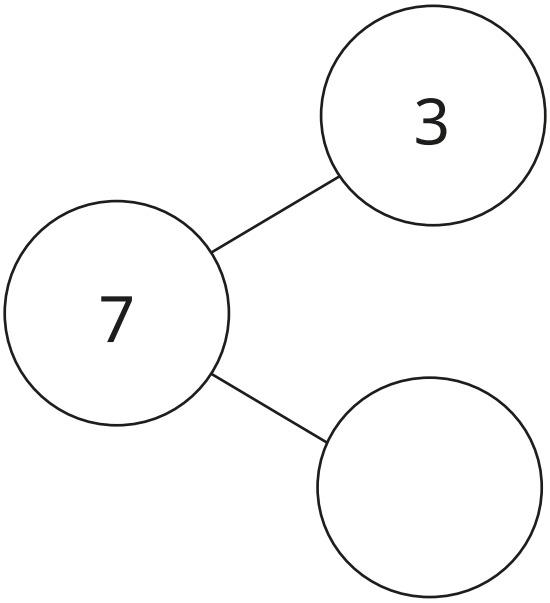

1 mark

© White Rose Maths 2022

10

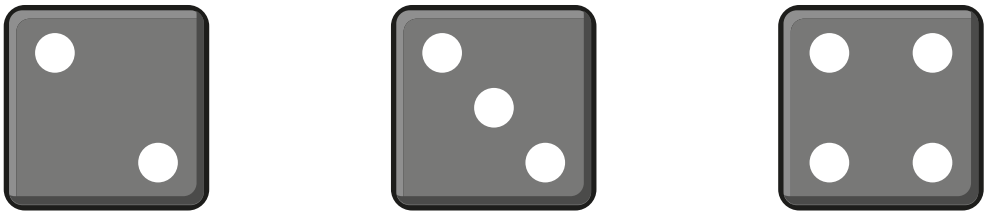

Circle the **two** dice that add to make 6

1 mark

Circle the **two** numbers that add to make 10

3 **4** **5** **6**

1 mark

© White Rose Maths 2022

11

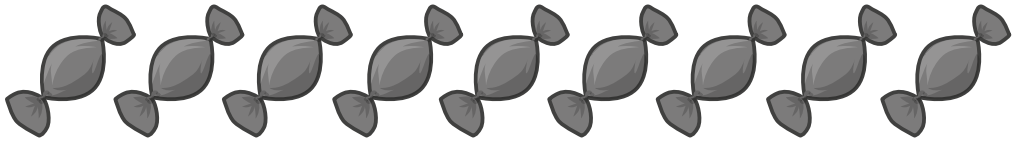

Max has 9 sweets.

He eats 6 sweets.

How many sweets are **left**?

1 mark

12 Write the numbers in order.

Start with the **smallest** number.

5	9	1
smallest		**greatest**

1 mark

© White Rose Maths 2022

13

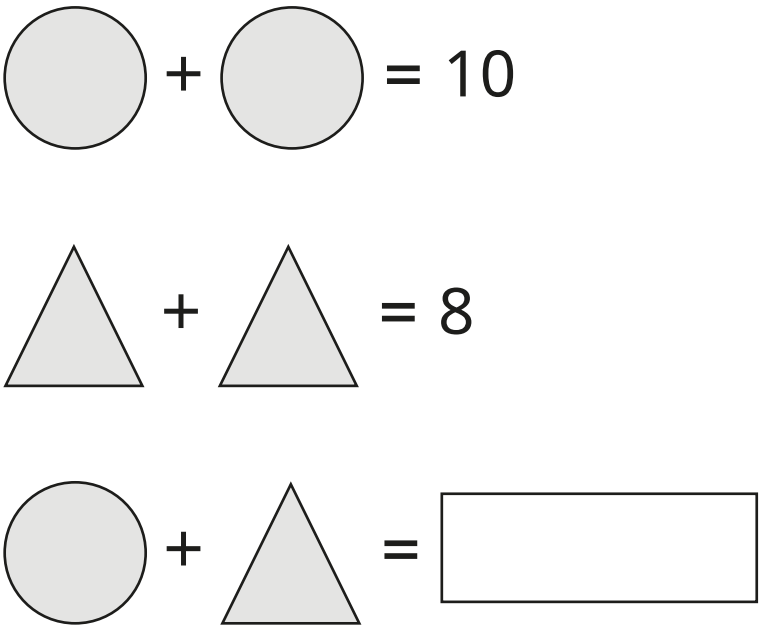

Work out the missing number.

1 mark

END OF PAPER

© White Rose Maths 2022

BLANK PAGE

Please do not write on this page.

© White Rose Maths 2022

BLANK PAGE

Please do not write on this page.

© White Rose Maths 2022