Spring progress check

Year 1

Mathematics

Paper 2: reasoning and problem solving

First name						
Middle name						
Last name						
Date of birth	Day		Month		Year	
Teacher						

This progress check has been designed by White Rose Maths.
For more information, please visit **whiterosemaths.com**

ISBN 978-1-80478-019-0

1

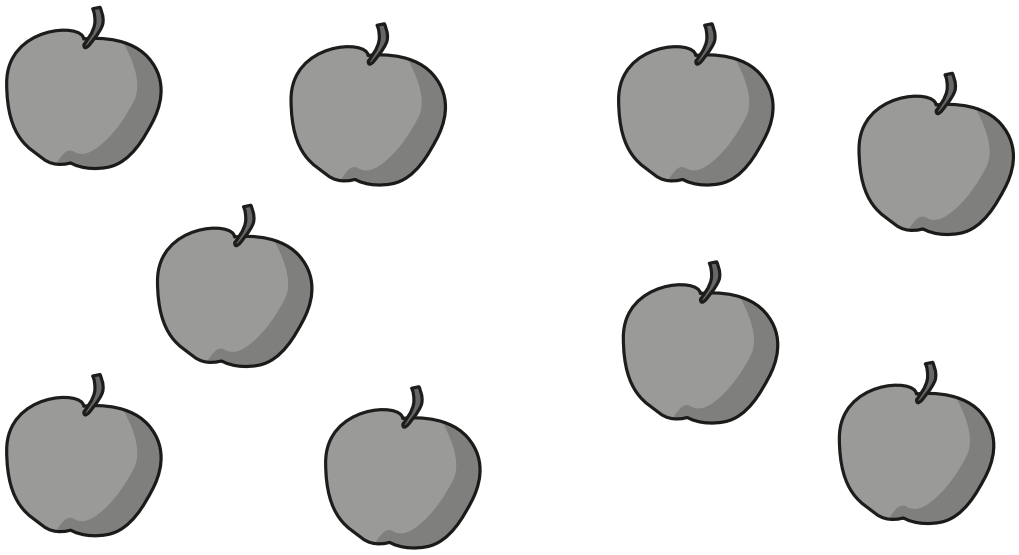

How many apples are there?

1 mark

2 Complete the number track.

11	12	13		15		17	

1 mark

© White Rose Maths 2022

3

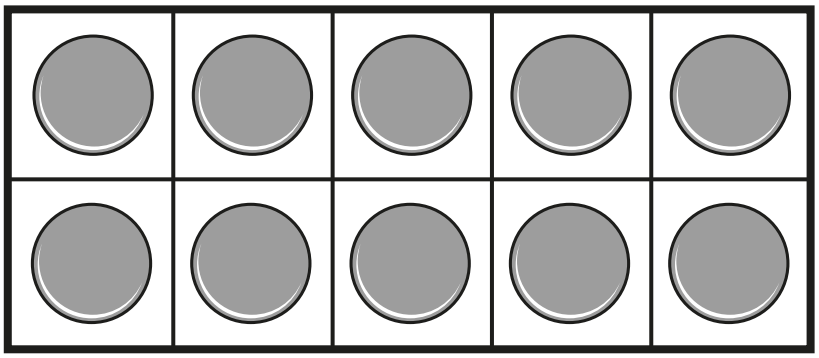

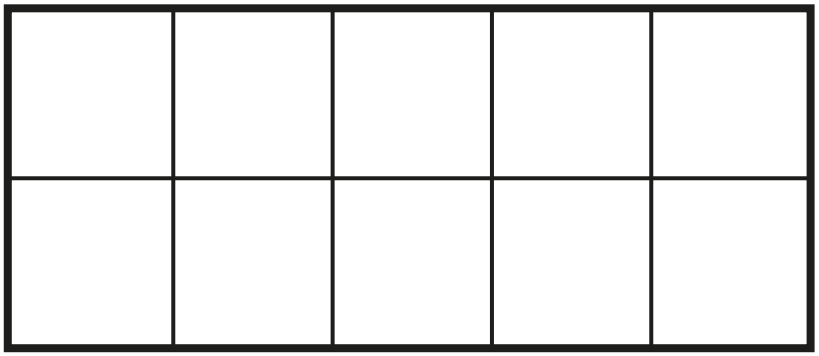

Kim is making the number thirteen.

Draw counters to finish Kim's number.

1 mark

4

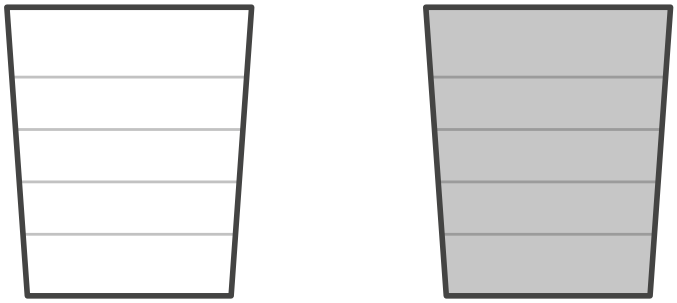

Circle the glass that is full.

1 mark

© White Rose Maths 2022

5

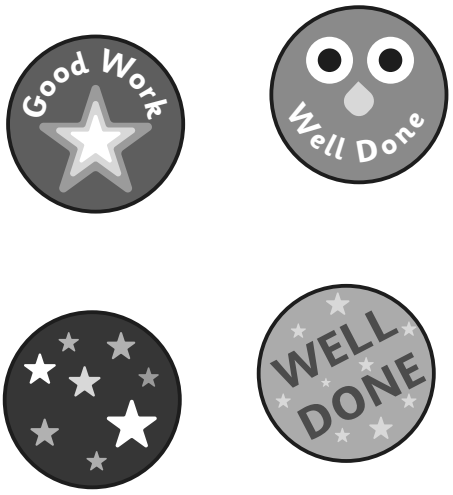

Mo has these stickers.

Sam has double the number of stickers that Mo has.

How many stickers does Sam have?

1 mark

© White Rose Maths 2022

6

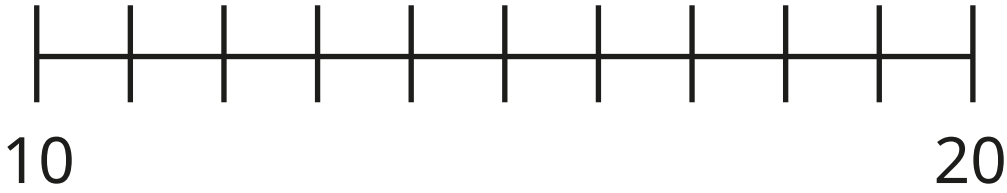

Draw an arrow to 17 on the number line.

1 mark

7

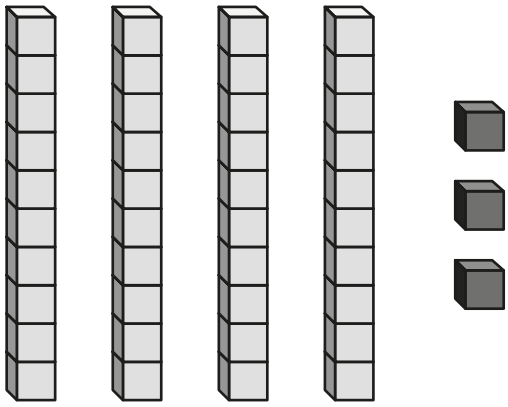

What number is shown?

1 mark

© White Rose Maths 2022

8

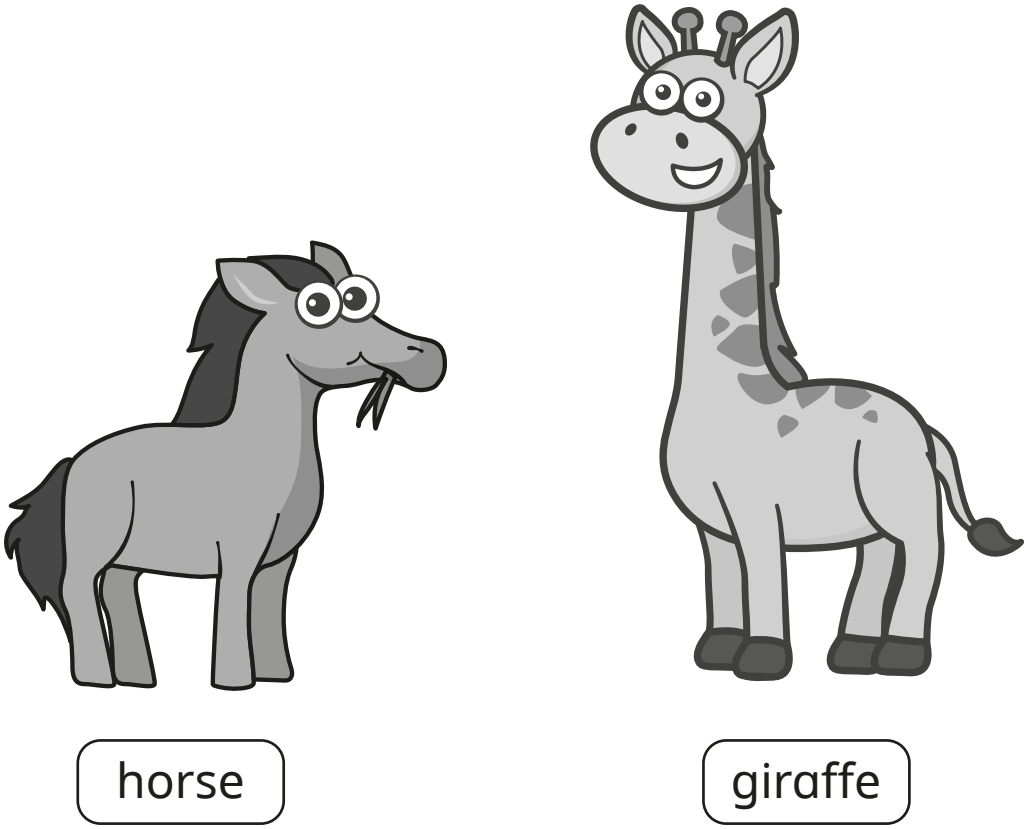

Write **taller** or **shorter** to complete the sentence.

The giraffe is _____ than the horse.

1 mark

© White Rose Maths 2022

9 Complete the bar model.

20	
12	

1 mark

10 Write the numbers in order.

Start with the **smallest** number.

20	9	13

smallest **greatest**

1 mark

© White Rose Maths 2022

11

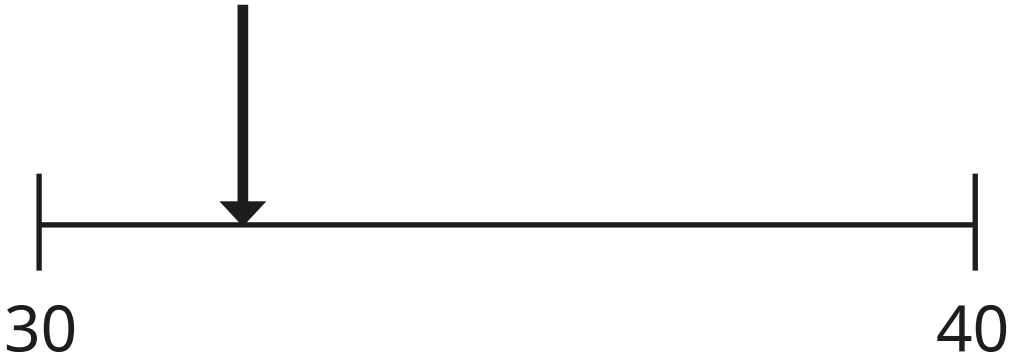

What number could the arrow be pointing to?

Circle your answer.

41 **28** **32** **36**

1 mark

12 Jo has 8 sweets.

She has 3 more sweets than Ron.

How many sweets does Ron have?

1 mark

© White Rose Maths 2022

13

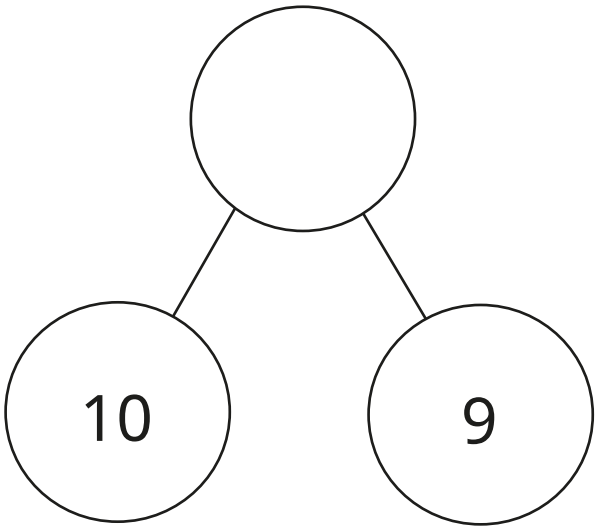

Complete the part-whole model.

1 mark

14

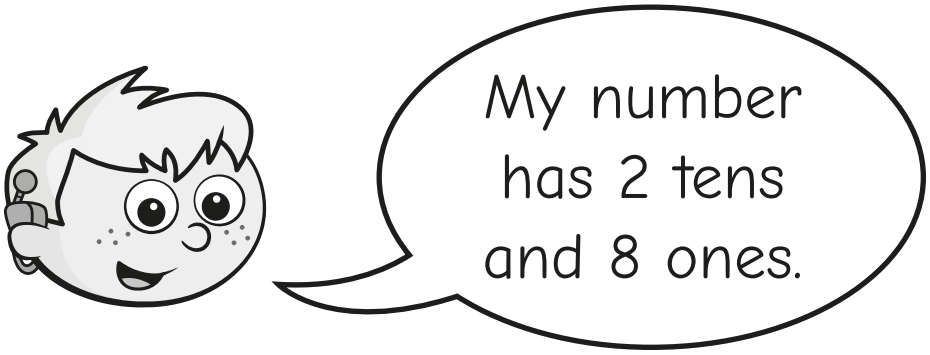

Max is thinking of a number.

What number is Max thinking of?

1 mark

© White Rose Maths 2022

15

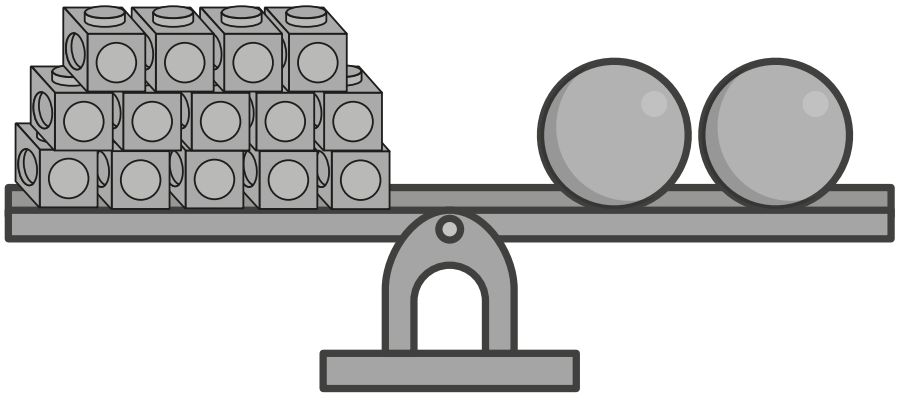

What is the mass of **one** sphere?

cubes

1 mark

END OF PAPER

© White Rose Maths 2022

BLANK PAGE

Please do not write on this page.

© White Rose Maths 2022

BLANK PAGE

Please do not write on this page.

© White Rose Maths 2022