Autumn progress check

Year 5

Mathematics

Paper 1: arithmetic

First name						
Middle name						
Last name						
Date of birth	Day		Month		Year	
Teacher						

This progress check has been designed by White Rose Maths.
For more information, please visit **whiterosemaths.com**

ISBN 978-1-80478-017-6

BLANK PAGE

Please do not write on this page.

© White Rose Maths 2022

Instructions

You **may not** use a calculator to answer any questions in this paper.

Questions and answers

You have **25 minutes** to complete this paper.

Work as quickly and as carefully as you can.

Put your answer in the box for each question.

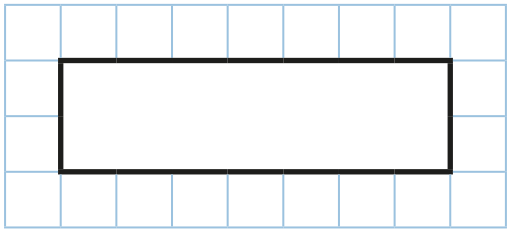

If you cannot do one of the questions, **go on to the next one**.

You can come back to it later, if you have time.

If you finish before the end, **go back and check your work**.

Marks

The number under each box at the side of the page tells you the maximum number of marks for each question.

© White Rose Maths 2022

1

$564 + 613 =$

1 mark

2

$72 \times 100 =$

1 mark

© White Rose Maths 2022

3

$$\frac{1}{7} + \frac{2}{7} =$$

1 mark

4

$$136 - 19 =$$

1 mark

© White Rose Maths 2022

5

2,473 rounded to the nearest 100

1 mark

6

3,254 + 2,963 =

1 mark

© White Rose Maths 2022

7

4,000 – ☐ = 2,300

1 mark

8

46 × 4 =

1 mark

© White Rose Maths 2022

9

100 less than 2,011 is ☐

1 mark

10

372 + ☐ = 511

1 mark

© White Rose Maths 2022

11

$3 \times \boxed{} \times 100 = 21{,}000$

1 mark

12

$1 - \frac{2}{9} =$

1 mark

© White Rose Maths 2022

13

482 ÷ ☐ = 482

1 mark

14

☐ = 672 ÷ 8

1 mark

© White Rose Maths 2022

15

$$\frac{7}{8} - \frac{1}{2} =$$

1 mark

16

$$12 \times \boxed{} = 132$$

1 mark

© White Rose Maths 2022

17

$3^3 =$

1 mark

18

$64 \div 2 = 4 \times$ ☐

1 mark

© White Rose Maths 2022

19

$$12{,}571 - 730 = \boxed{} - 130$$

1 mark

20

$$4\frac{3}{5} - 1\frac{1}{2} =$$

1 mark

© White Rose Maths 2022

END OF PAPER

© White Rose Maths 2022

BLANK PAGE

Please do not write on this page.

© White Rose Maths 2022

BLANK PAGE

Please do not write on this page.

© White Rose Maths 2022